LESSON 13

Representing Data by Pictographs

After school Monu was going home walking. She saw several vehicles until she reached home. She wrote down the names of each of vehicle and made a list. She also drew the picture of the vehicle in front of the name:

Cycle	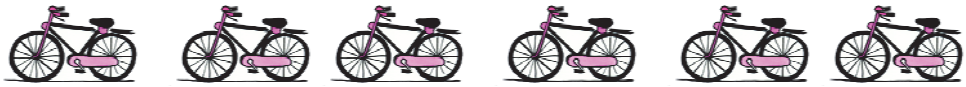
Cycle-rickshaw	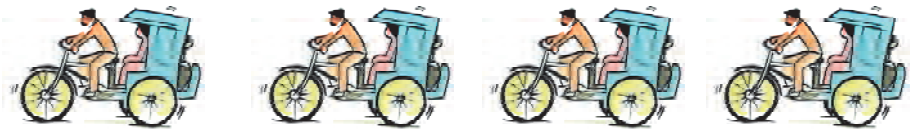
Scooter	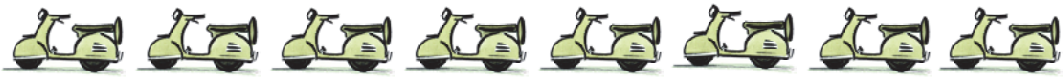
Bullock-cart	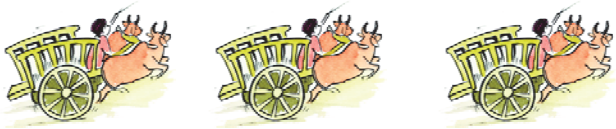
Jeep	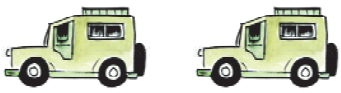
Bus	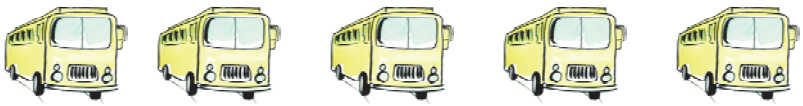
Truck	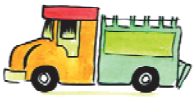
Tractor	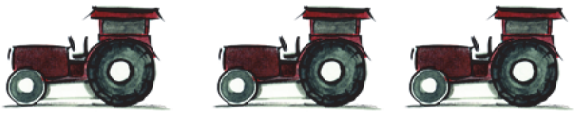

Look at the above list and tell :

1. Which vehicles did Monu see? ——————————————————
2. Which is more in number, the jeeps or bullock carts? ————————
3. Which vehicles were seen equal in number? ——————————————
4. Which vehicles were seen the maximum? ——————————————

Monu has shown the number of cars through pictures. This is called a pictograph.

The number of vegetables is Hemwati's kitchen is shown in picture form.

Onions	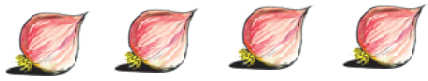
Potatoes	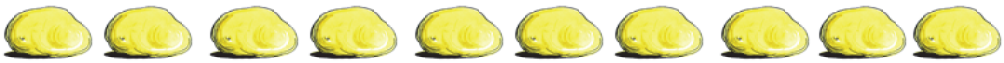
Tomatoes	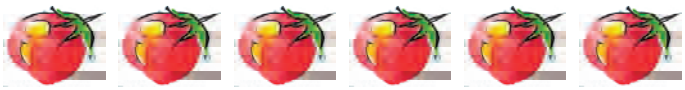
Carrots	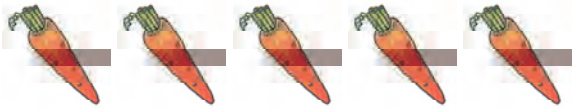
Brinjals	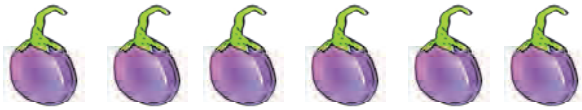
Cauliflowers	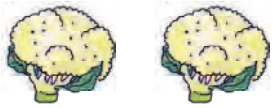

Look at the pictograph and write the number of each vegetable.

1. Cauliflowers ——— 2. ———————— 3. ————————————

4. ——————————— 5. ———————— 6. ————————————

Look at the pots shown below.

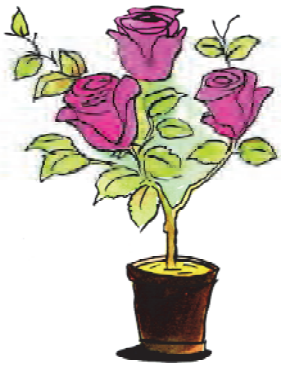

Rose

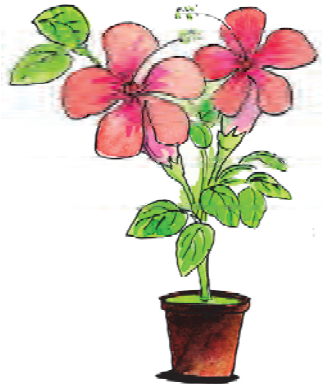

Hibiscus

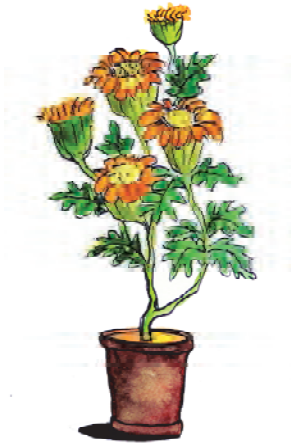

Marigold

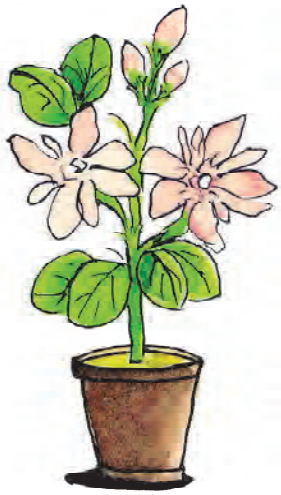

Sevanti

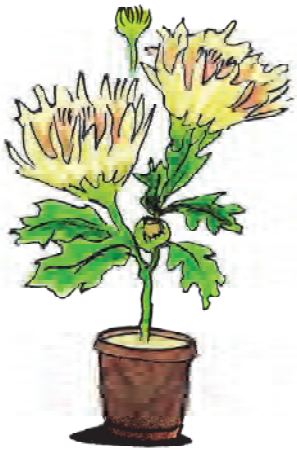

Mogra

Look at the picture and answer the following:

1. How many flowers does the rose plant have? ————————————
2. Which plant has more flowers, the Sevanti or the Mogra?————————
3. Which plant has lesser flowers, the Hibiscus or Marigold? ————————
4. Which plant has maximum flowers? ————————————
5. Which plant has minimum flowers? ————————————
6. Which plants have flowers equal in numbers? ————————————

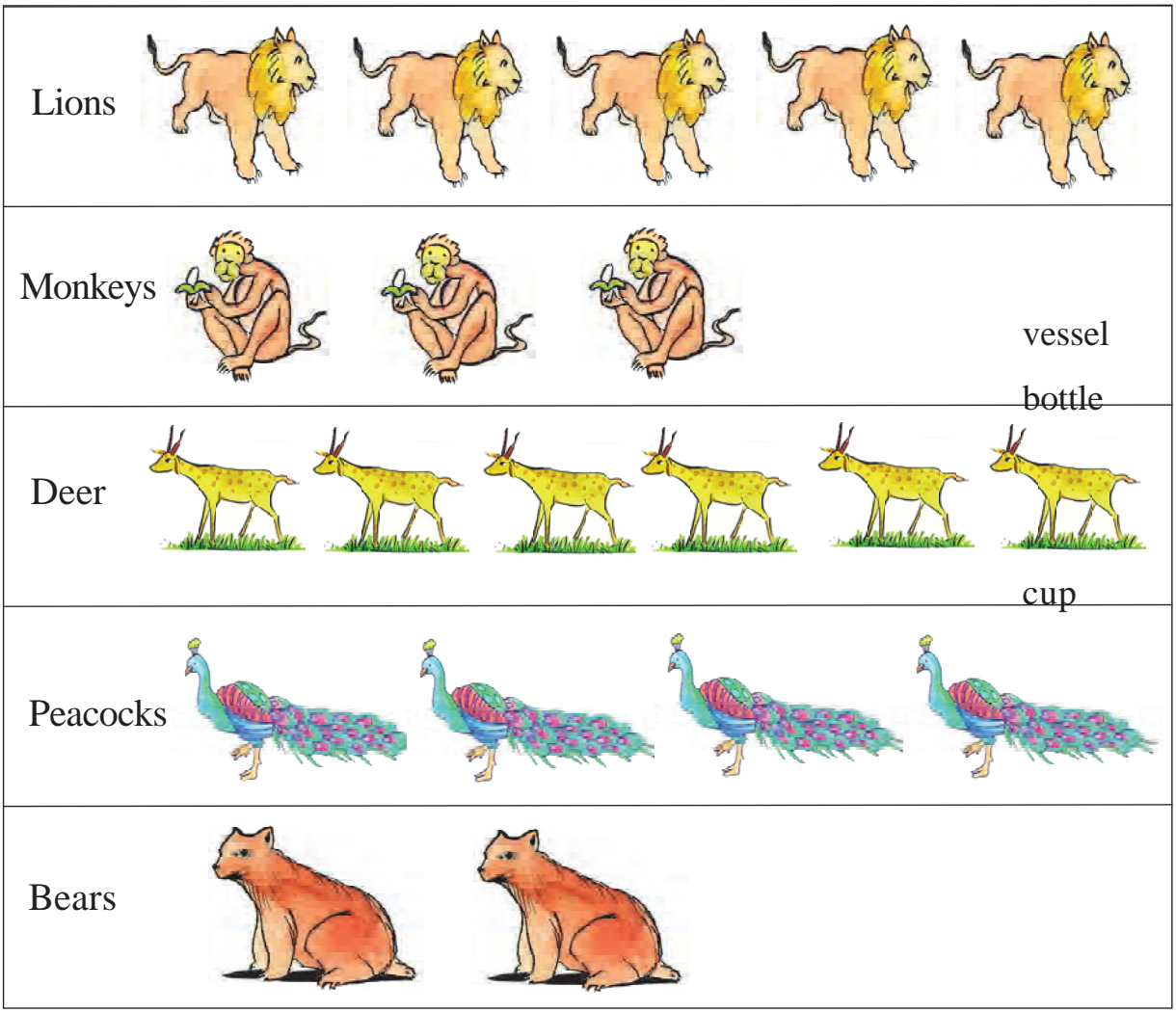

Minesh has a number of toys in his room which are shown in the following picture:

Answer these:

1. What different animals does Minish have as toys? ————————
2. Which type of animals toy is the largest in number ? ————————
3. Which type is more, the number of lions or Bears?————————
4. Which type of animal toys are equal in number? ————————

Number of utensils found in Abhishek's kitchen has been shown in the picture.

vessel	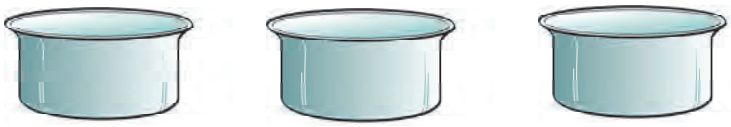
bottle	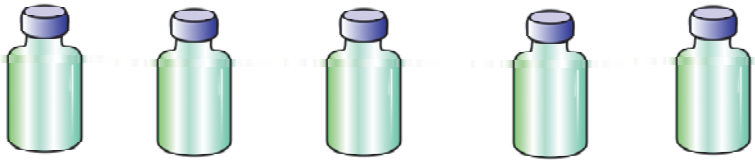
cooker	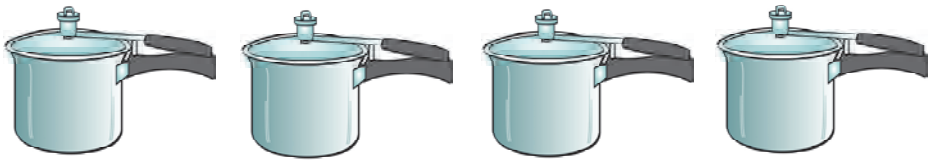
glass	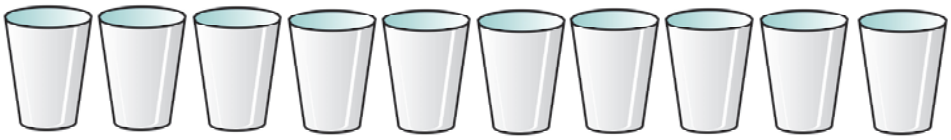
cup	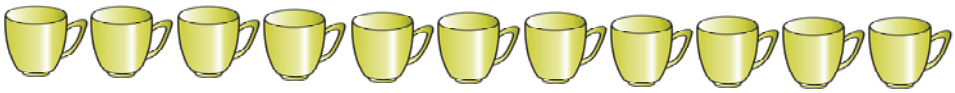

Draw a vertical line for every picture shown above

picture	vertical line	number of lines
vessel	| | |	3
bottle		
cooker		
glass		
cup	| | | | | | | | | | |	11

Do this

1. On a holiday, you can see different types of animals around your house. Write their names on a piece of paper and draw a picture of each animal as you see it.

Look at the table you made and answer these questions :

1. Which type of animals are found the most around your house?
2. Which animal is found the least?
3. Which animal did you not see at all?
4. Are only domestic aniamals found around any house?