Lesson - 14

# UNDERSTANDING DATA

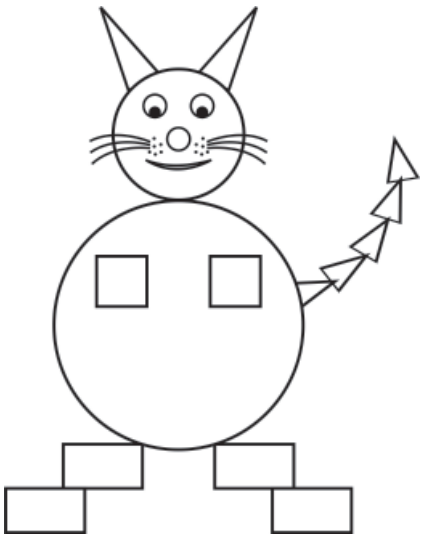

Count the figures drawn in the above picture

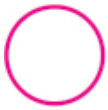 - ----------

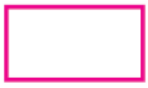 - ----------

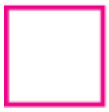 - ----------

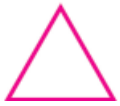 - ----------

Draw the figure which is highest in number

Draw the figure which is lowest in number

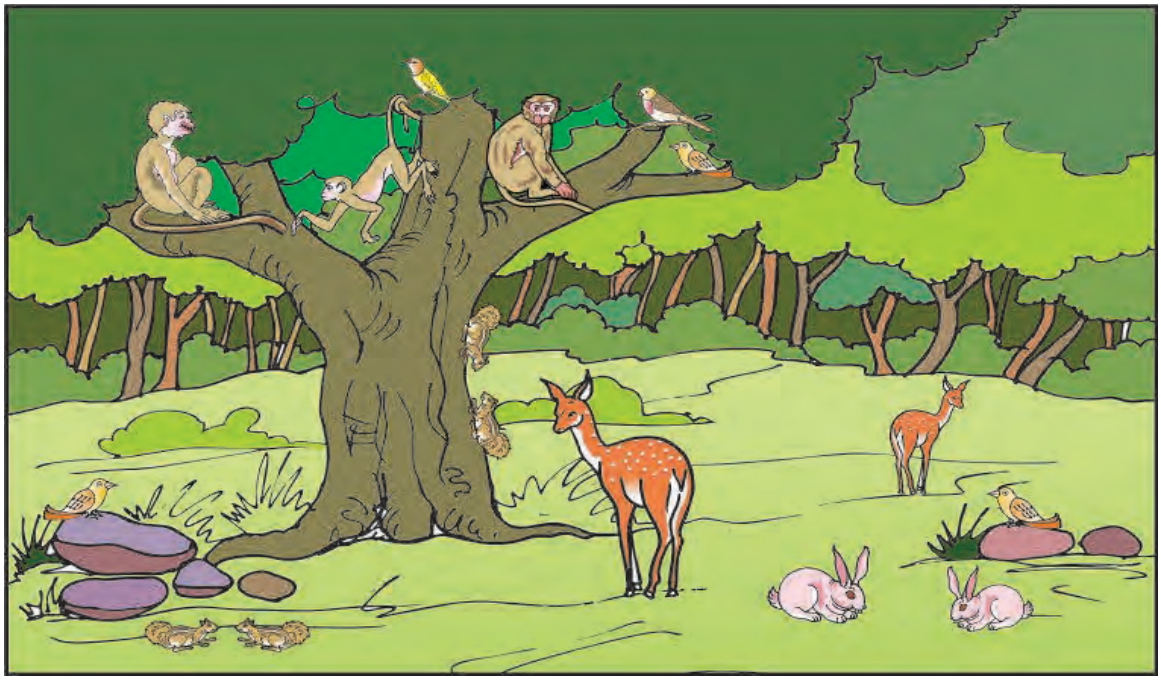

**How many are there?**

**Rabbit** ☐ 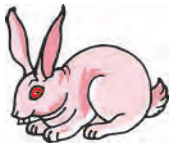

**Monkey** ☐ 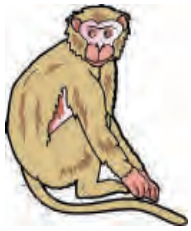

**Bird** ☐ 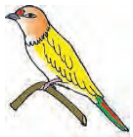

**Deer** ☐ 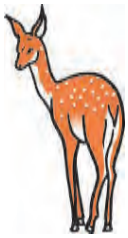

**Squirrel** ☐ 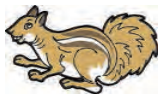

## Study the pattern and fill the appropriate number

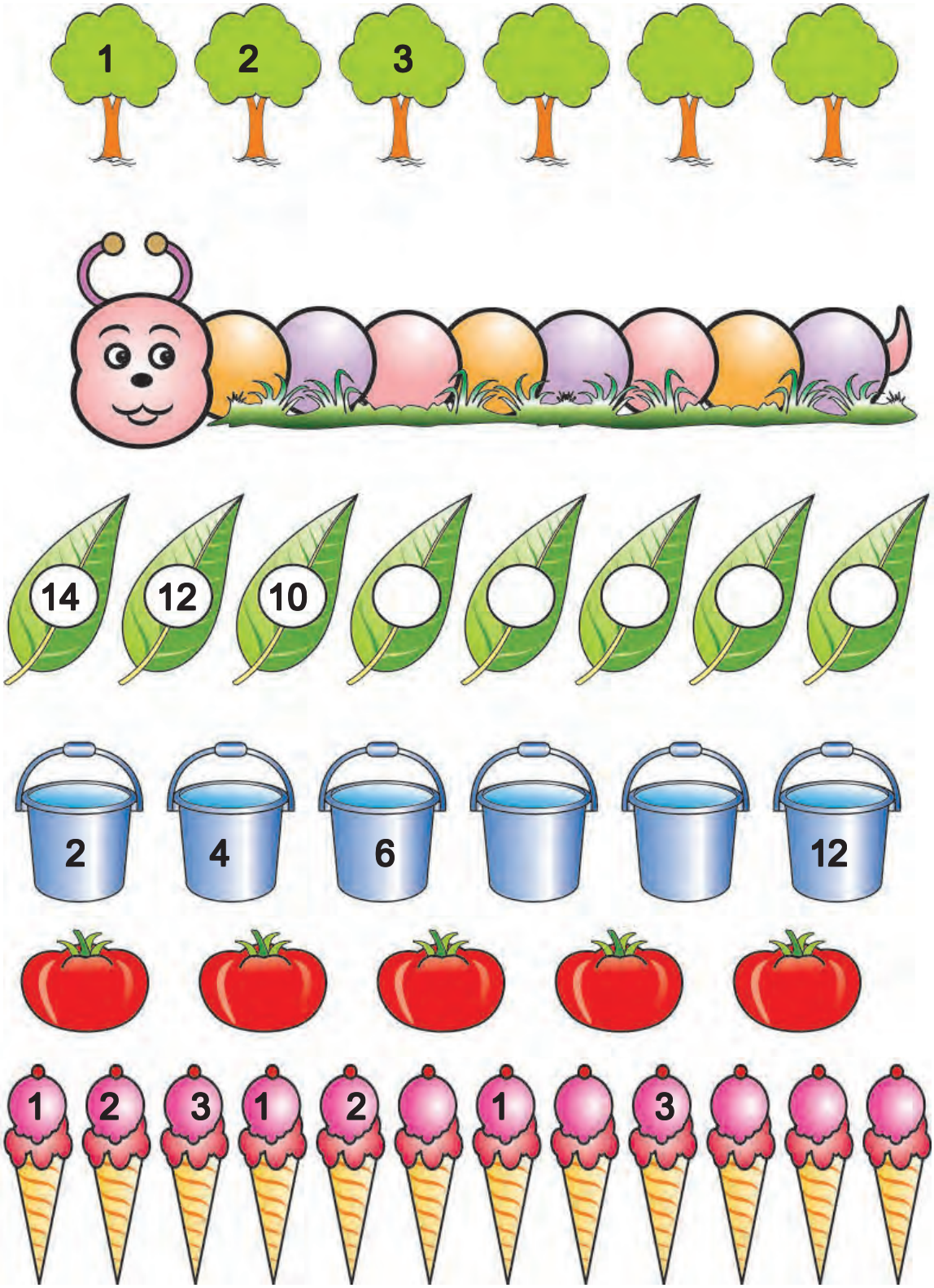

**Draw figures of your own choice.**