How Many Ponytails

Page No 124:

Question 1: Ask your friends to write their names on a paper.
Find out (a) The number of names ending with the same letter. _____ (b) One letter with which no name starts. _____ (c) The number of names starting with the same letter. _____

Answer: *Disclaimer: The purpose of this section is to make the students observe their surroundings. The answer may vary from student to student. It is highly recommended that the students prepare the answer on their own.*

Page No 125:

Question 1: ***Count and write.***

Fruit	Number of fruits
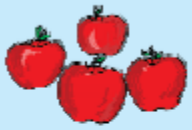	
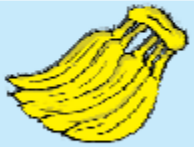	
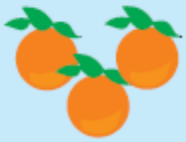	

Answer:

Fruit	Number of fruits
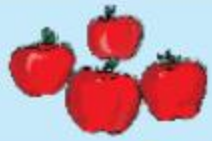	4
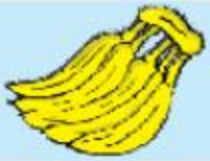	4
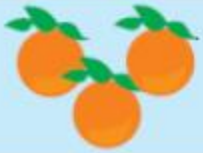	3

Question 2: Look at the children in your class. All children comb their hair in different ways. Look and write down.

Hair style	Number of children
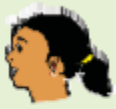	
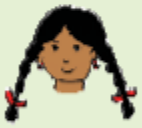	
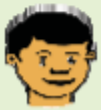	

Answer: *Disclaimer: Students are advised to prepare the answer on their own.*

Page No 126:

Question 1: Find out and fill in the blanks. (a) The number of children with 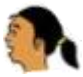 **is _____ than the number of children with** 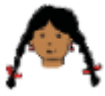 **. (*more/less*)**

(b) _____ children have 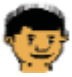 **.**

Answer: *Disclaimer: Students are advised to prepare the answer on their own.*

Question 2:

Look at the feet of children in your class. Everybody is wearing shoes, chappals or sandals. Look at the sole of the shoes or chappals. If there is a number on the sole, it is your shoe size. Fill this table:

Shoe size	Number of children
9	
10	
11	

Answer: *Disclaimer: Students are advised to prepare the answer on their own.*

Page No 127:

Question 1: ***Find Out*** (a) How many have 9 size shoes? _____ Children.

(b) The number of children with 11 size shoes is _____.

(c) The largest number of children have size shoes.

(d) The smallest number of children have size shoes.

Answer: *Disclaimer: Students are advised to prepare the answer on their own.*

Question 2: Ask your friends how many glasses of water they drink in a day and write below.

How many glasses?	Number of children

Answer: *Disclaimer: Students are advised to prepare the answer on their own.*

Question 3: ***Find Out*** (a) The number of children who drink glass of water is _____.

(b) Glasses of water is drunk by _____ children.

(c) The number of children who drink glasses of water is _____ than children who drink glasses of water. ***(More/less)***

Answer:

Disclaimer: Students are advised to prepare the answer on their own.

Page No 128:

Question 1:

Ask your friends about the colour they like most. How many children like yellow? Write the number in the table. Fill the table for other colours.

Colour liked	*Number of children*
Yellow	

Answer: ***Disclaimer: Students are advised to prepare the answer on their own.***

Question 2:

Find out and colour the box. (a) Most children like ☐ colour.

(b) Children who like ☐ colour are more than children who like ☐ colour.

(c) Children who like ☐ colour are less than children who like ☐ colour.

Answer: *Disclaimer: Students are advised to prepare the answer on their own.*