Mathematical Reasoning

1.

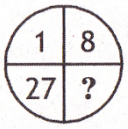

Which of the following the replaces question mark in the following?

(a) 41 (b) 64
(c) 35 (d) 61

2.

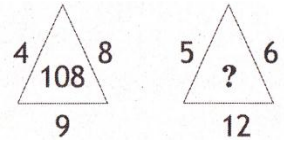

Which of the following replaces the question mark in the second triangle?

(a) 80 (b) 114
(c) 96 (d) 132

3.

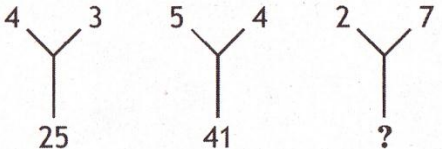

Which of the following replaces the question mark?

(a) 53 (b) 32
(c) 57 (d) 42

4.

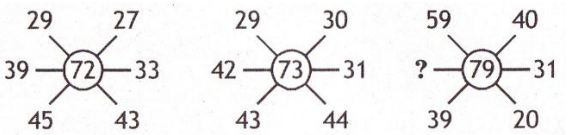

Which of the following replaces the question mark?

(a) 69 (b) 48
(c) 38 (d) 37

5.

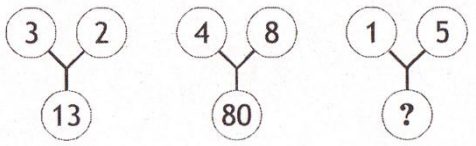

Find the missing number?

(a) 15 (b) 26
(c) 90 (d) 6

6.

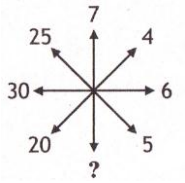

Which number will replace the question mark in the following figure?

(a) 45 (b) 35
(c) 72 (d) 64

7.

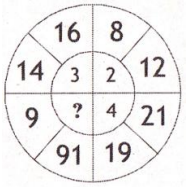

Which number will replace the question mark?

(a) 1 (b) 5
(c) 10 (d) 20

8.

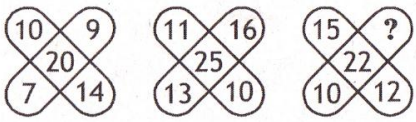

Which of the following replaces the question mark?

(a) 6 (b) 7
(c) 8 (d) 9

9. Which of the following replaces the question mark?

4	9	2
3	5	7
8	1	?

(a) 9 (b) 6
(c) 15 (d) 14

10.

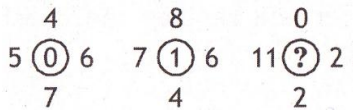

Which of the following replaces the question mark?

(a) 0 (b) 2
(c) 11 (d) 12

11.

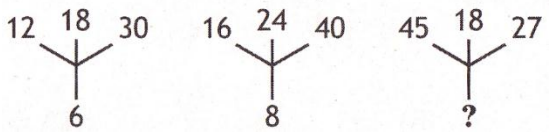

Which of the following replaces the question mark?

(a) 18 (b) 12
(c) 9 (d) 6

12.

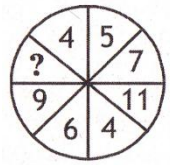

Which of the following replaces the question mark?

(a) 13 (b) 14
(c) 12 (d) 15

13.

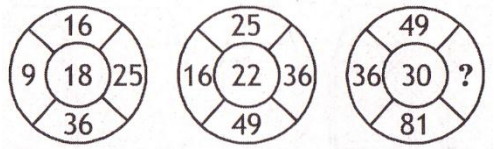

Which of the following replaces the question mark?

(a) 64 (b) 144
(c) 169 (d) 25

14.

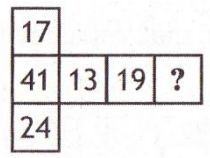

Which of the following replaces the question mark?

(a) 9 (b) 6
(c) 8 (d) 7

15.

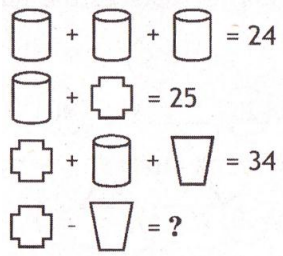

Which of the following replaces the question mark?

(a) 7 (b) 9
(c) 10 (d) 8

16.

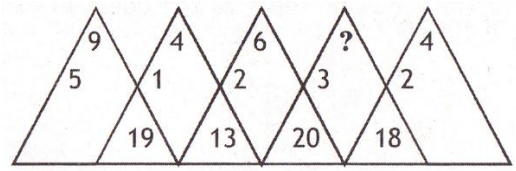

Which of the following replaces the question mark?

(a) 10 (b) 9
(c) 8 (d) 7

17.

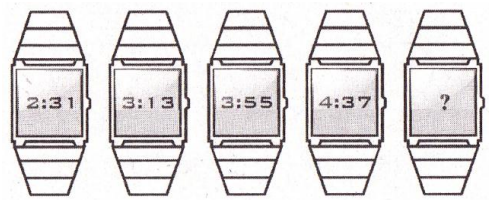

What time does the last watch show?

(a) 5:25 (b) 6:00
(c) 5:13 (d) 5:19

18.

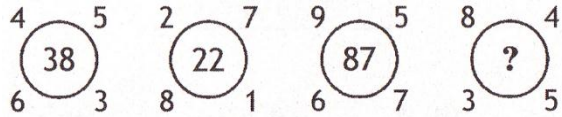

Identify the number that replaces the question mark.

(a) 45 (b) 54
(c) 47 (d) 36

19.

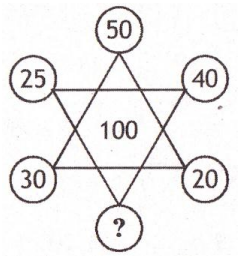

Which of the following replaces the question mark?

(a) 35 (b) 20
(c) 30 (d) 50

20.

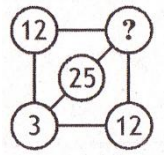

Which of the following replaces the question mark?

(a) 8 (b) 7
(c) 9 (d) 10

Answer - Key									
1. B	**2.** D	**3.** A	**4.** B	**5.** B	**6.** B	**7.** C	**8.** B	**9.** B	**10.** C
11. C	**12.** B	**13.** A	**14.** A	**15.** D	**16.** B	**17.** D	**18.** C	**19.** A	**20.** D