WEEKEND WORK SHEET

MATHEMATICS - STD 2

TOPIC- Time

1. Fill in the blanks:

a) July and August have _____ days.
b) 3 hours = _____ minutes.
c) 4 weeks = _____ days.
d) 5:30 can be written as _____
e) The shortest month is _____

2. Match the following :

a) Gandhi Jayanti - 5 September
b) Children's Day - 15 August
c) Republic Day - 2 October
d) Teacher's Day - 26 January
e) Independence Day - 14 November

3. How many days are there altogether in the months of March and April?

4. Reeta sleeps for 8 hours every day. How many hours did she sleep in the whole month of April?

5. In 2012, the school remained open for 214 days. How many days did the school remain closed?

6. Draw the hands of the clock:

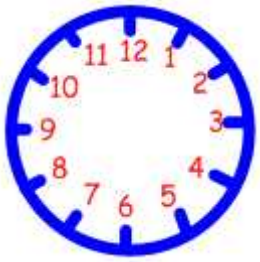

6 O' clock

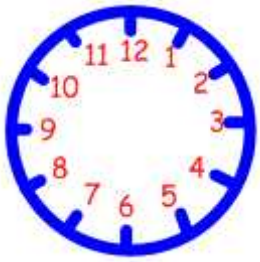

quarter past 5

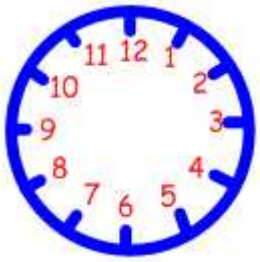

Half past 12

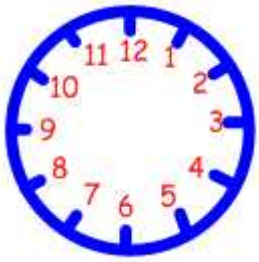

quarter to 3

7.

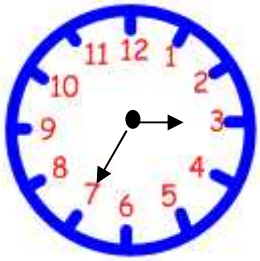

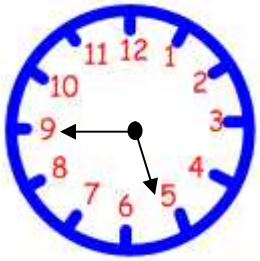

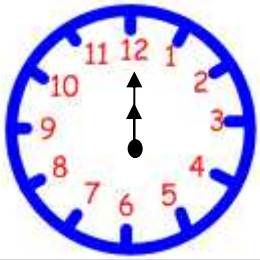

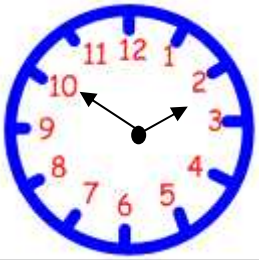

Write the time shown by each clock.

8. **Write the days of the week.**
9. **Which month has only 28/29 days?**
10. **Name the months which have 30 days in the calendar.**