Lesson - 9 Capacity

How much can these hold.

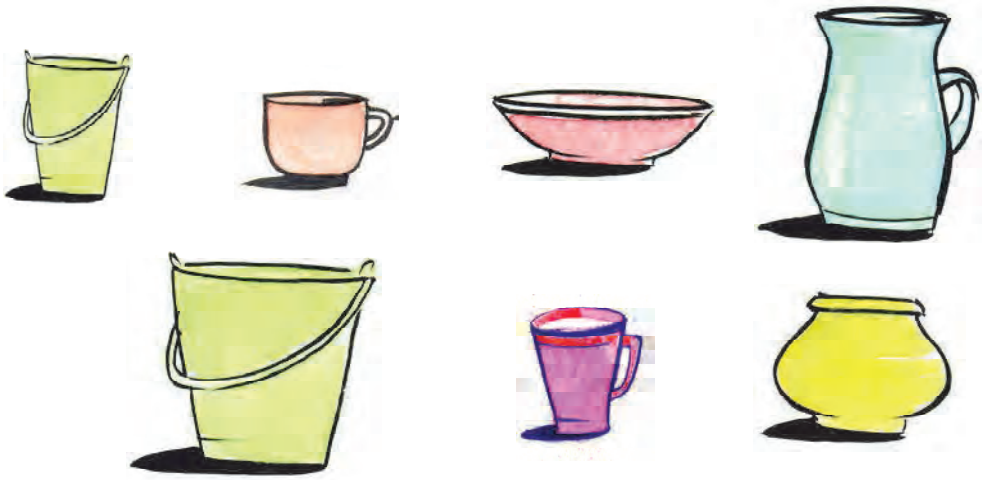

Look at the utensils given below and mention their use.

These are used to fill and measure milk, oil, water etc.

Do and tell

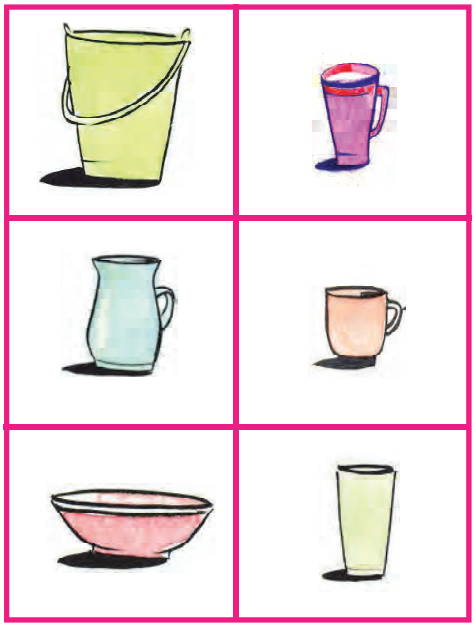

The bucket can hold..... mugs of water.

The jug can hold..... cups of water.

The bowl can hold..... glasses of water.

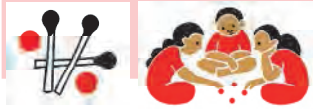

A vessel which can hold more water has more capacity and a vessel that can hold less water has less capacity.

Complete your table. First estimate and then measure and write

S.No.	Vessel	Estimation	Measured	difference
1	Lota	……..Bowl	……..Bowl	……..
2.	Bottle	……..Cup	……....Cup	……..
3.	bucket	……..Cup	….....Cup	……..
4.	jug	…... glasses	…….. glasses	……..
5.	mug	……. Bowl	…… Bowl	……..

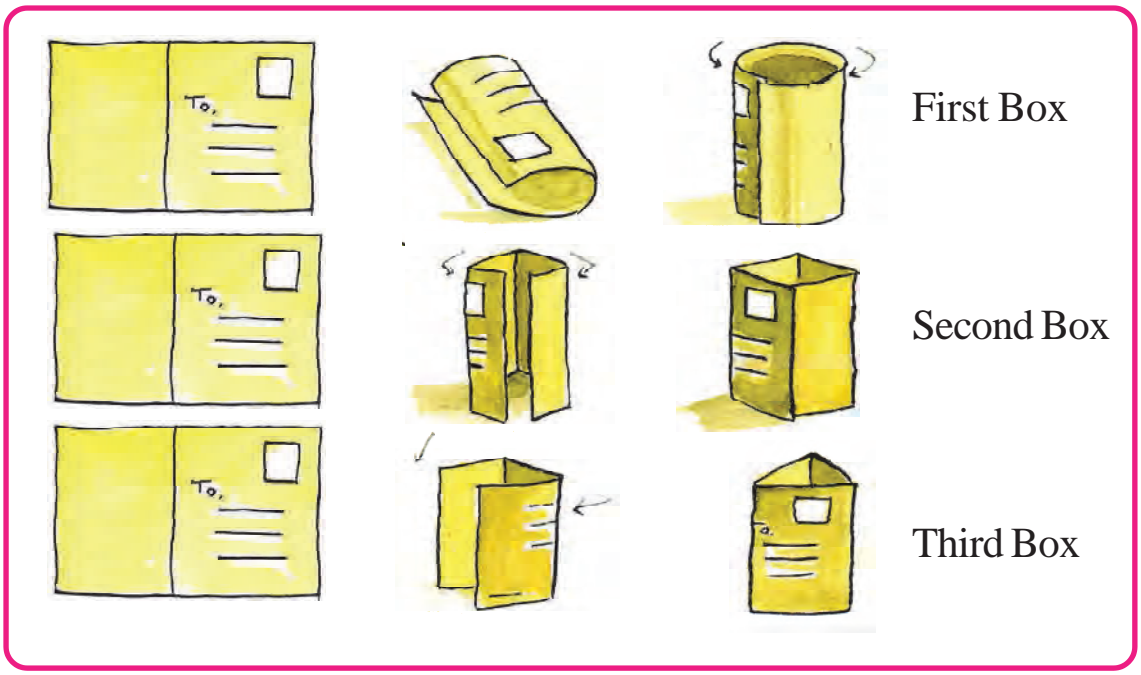

Fold a post card and make round, square and triangular boxes from it.

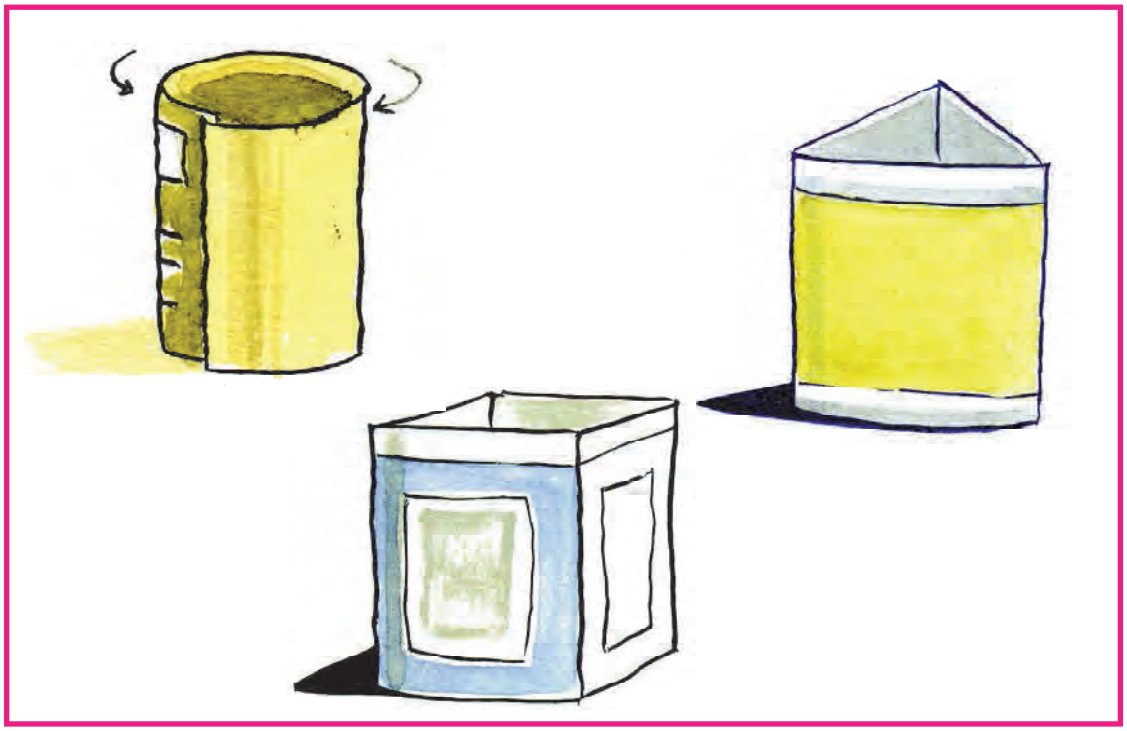

To measure, fill a match box with sand and pour it in the container again and again

Find out which box can hold more sand.

Shape	How many match boxes of sand needed

– Instead of post card you can use any other card.

– Instead of match box you can use a bottle lid or any other small box.

– Instead of sand you can put saw dust.