# Solutions

---

## Case Study Based Questions

### Case Study 1

Binary solutions can be of nine different types depending upon the nature of the solute and solvent whether solid, liquid or gas. They may be further classified as solid, liquid and gaseous solutions based on the component which acts as the solvent. However, the liquid solutions are the most important. Both solids and gases dissolve in liquids resulting in homogeneous mixtures, i.e. solutions. The solubility is governed by number of factors such as nature of solute and solvent, temperature, pressure etc. The concentrations of the solutions can be expressed in different ways such as normality, molarity, molality, mole fraction etc. Out of these, molality and mole fraction are better as they do not change with the change in temperature.

Read the given passage carefully and give the answer of the following questions:

**Q1.**

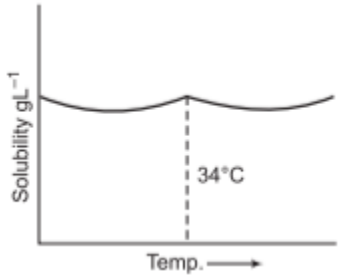

**Solubility curve of $Na_2SO_4$-$10H_20$ in water with temperature is given as:**

a. solubility process is exothermic
b. solubility process is exothermic till 34°C and endothermic after 34°C
c. solubility process is endothermic till 34°C and exothermic after -34°C
d. solubility process is endothermic

**Q2. $CuSO_4.5H_2O$ is a:**

a. solution of solid in a liquid
b. solution of liquid in a solid
c. salt only and cannot be called a solution
d. co-ordination compound of copper with water molecules as the ligands

**Q3. The molality of a sulphuric acid solution in which mole fraction of water is 0.85 is:**

a. 9.80

c. 10.58

b. 10.50

d. 11.25

**Q4. Maximum amount of a solid solute that can be dissolved in a specified amount of a given liquid solvent does not depend upon:**

a. temperature

c. pressure

b. nature of solute

d. nature of solvent

# Answers

1. (c) solubility process is endothermic till 34°C and exothermic after -34°C

2. (b) solution of liquid in a solid

3. (a) 9.80

4. (c) pressure

## Case Study 2

The four colligative properties of the dilute solutions help in calculating the molecular mass of the solute which is often called observed molecular mass. It may be same as the theoretical molecular mass (calculated from the molecular formula) if the solute behaves normally in solution. In case, it undergoes association or dissociation, the observed molar mass gives different results. The nature of the solute in solution is expressed in terms of van't Hoff factor (i) which may be 1 (if the solute behaves normally), less than 1 (if the solute associates) and more than 1 (if the solute dissociates). The extent of association or dissociation is represented by a which is:

$$\alpha = \frac{i-1}{(1/n-1)} \quad \text{or} \quad \frac{i-1}{n-1}$$

(for association) (for dissociation)

**Read the given passage carefully and give the answer of the following questions:**

**Q1. What is common in all the four colligative properties?**

**Q2. What is the expected value of van't Hoff factor for K4[Fe(CN)6] when it completely dissociates in water?**

**Q3. What is the value of van't Hoff factor for a dilute solution of $K_2SO_4$ in water?**

**OR**

**In the determination of molar mass of A*B- using colligative property, what will be the van't Hoff factor if the solute is 40% dissociated?**

# Answers

1. All of them depend upon the number of particles of the solute in the solution as well as its molar concentration.

2. K4Fe(CN)$_6$] dissociates as: 4K++ [Fe(CN)$_6$]$^3$-

$$\alpha = \frac{i-1}{(n-1)} \quad \text{or} \quad 1 = \frac{i-1}{5-1} \quad \text{or} \quad i = 4+1 = 5$$

3. $K_2$SO4 dissociates completely in water as:

$$K_2SO_4 \xrightarrow{(aq)} 2K^+(aq) + SO_4^{2-}(aq)$$

$$\alpha = \frac{i-1}{(n-1)} \quad \text{or} \quad 1 = \frac{i-1}{3-1}$$

$$\text{or} \quad i = 2+1 = 3$$

*OR*

Dissociation of A+B- may be expressed as:

$$A^+B^- \xrightleftharpoons{(aq)} A^+(aq) + B^-(aq) \qquad (n=2)$$

$$\alpha = \frac{i-1}{(n-1)}; \; 0.4 = \frac{i-1}{2-1}$$

$$\Rightarrow \qquad i = 1 + 0.4 = 1.4$$

## Case Study 3

Henna is investigating the melting point of different salt solutions. She makes a salt solution using 10 mL of water with a known mass of NaCl salt. She puts the salt solution into a freezer and leaves it to freeze. She takes the frozen salt solution out of the freezer and measures the temperature when the frozen salt solution melts. She repeats each experiment.

| S. No. | Mass of the salt used (in g) | Melting Point (in 0°C) | |
|---|---|---|---|
| | | Reading Set 1 | Reading Set 2 |
| 1. | 0.3 | –1.9 | –1.9 |
| 2. | 0.4 | –2.5 | –2.6 |
| 3. | 0.5 | –3.0 | –5.5 |
| 4. | 0.6 | –3.8 | –3.8 |
| 5. | 0.8 | –5.1 | –5.0 |
| 6. | 1.0 | –6.4 | –6.3 |

Assuming the melting point of pure water as 0°C, answer the following questions:

Q1. One temperature in the second set of results does not fit the pattern. Which temperature is that? Justify your answer.

Q2. Why did Henna collect two sets of results?

Q3. In place of NaCl, if Henna had used glucose, what would have been the melting point of the solution with 0.6 g glucose in it?

OR

What is the predicted melting point if 1.2 g of salt is added to 10 mL of water? Justify your answer. (CBSE SQP 2022-23)

# Answers

1. The melting point of ice is the freezing point of water, We can use the depression in freezing point property in this case. 3rd reading for 0.5 g does not fit the pattern. There has to be an increase in depression of freezing point and therefore decrease in freezing point so also will there be a decrease in melting point when the amount of salt is increased but the trend is not followed in this case.

2. Henna collected two sets of results because this will help to avoid error in data collection and will give more objective data.

3. Given: Mass of glucose, $W_2$ = 0.6 g
Molar mass of glucose, $M_2$ = 180 g mol-1
Mass of water, $W_1$ = 10 g

$$\Delta T_f\,(\text{glucose}) = 1 \times K_f \times \frac{0.6 \times 1000}{180 \times 10} \quad ...(1)$$

Again, molar mass of NaCl, $M_2 = 58.5$ g

$$\Delta T_f\,(\text{NaCl}) = 3.8°\text{C}$$

$$\Delta T_f\,(\text{NaCl}) = 2 \times K_f \times \frac{0.6 \times 1000}{58.5 \times 10} \quad ...(2)$$

$$3.8 = 2 \times K_f \times \frac{0.6 \times 1000}{58.5 \times 10}$$

On dividing eq. (1) by eq. (2), we get

$$\frac{\Delta T_f\,(\text{glucose})}{3.8} = \frac{58.5}{2 \times 180}$$

or $\Delta T_f\,(\text{glucose}) = 0.62$

Freezing point or melting point = –0.62°C

**OR**

Depression in freezing point is directly proportional to molality (mass of solute when the amount of solvent remains same)

0.3 g salt will cause depression of 1.9°C.

0.6 g salt will cause depression of 3.8°C.

1.2 g salt will cause depression of 3.8 x 2 = 7.6°C

So, the predicted melting point is 7.6°C.

# Solutions for Questions 4 to 13 are Given Below

## Case Study 4

**Read the passage given below and answer the following questions :**

The concentration of a solute is very important in studying chemical reactions because it determines how often molecules collide in solution and thus indirectly determine the rate of reactions and the conditions at equilibrium.

There are several ways to express the amount of solute present in a solution. The concentration of a solution is a measure of the amount of solute that has been dissolved in a given amount of solvent or solution. Concentration can be expressed in terms of molarity, molality, parts per million, mass percentage, volume percentage, etc.

**The following questions are multiple choice questions. Choose the most appropriate answer :**

**(i)** A solution is prepared using aqueous KI which is turned out to be 20% *w/w*. Density of KI is 1.202 g/mL. The molality of the given solution and mole fraction of solute are respectively

(a) 1.95 m, 0.120 (b) 1.5 m, 0.0263

(c) 2.5 m, 0.0569 (d) 3.0 m, 0.0352

**OR**

The molarity (in mol $L^{-1}$) of the given solution will be

(a) 1.56 (b) 1.89 (c) 0.263 (d) 1.44

**(ii)** Which of the following is correct relationship between mole fraction and molality?

(a) $x_2 = \frac{mM_1}{1+mM_1}$ (b) $x_2 = \frac{mM_1}{1-mM_1}$

(c) $x_2 = \frac{1+mM_1}{mM_1}$ (d) $x_2 = \frac{1-mM_1}{mM_1}$

**(iii)** Which of the following is temperature dependent?

(a) Molarity (b) Molality

(c) Mole fraction (d) Mass percentage

**(iv)** Which of the following is true for an aqueous solution of the solute in terms of concentration?

(a) 1 M = 1 m (b) 1 M > 1 m

(c) 1 M < 1 m (d) Cannot be predicted

## Case Study 5

**Read the passage given below and answer the following questions :**

At 298 K, the vapour pressure of pure benzene, $C_6H_6$ is 0.256 bar and the vapour pressure of pure toluene $C_6H_5CH_3$ is 0.0925 bar. Two mixtures were prepared as follows :

(I) 7.8 g of $C_6H_6$ + 9.2 g of toluene

(II) 3.9 g of $C_6H_6$ + 13.8 g of toluene

**The following questions are multiple choice questions. Choose the most appropriate answer :**

**(i)** The total vapour pressure (bar) of solution I is

(a) 0.128 (b) 0.174 (c) 0.198 (d) 0.258

**(ii)** Which of the given solutions have higher vapour pressure?

(a) I (b) II

(c) Both have equal vapour pressure (d) Cannot be predicted

**(iii)** Mole fraction of benzene in vapour phase in solution I is

(a) 0.128 (b) 0.174 (c) 0.734 (d) 0.266

**(iv)** Which of the following statements is/are correct?

(I) Mole fraction of toluene in vapour phase is more in solution I.

(II) Mole fraction of toluene in vapour phase is less in solution I.

(III) Mole fraction of benzene in vapour phase is less in solution I.

(a) Only II (b) Only I (c) I and III (d) II and III

**OR**

Solution I is an example of a/an

(a) ideal solution (b) non-ideal solution with positive deviation

(c) non-ideal solution with negative deviation (d) can't be predicted.

## Case Study 6

**Read the passage given below and answer the following questions :**

An ideal solution may be defined as the solution which obeys Raoult's law exactly over the entire range of concentration. The solutions for which vapour pressure is either higher or lower than that predicted by Raoult's law are called non-ideal solutions.

Non-ideal solutions can show either positive or negative deviations from Raoult's law depending on whether the $A$–$B$ interactions in solution are stronger or weaker than $A - A$ and $B - B$ interactions.

**The following questions are multiple choice questions. Choose the most appropriate answer :**

**(i)** Which of the following solutions is/are ideal solution(s)?

(I) Bromoethane and iodoethane (II) Acetone and chloroform

(III) Benzene and acetone (IV) $n$-heptane and $n$-hexane

(a) only I (b) I and II (c) II and III (d) I and IV

**OR**

For which of the following solutions $\Delta H_{mix}$ and $\Delta V_{mix}$ is negative?

(a) Acetone and aniline (b) Ethyl alcohol and cyclohexane

(c) Acetone and $CS_2$ (d) Benzene and toluene

(ii) Which of the following is not true for positive deviations?

(a) The $A$–$B$ interactions in solution are weaker than the $A$ –$A$ and $B$ –$B$ interactions.

(b) $P_A < P_A^\circ x_A$ and $P_B < P_B^\circ x_B$

(c) Carbon tetrachloride and chloroform mixture is an example of positive deviations.

(d) All of these.

(iii) For water and nitric acid mixture which of the given graph is correct?

(a)
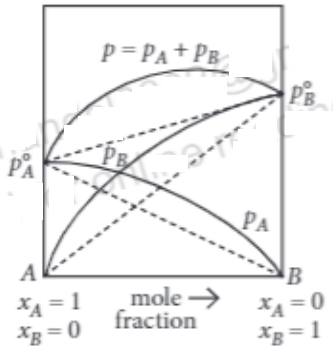


(b)
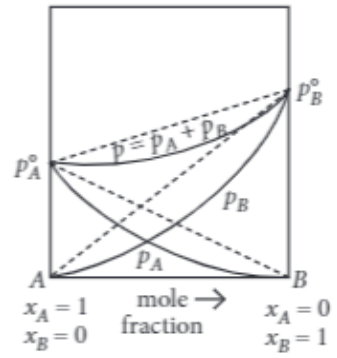


(c) Both of these

(d) None of these

(iv) Water-HCl mixture

I. shows positive deviations

II. forms minimum boiling azeotrope

III. shows negative deviations

IV. forms maximum boiling azeotrope

(a) I and II

(b) II and III

(c) I and IV

(d) III and IV

## Case Study 7

**Read the passage given below and answer the following questions :**

The properties of the solutions which depend only on the number of solute particles but not on the nature of the solute are called colligative properties. Relative lowering in vapour pressure is also an example of colligative properties.

For an experiment, sugar solution is prepared for which lowering in vapour pressure was found to be 0.061 mm of Hg. (Vapour pressure of water at 20°C is 17.5 mm of Hg.)

**The following questions are multiple choice questions. Choose the most appropriate answer :**

(i) Relative lowering of vapour pressure for the given solution is

(a) 0.00348 (b) 0.061 (c) 0.122 (d) 1.75

(ii) The vapour pressure (mm of Hg) of solution will be

(a) 17.5 (b) 0.61 (c) 17.439 (d) 0.00348

(iii) Mole fraction of sugar in the solution is

(a) 0.00348 (b) 0.9965 (c) 0.061 (d) 1.75

**OR**

If weight of sugar taken is 5 g in 108 g of water then molar mass of sugar will be

(a) 358 (b) 120 (c) 240 (d) 400

(iv) The vapour pressure (mm of Hg) of water at 293 K when 25 g of glucose is dissolved in 450 g of water is

(a) 17.2 (b) 17.4 (c) 17.120 (d) 17.02

## Case Study 8

**Read the passage given below and answer the following questions :**

Few colligative properties are :

(a) relative lowering of vapour pressure : depends only on molar concentration of solute (mole fraction) and independent of its nature.

(b) depression in freezing point : it is proportional to the molal concentration of solution.

(c) elevation of boiling point : it is proportional to the molal concentration of solute.

(d) osmotic pressure : it is proportional to the molar concentration of solute.

A solution of glucose is prepared with 0.052 g at glucose in 80.2 g of water. ($K_f$ = 1.86 K kg mol$^{-1}$ and $K_b$ = 5.2 K kg mol$^{-1}$)

**The following questions are multiple choice questions. Choose the most appropriate answer :**

**(i)** Molality of the given solution is

(a) 0.0052 m (b) 0.0036 m (c) 0.0006 m (d) 1.29 m

**(ii)** Boiling point for the solution will be

(a) 373.05 K (b) 373.15 K (c) 373.02 K (d) 372.98 K

**(iii)** The depression in freezing point of solution will be

(a) 0.0187 K (b) 0.035 K (c) 0.082 K (d) 0.067 K

**(iv)** Mole fraction of glucose in the given solution is

(a) $6.28 \times 10^{-5}$ (b) $1.23 \times 10^{-4}$ (c) 0.00625 (b) 0.00028

**OR**

If same amount of sucrose ($C_{12}H_{22}O_{11}$) is taken instead of glucose then

(a) elevation in boiling point will be higher (b) depression in freezing point will be higher

(c) depression in freezing point will be lower (d) both (a) and (b)

## Case Study 9

**Read the passage given below and answer the following questions :**

The solubility of gases increases with increase of pressure. William Henry made a systematic investigation of the solubility of a gas in a liquid. According to Henry's law "the mass of a gas dissolved per unit volume of the solvent at constant temperature is directly proportional to the pressure of the gas in equilibrium with the solution".

Dalton during the same period also concluded independently that the solubility of a gas in a liquid solution depends upon the partial pressure of the gas. If we use the mole fraction of gas in the solution as a measure of its solubility, then Henry's law can be modified as "the partial pressure of the gas in the vapour phase is directly proportional to the mole fraction of the gas in the solution".

**The following questions are multiple choice questions. Choose the most appropriate answer :**

**(i)** Henry's law constant for the solubility of methane in benzene at 298 K is $4.27 \times 10^5$ mm Hg. The solubility of methane in benzene at 298 K under 760 mm Hg is

(a) $4.27 \times 10^{-5}$ (b) $1.78 \times 10^{-3}$

(c) $4.27 \times 10^{-3}$ (d) $1.78 \times 10^{-5}$

(ii) The partial pressure of ethane over a saturated solution containing $6.56 \times 10^{-2}$ g of ethane is 1 bar. If the solution contains $5.00 \times 10^{-2}$ g of ethane then what will be the partial pressure (in bar) of the gas?

(a) 0.762 (b) 1.312 (c) 3.81 (d) 5.0

(iii) $K_H$ ($K$ bar) values for $Ar_{(g)}$, $CO_{2(g)}$, $HCHO_{(g)}$ and $CH_{4(g)}$ are 40.39, 1.67, $1.83 \times 10^{-5}$ and 0.413 respectively. Arrange these gases in the order of their increasing solubility.

(a) $HCHO < CH_4 < CO_2 < Ar$ (b) $HCHO < CO_2 < CH_4 < Ar$

(c) $Ar < CO_2 < CH_4 < HCHO$ (d) $Ar < CH_4 < CO_2 < HCHO$

(iv) When a gas is bubbled through water at 298 K, a very dilute solution of the gas is obtained. Henry's law constant for the gas at 298 K is 150 kbar. If the gas exerts a partial pressure of 2 bar, the number of millimoles of the gas dissolved in 1 L of water is

(a) 0.55 (b) 0.87 (c) 0.37 (d) 0.66

**OR**

Which of the following statements is correct?

(a) $K_H$ increases with increase of temperature

(b) $K_H$ decreases with increase of temperature

(c) $K_H$ remains constant with increase of temperature

(d) $K_H$ first increases then decreases, with increase of temperature.

## Case Study 10

**Read the passage given below and answer the following questions :**

At the freezing point of a solvent, the solid and the liquid are in equilibrium. Therefore, a solution will freeze when its vapour pressure becomes equal to the vapour pressure of the pure solid solvent.

It has been observed that when a non-volatile solute is added to a solvent, the freezing point of the solution is always lower than that of the pure solvent. Depression in freezing point can be given as, $\Delta T_f = K_f m$

Where, $K_f$ = Molal freezing point depression constant

or we can write, $\Delta T_f = \dfrac{K_f \times W_B \times 1000}{W_A \times M_B}$

**In these questions (Q. No. i-iv), a statement of assertion followed by a statement of reason is given. Choose the correct answer out of the following choices.**

(a) Assertion and reason both are correct statements and reason is correct explanation for assertion.

(b) Assertion and reason both are correct statements but reason is not correct explanation for assertion.

(c) Assertion is correct statement but reason is wrong statement.

(d) Assertion is wrong statement but reason is correct statement.

(i) **Assertion :** 0.1 M solution of glucose has same depression in the freezing point as 0.1 M solution of urea.
**Reason :** $K_f$ for both has same value.

**OR**

**Assertion :** Increasing pressure on pure water decreases its freezing point.
**Reason :** Density of water is maximum at 273 K.

(ii) **Assertion :** Larger the value of cryoscopic constant of the solvent, lesser will be the freezing point of the solution.
**Reason :** Extent of depression in the freezing point depends on the nature of the solvent.

(iii) **Assertion :** The water pouch of instant cold pack for treating athletic injuries breaks when squeezed and $NH_4NO_3$ dissolves thus lowering the temperature.
**Reason :** Addition of non-volatile solute into solvent results into depression of freezing point of solvent.

(iv) **Assertion :** If a non-volatile solute is mixed in a solution then elevation in boiling point and depression in freezing point both will be same.
**Reason :** Elevation in boiling point and depression in freezing point both depend on number of particles of solute.

## Case Study 11

**Read the passage given below and answer the following questions :**

According to Raoult's law, the partial pressure of two components of the solution may be given as :

$$p_A = p_A^\circ x_A \text{ and } p_B = p_B^\circ x_B$$

For an ideal solution (obeys Raoult's law always)

$$\Delta H_{mix} = 0, \Delta V_{mix} = 0$$

All solutions do not obey Raoult's law over entire range of concentration. These are known as non-ideal solutions.
For non-ideal solutions, $p_A \neq p_A^\circ x_A$ or $p_B \neq p_B^\circ x_B$
Positive deviation $\Rightarrow p_A > p_A^\circ x_A$ and $p_B > p_A^\circ x_B$
Negative deviation $\Rightarrow p_A < p_A^\circ x_A$ and $p_B < p_B^\circ x_B$

**In these questions (Q. No. i-iv), a statement of assertion followed by a statement of reason is given. Choose the correct answer out of the following choices.**

(a) Assertion and reason both are correct statements and reason is correct explanation for assertion.
(b) Assertion and reason both are correct statements but reason is not correct explanation for assertion.
(c) Assertion is correct statement but reason is wrong statement.
(d) Assertion is wrong statement but reason is correct statement.

(i) **Assertion :** An ideal solution obeys Raoult's law.
**Reason :** In an ideal solution, solute-solute as well as solvent-solvent interactions are similar to solute-solvent interactions.

(ii) **Assertion :** Acetone and aniline show negative deviations.
**Reason :** H–bonding between acetone and aniline is stronger than that between acetone-acetone and aniline-aniline.

(iii) **Assertion :** Azeotropic mixtures are formed only by non-ideal solutions and they may have boiling points either greater than both the components or lesser than both the components.
**Reason :** The composition of the vapour phase is same as that of the liquid phase of an azeotropic mixture.

**OR**

**Assertion :** The solutions which show negative deviations from Raoult's law are called maximum boiling azeotropes.
**Reason :** 68% nitric acid and 32% water by mass form maximum boiling azeotrope.

(iv) **Assertion :** $\Delta H_{mix}$ and $\Delta V_{mix}$ are positive for an ideal solution.
**Reason :** The interactions between the particles of the components of an ideal solution are almost identical as between particles in the liquids.

## Case Study 12

**Read the passage given below and answer the following questions :**

The phenomenon of the flow of solvent through a semipermeable membrane from pure solvent to the solution is called osmosis.

Sometimes a pressure is applied to stop the process of osmosis, this is known as osmotic pressure. It is denoted by $\pi$. Osmotic pressure is expressed as : $\pi = CRT$

Since, osmotic pressure depends upon the molar concentration of solution, therefore it is a colligative property.

**In these questions (Q. No. i-iv), a statement of assertion followed by a statement of reason is given. Choose the correct answer out of the following choices.**

(a) Assertion and reason both are correct statements and reason is correct explanation for assertion.

(b) Assertion and reason both are correct statements but reason is not correct explanation for assertion.

(c) Assertion is correct statement but reason is wrong statement.

(d) Assertion is wrong statement but reason is correct statement.

(i) **Assertion :** If red blood cells were removed from the body and placed in pure water, pressure inside the cells increases.
**Reason :** The concentration of salt content in the cells increases.

**OR**

**Assertion :** The osmotic pressure of a solution obtained by mixing 100 mL of 3.4% solution of urea and 100 mL of 1.6% solution of cane sugar at 293 K is 7.46 bar.
**Reason :** The total osmotic pressure will be equal to the sum of partial osmotic pressures.

(ii) **Assertion :** When a solution is separated from the pure solvent by a semipermeable membrane, the solvent molecules pass through it from pure solvent side to the solution side.
**Reason :** Diffusion of solvent occurs from a region of high concentration to a region of low concentration solution.

(iii) **Assertion :** Two solutions having same osmotic pressure at a given temperature are called isotonic solutions.
**Reason :** Osmotic pressure is not a colligative property.

(iv) **Assertion :** The preservation of meat by salting and fruits by adding sugar protects against bacterial action.
**Reason :** A bacterium on salted meat or candid fruit loses water due to osmosis shrivels and ultimately dies.

## Case Study 13

**Read the passage given below and answer the following questions :**

If some solute is added to a solvent, the boiling point of solution increases. This is known as elevation in boiling point.

$\Delta T_b = K_b m$ where, $K_b$ = Molal elevation constant

$\Delta T_b \propto m$

Hence, it is a colligative property.

Also, $K_b = \dfrac{MRT_b^2}{\Delta_{vap}H \times 1000}$

where, $M$ = Molar mass of solvent

$\Delta_{vap}H$ = Enthalpy of vaporisation

Molar mass can also be calculated using elevation in boiling point.

$$M_B = \frac{K_b \times W_B \times 1000}{\Delta T_b \times W_A}$$

**In these questions (Q. No. i-iv), a statement of assertion followed by a statement of reason is given. Choose the correct answer out of the following choices.**

(a) Assertion and reason both are correct statements and reason is correct explanation for assertion.

(b) Assertion and reason both are correct statements but reason is not correct explanation for assertion.

(c) Assertion is correct statement but reason is wrong statement.

(d) Assertion is wrong statement but reason is correct statement.

**(i)** **Assertion :** In a pressure cooker, the water is brought to boil. The cooker is then removed from the stove. Now on removing the lid of pressure cooker, the water starts boiling again.
**Reason :** The impurities in water bring down its boiling point.

**(ii)** **Assertion :** On dissolving 3.24 g of sulphur in 40 g of benzene, boiling point of solution get higher than that of benzene by 0.081 K, then the formula of sulphur is $S_8$. ($K_b$ for benzene = 2.53 K kg $mol^{-1}$)
**Reason :** Molecular mass of sulphur comes out to be 253.

**(iii)** **Assertion :** When sugar is added to water, boiling point of water increases.
**Reason :** When a non-volatile solute is added to a solvent, elevation in boiling point is observed.

**(iv)** **Assertion :** Cooking time in pressure cookers is reduced.
**Reason :** Boiling point inside the pressure cooker in raised.

**OR**

**Assertion :** Elevation in boiling point of two isotonic solutions is same.
**Reason :** Boiling point depends upon the concentration of the solute.

**4.** (i) (b): Molar mass of KI = 166 g/mol

$$n_{KI} = \frac{20}{166} = 0.12 \text{ mol}$$

$$\text{Molality} = \frac{n_{KI}}{w_{H_2O}} \times 1000 = \frac{0.12}{80} \times 1000 = 1.5 \text{ m}$$

$n_{KI} = 0.12$ and $n_{water} = \frac{80}{18} = 4.44$

$$x_{KI} = \frac{n_{KI}}{n_{KI} + n_{H_2O}} = \frac{0.12}{0.12 + 4.44} = 0.0263$$

OR

(d) : Density of solution = 1.202 g/mL

$$\text{Volume of solution} = \frac{100 \text{ g}}{1.202 \text{ g/mL}} = 83.2 \text{ mL}$$

$$\text{Molarity} = \frac{n_{KI}}{\text{Volume of solution in L}}$$

$$= \frac{0.120 \text{ mol}}{0.0832 \text{ L}} = 1.4423 \text{ mol L}^{-1}$$

(ii) (a) : $x_2 = \frac{n_2}{n_1 + n_2}$; $x_1 = \frac{n_1}{n_1 + n_2}$; $\frac{x_2}{x_1} = \frac{n_2}{n_1}$

$$\frac{x_2}{x_1} = \frac{m_2 / M_2}{m_1 / M_1} = \frac{m_2}{m_1} \times \frac{M_1}{M_2} \quad \text{...(i)}$$

$$\text{Molality} = \frac{n_2}{m_1} = \frac{m_2}{M_2 \times m_1} \quad \text{...(ii)}$$

From(i) and (ii), $m = \frac{x_2}{x_1} \times \frac{1}{M_1}$; $x_1 = 1 - x_2$

Hence, $x_2 = \frac{mM_1}{1 + mM_1}$

(iii) (a): Mass does not depend on temperature while volume does. Hence, molarity depends on temperature.

(iv) (b): 1 M solution contains 1 mole of solute in less than 1000 g of the solvent whereas 1 m solution has 1 mole of the solute in 1000 g of the solvent.

**5.** (i) (b) : Moles of $C_6H_6 = \frac{7.8}{78} = 0.1$

Moles of $C_6H_5CH_3 = \frac{9.2}{92} = 0.1$

Mole fraction of $C_6H_6 = \frac{0.1}{0.1 + 0.1} = 0.5$

$\Rightarrow$ Mole fraction of $C_6H_5CH_3 = 0.5$

Vapour pressure of toluene = Vapour pressure of pure toluene × mole fraction of toluene

$= 0.0925 \times 0.5 = 0.04625$

Vapour pressure of benzene $= 0.256 \times 0.5 = 0.128$

Total vapour pressure of solution = 0.17425

(ii) (a): Moles of benzene in solution-II $= \frac{3.9}{78} = 0.05$

Moles of toluene in solution-II $= \frac{13.8}{92} = 0.15$

Vapour pressure of solution

$= 0.256 \times 0.05 + 0.0925 \times 0.15$

$= 0.0128 + 0.013875 = 0.026675$

(iii) (c) : Mole fraction of benzene in vapour phase

$$y_{benzene} = \frac{p_{benzene}}{P_{total}} = \frac{0.128}{0.17425} = 0.734$$

(iv) (a): Mole fraction of toluene in vapour phase in solution-I $= \frac{0.04625}{0.17425} = 0.2654$

Mole fraction of toluene in vapour phase in solution-II

$$= \frac{0.013875}{0.026675} = 0.520$$

Mole fraction of toluene in vapour phase in solution-II is greater than in solution-I.

Hence, statement II is correct.

Mole fraction of benzene in vapour phase in solution – I = 0.734

Mole fraction of benzene in vapour phase in solution-II $= \frac{0.0128}{0.026675} = 0.479$

Thus, mole fraction of benzene in vapour phase is less in solution-II.

OR

(a) : Benzene and toluene form an ideal solution.

**6.** (i) (d) : II represents negative deviations and III represents positive deviations.

OR

(a) : Acetone and aniline mixture represents negative deviations from Raoult's law hence for this mixture, $\Delta H_{mix}$ and $\Delta V_{mix}$ is negative.

(ii) (b): For positive deviations $p_A > p_A^\circ x_A$ and $p_B > p_B^\circ x_B$

(iii) (b): Water and nitric acid mixture shows negative deviations from Raoult's law, hence

$p_A < p_A^\circ x_A$ and $p_B < p_B^\circ x_B$

(iv) (d): Water–HCl mixture shows negative

deviations from Raoult's law and solutions showing negative deviations from ideal behaviour form maximum boiling azeotrope.

**7.** **(i) (a)** : Vapour pressure of water ($p_A^\circ$) = 17.5 mm of Hg

Lowering of vapour pressure ($p_A^\circ - p_A$) = 0.061

Relative lowering of vapour pressure

$$= \frac{p_A^\circ - p_A}{p_A^\circ} = \frac{0.061}{17.5} = 0.00348$$

**(ii) (c)** : $p$ = Vapour pressure of solvent – lowering in vapour pressure = 17.5 – 0.061 = 17.439 mm of Hg

**(iii) (a)** : $\frac{p_A^\circ - p_A}{p_A^\circ} = x_B = 0.00348$

Hence, mole fraction of sugar = 0.00348

**OR**

(c) : $M_B = \frac{w_B M_A}{w_A\left(\frac{p_A^\circ - p_A}{p_A^\circ}\right)}$

$w_B = 5$ g, $M_A = 18$ g, $w_A = 108$ g

$$M_B = \frac{5\times18}{108\times0.00348} = 240$$

**(iv) (b)**: $\frac{p_A^\circ - p_A}{p_A^\circ} = x_B = \frac{w_B \times M_A}{M_B \times w_A}$

$$\frac{17.5 - p_A}{17.5} = \frac{25\times18}{450\times180} = 5.56\times10^{-3}$$

$17.5 - p_A = 17.5 \times 5.56 \times 10^{-3}$

$17.5 - p_A = 0.0973$

$p = 17.40$ mm Hg

**8.** **(i) (b)** : $m = \frac{0.052}{180} \times \frac{1000}{80.2} = 0.0036$

**(ii) (c)** : $\Delta T_b = K_b \times m = 5.2 \times 0.0036 = 0.0187$ K

$T_b = 373 + 0.0187 = 373.0187$ K $\approx$ 373.02 K

**(iii) (d)**: $\Delta T_f = K_f \times m = 1.86 \times 0.0036 = 0.067$ K

**(iv) (a)** : Moles of glucose $= \frac{0.052}{180} = 0.00028$

Moles of water $= \frac{80.2}{18} = 4.455$

Mole fraction of glucose $= \frac{0.00028}{4.45 + 0.00028} = 6.28 \times 10^{-5}$

**OR**

**(c)** : Depression in freezing point or elevation in boiling point is proportional to molarity which is proportional to number of moles.

For same amount, higher the molar mass of solute lower will be number of moles. Hence, lower will be the colligative property.

**9.** **(i) (b)**: $K_H = 4.27 \times 10^5$ mm Hg

$p = 760$ mm Hg

According to Henry's law, $p = K_H \times x_{CH_4}$

$$x_{CH_4} = \frac{p}{K_H} = \frac{760}{4.27\times10^5} = 1.78\times10^{-3}$$

**(ii) (a)** : According to Henry's law, $m = K_H \times p$

$6.56 \times 10^{-2} = K_H \times 1$

$K_H = 6.56 \times 10^{-2}$

For another case, $5 \times 10^{-2} = 6.56 \times 10^{-2} \times p$

$$p = \frac{5\times10^{-2}}{6.56\times10^{-2}} = 0.762 \text{ bar}$$

**(iii) (c)** : Higher the value of $K_H$ at a given pressure, the lower is the solubility of the gas.

**(iv) (c)** : The mole fraction of the gas in solution

$$x = \frac{p}{K_H} = \frac{1}{150\times10^3}$$

If $n$ is the number of moles of gas in a solution of 1 L of water containing 55.5 mol then

$$x = \frac{n}{n+55.5} \text{ or, } \frac{n}{55.5} = \frac{1}{150\times10^3}$$

[$n + 55.5 \approx 55.5$, as $n$ is very small]

$$n = \frac{55.5}{150}\times10^{-3} = 0.37 \text{ millimoles}$$

**OR**

**(a)**

**10.** **(i) (b)**: Depression in freezing point is a colligative property which depends on the number of particles present in the solution. As both 0.1 M solution of glucose and 0.1 M solution of urea contain same number of moles (number of particles) therefore, both will have same depression in freezing point.

**OR**

**(c)** : Density of water is maximum at 4°C *i.e.*, 277 K.

**(ii) (a)**

**(iii) (a)** : Freezing point of a substance is defined as the temperature at which the vapour pressure of its liquid is equal to the vapour pressure of the corresponding solid. Since the addition of a non-volatile solute always lowers the vapour pressure of solvent, therefore it will be in equilibrium with solid phase at a lower pressure and hence at a lower temperature.

(iv) (d): Elevation in boiling point ($\Delta T_b$) = $K_b \times m$
Depression in freezing point ($\Delta T_f$) = $K_f \times m$
Elevation in boiling point and depression in freezing point are colligative properties *i.e.*, they depend only on the number of particles of the solute. Value of $K_b$ and $K_f$ are different, so $\Delta T_b$ and $\Delta T_f$ are also different.

**11.** (i) (a)

(ii) (a)

(iii) (b): Non-ideal solutions with positive deviation *i.e.*, having more vapour pressure than expected, boil at lower temperature while those with negative deviation boil at higher temperature than those of the components.

**OR**

(b)

(iv) (d) : For ideal solution, $\Delta H_{mix} = 0$, $\Delta V_{mix} = 0$

**12.** (i) (c) : If the red blood cells are placed in pure water, pressure inside the cells increases as the water is drawn in and the cell swells.

**OR**

(a) : (i) Osmotic pressure of urea
$w_B = 3.4$ g, $V = 200$ mL $= 0.2$ L, $T = 293$ K
$M_B = 60$, $R = 0.083$ L bar mol$^{-1}$ K$^{-1}$

$$\pi = \frac{w_B RT}{M_B V} = \frac{3.4 \times 0.083 \times 293}{60 \times 0.2} = 6.89 \text{ bar}$$

(ii) Osmotic pressure of cane sugar

$$\pi = \frac{W_B RT}{M_B V} = \frac{1.6 \times 0.083 \times 293}{342 \times 0.2} = 0.57 \text{ bar}$$

$\pi = 6.89 + 0.57 = 7.46$ bar

(ii) (b)

(iii) (c) : Osmotic pressure is a colligative property.

(iv) (a)

**13.** (i) (c) : In pressure cooker, water boils above 100°C. When the lid of cooker is opened, pressure is lowered so that boiling point decreases and water boils again.

(ii) (a): $M_B = \dfrac{K_b \times 1000 \times W_B}{\Delta T_b \times W_A}$

$K_b = 2.53$ K kg mol$^{-1}$, $W_B = 3.24$ g,
$\Delta T_b = 0.81$ K, $W_A = 40$ g

$$M_B = \frac{2.53 \times 1000 \times 3.24}{0.81 \times 40} = 253$$

Let molecular formula of sulphur = $S_x$
$x \times 32 = 253$ or $x = 7.91 \approx 8$

(iii) (a)

(iv) (a)

**OR**

(c) : Elevation in boiling point of two isotonic solutions is the same and elevation in boiling point depends upon the concentration of solute not on the boiling point.