Class 2 worksheet 1 Maths

1)

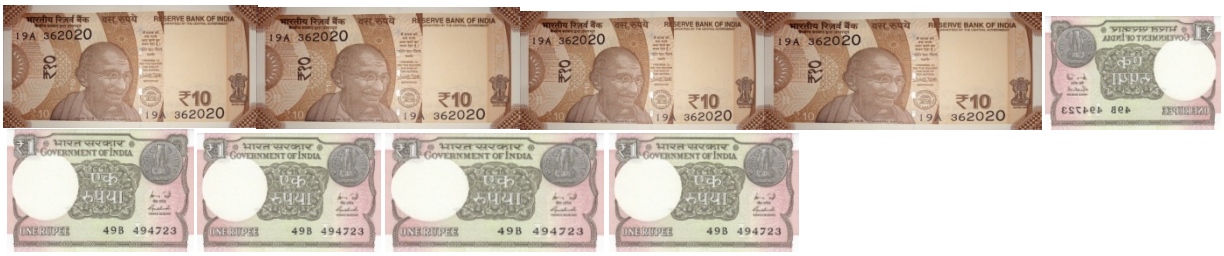

Tell the amount of notes:

a) 35 b)25 c)55 d)45

2)

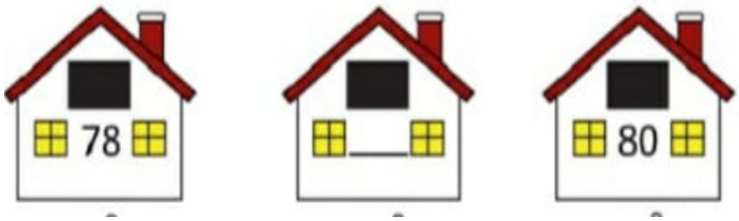

The Houses of Jashneet, Ramandeep and Parneet are on the same street in sequence order. If the house number of Jashneet is 78 then what will be the house number of Ramandeep?

a)79 b)69 c)89 d)59

Jashneet Ramandeep Parneet

3)

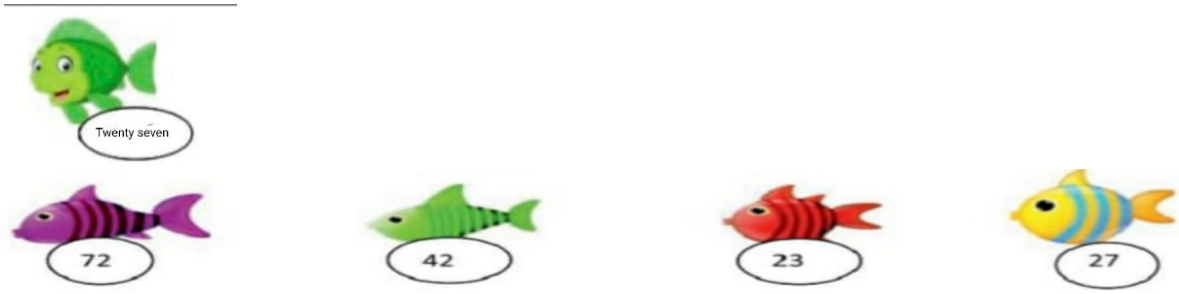

Find the partner of this Fish?

a) b) c) d)

4)

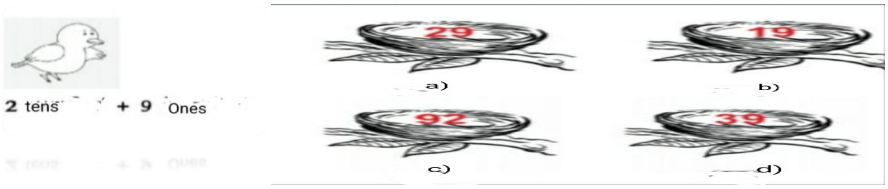

Choose the correct nest of the bird:

(5). Which is the smallest number among the following

Tens	Ones
4	3

a)

Tens	Ones
1	3

b

Tens	Ones
3	1

c

Tens	Ones
3	4

d

(6.) Gurleen has started counting on interval of 5, what is not coming in between?

a. 25 b. 27 c. 35 d. 40

(7). 60 +9 makes

a. fifty nine b. sixty nine c. thirty nine d. ninety nine

(8). 53=----------tens----------ones

a. 5,5 b.3,3 c. 3,5 d. 5,3

(9.)

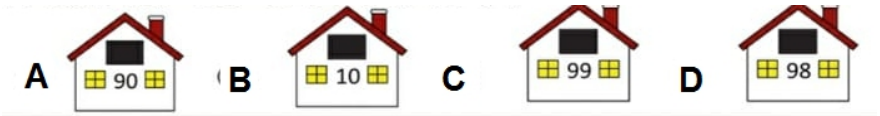

Which house number has the greatest two digit number?

(10). Harjot has scored 27 runs and Tanisha has scored 17 runs. Who is the winner of the match?

Harjot
Tanisha
27
17

a. Tanisha b. Harjot c. Both d. none

(11).

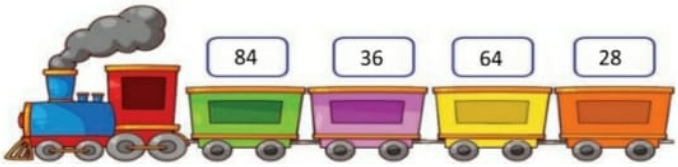

Write the following in ascending order

a. 84, 36, 28, 64 **b. 64, 28, 84, 36**

c. 28, 36, 64, 84 **d. 84, 64, 36, 28**

(12). What comes before and after 60?

a. 61, 62 **b. 59, 61** **c. 61, 59** **d. 58, 59**

(13)

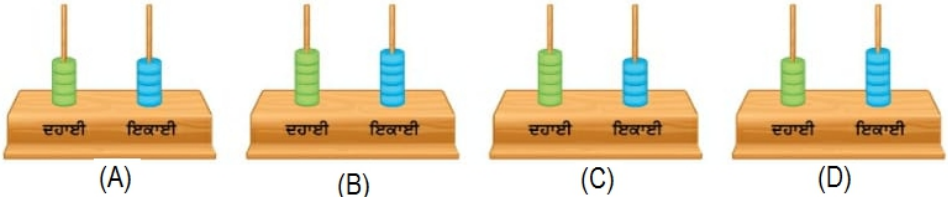

Suneha's house no is 54 .Show the house number on abacus.

(1) A **(2) B** **(3) C** **(4) D**

(14) Find like me 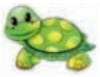 **2 Tens + 8 ones**

(A) 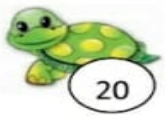

(B) 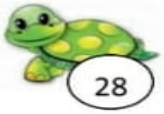

(C) 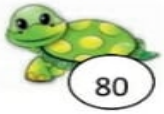

(D) 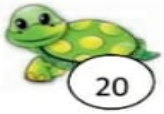

(15) Which is the smallest two digit number made from 4 and 8 (repeating one digit only)

(A) 48 **(B) 84** **(C) 44** **(D) 88**

(16) If one clap means 10 and one tweak means 1then 4 claps and 4 tweaks means?

(A) 33 **(B) 44** **(C) 43** **(D) 34**

(17) There are 33 students in class 2nd . 12 are girls and 21 are boys.which statement is true?

a) **The number of girls is equal to the number of boys.**
b) **The number of boys is more then the number of girls .**
c) **The number of boys is less then the number of girls.**
d) **None of these.**

(18) Write 76 in expanded form.

(A) 60+7 (B) 70+7 (C) 60+6 (D) 70+6

(19) 50+9=?

(A) 55 (B) 95 (C) 59 (D) 99

(20)

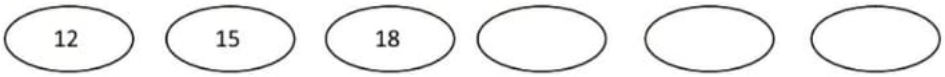

Which numbers will have place in the empty boxes?

(A) 19, 22, 25 (B) 21, 24, 27 (C) 24, 27, 21 (D) 20, 23, 26

Worksheet - 2

Subject - Mathematics **Chapter - 1,2**

1.

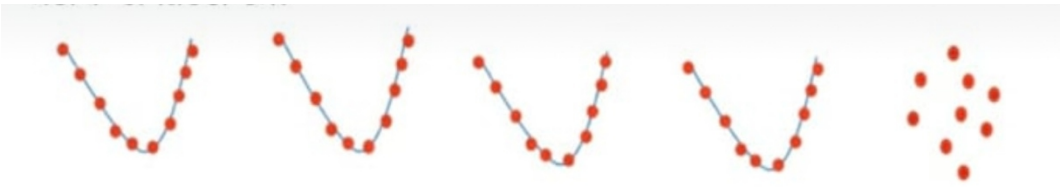

Count the

beads. **(a) 39** **(b) 49** **(c) 59** **(d)29**

2.

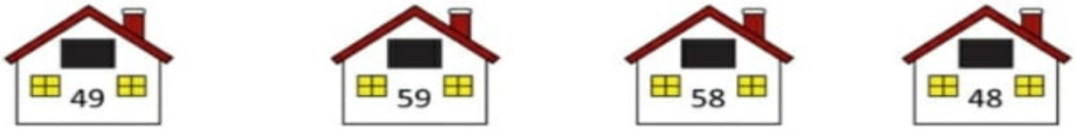

What is Rohit's house number ?

Ramesh **Rohit** **Avneet** **Bunty**

(a) forty-nine **(b) fifty-nine**

(c) fifty-eight **(d) forty-eight**

3.

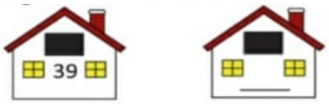

What is the house number of next house ?

(a) 38 **(b) 30** **(c) 40** **(d) 50**

4.

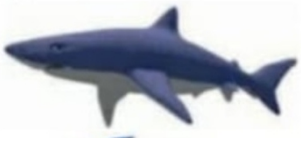

A hungry whale found four fishes. It wants to eat the fish with largest number. Which fish does it eat?

(a) 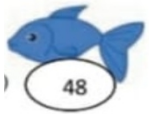

(b) 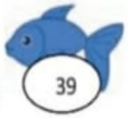

(c) 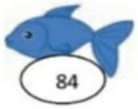

(d) 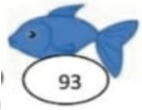

5. I am coming between 29 and 39 , you need 4 ones and 3 tens to write me. Find me ?

(a) 38 (b) 43 (c) 40 (d) 34

(6)

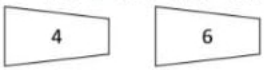

How many two digit number can be made from given cards ?

(a) 3 (b) 6 (c) 4 (d) 2

(7) Nareash,Sukhdev,babluand Banty have as many numbers of marbles according to the given table.You have to set the numbers in desending order?

Naresh	57
Sukhdev	38
Bablu	46
Banty	29

A 29, 38, 46, 57
B 57, 46, 38, 29
C 29, 46, 38, 57
D 57, 29, 38, 46

(8) Using digit 5 and 6 make greatest number in two digit ?

(a) 56 (b) 66 (c) 65 (d) 55

(9)What is the place value of 3 in digit 37 ?

(a) 3 Tens (b) 3 Ones (c) 7 Ones (d) 7 Tens

(10) Write the extended form of 68 ?

(a) 60+8 (b) 80+6 (c) 60+6 (d) 80+8

(11) make two digit number 70+3= ?

(a) 77 (b) 33 (c) 73 (d) 37

(12) If one ★ means ones and one ● means Tens ,then what is the meaning of ★★★★ and ●●●●●

(a) 40 (b) 54 (c) 44 (d) 65

(13) Rahul has 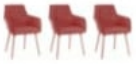 three chairs in his house .There are 8 guests in his house. How many more chaires are needed?

(a) 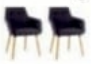 (b) 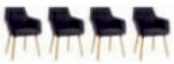 (c) 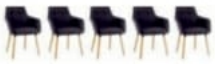 (d) 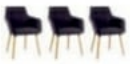

(14) 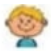 Starting from 30 and steping by 10—10 in 3 steps he will reached at?

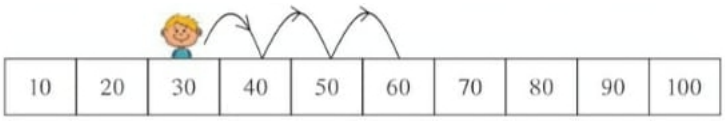

(a) 30 (b) 70 (c) 60 (d) 90

15.There were thirty six pigeons in the garden. How many pigeons would left if twenty six of them flew away ?

a) 26 b)8 c)4 d)10

16.

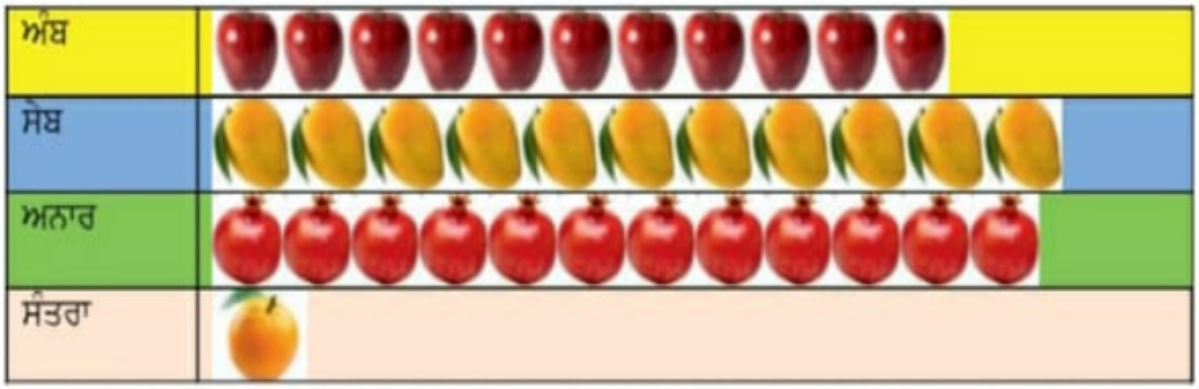

Amarjeet singh has the following fruits :

How many more pomegranates than

apples ?

a) 6 b)4 c)1 d)5

17.

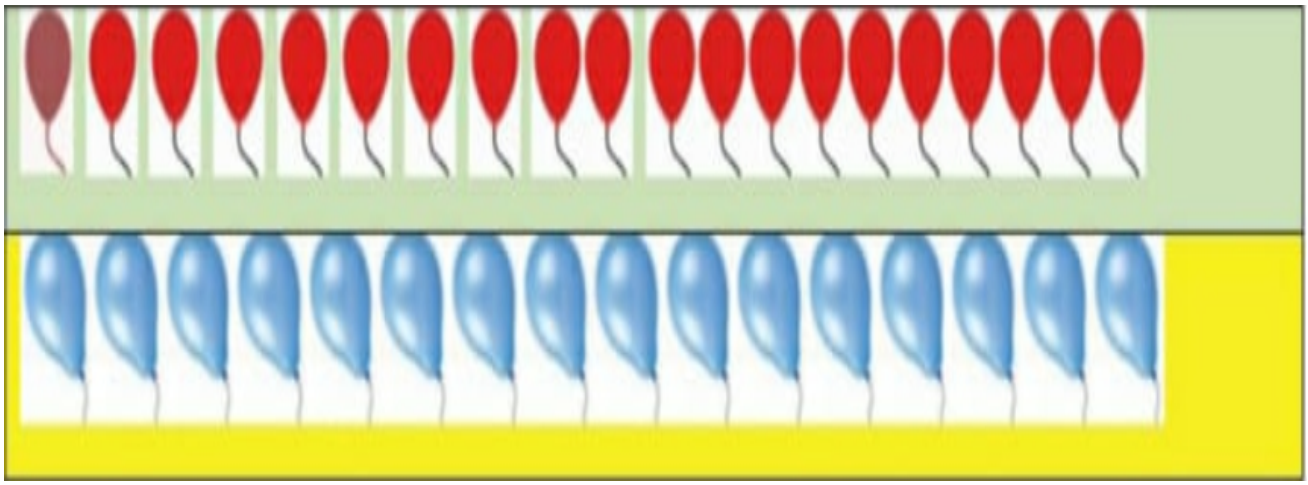

A balloon seller has 36 red and blue balloons out of which 20 red coloured balloons are sold , Now tell me how many blue balloons are left ?

a) 20 b)16 c)30 d)40

18.

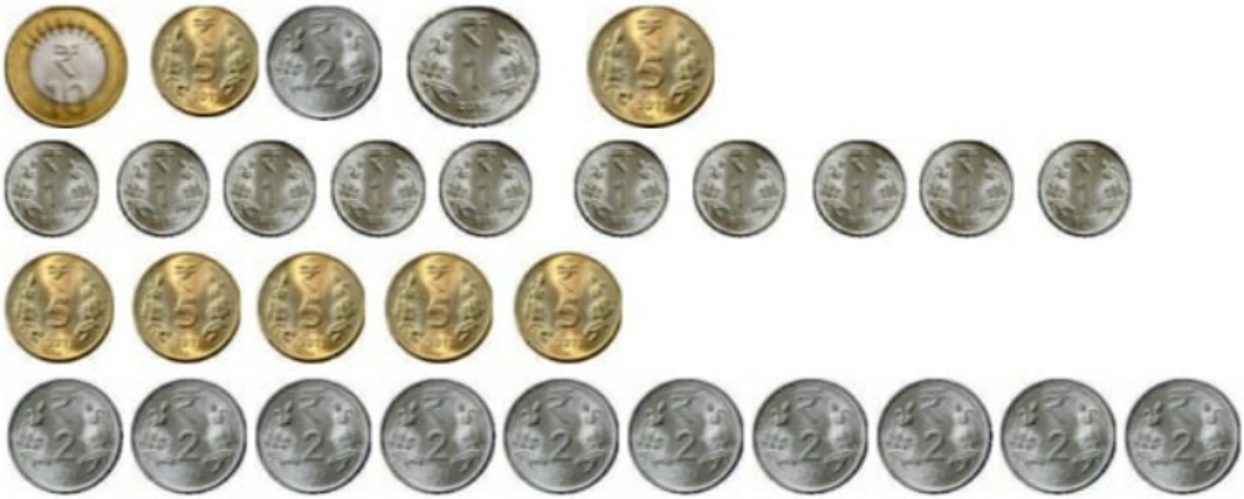

Which of the following coins is a equal to rupees thirty ?

19.How many groups of 10-10 together makes the number 80 ?

a) 7 b)5 c)8 d)4

20. 50 guavas fell from a guava tree in the storm .Twenty-five guavas from the guava tree remained attached.How many guavas there were on a guava tree before the storm ?

a) 35 b)25 c)75 d)40

Subject – Maths Worksheet – 3 Chapter – 1 to 3

Each question has four answers. Tick (√) on the correct answer.

1.

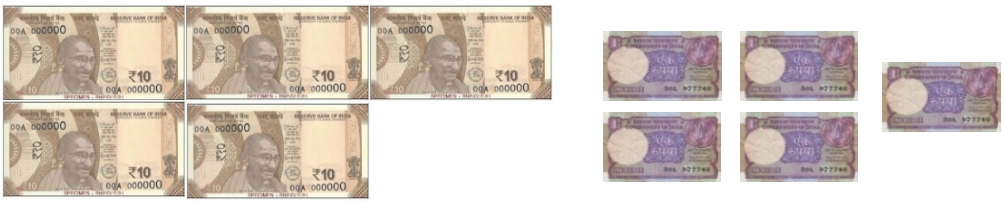

Tell amount of the currency notes shown below.

a) 35 b) 25 c) 55 d) 45

2. **60 and 9 makes……**

a) Thirty nine b) Twenty nine c) Fifty nine d) Sixty nine

3. **57 = …….Tens……Ones**

a) 5 , 3 b) 3 , 5 c) 5 , 7 d) 3 , 3

4. **What is the place value of 9 in number 29.**

a) 9 Tens b) 9 Ones c) 2 Ones d) 2 Tens

5. **Find the next number in the series given below.**

40	45	50	

a) 51 b) 52 c) 49 d) 55

6.

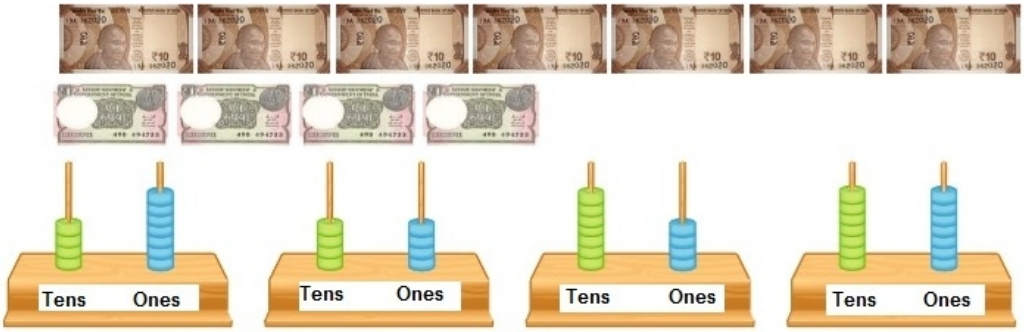

Choose the abacus showing the number equal to amount of currency notes.

a) **b)** **c)** **d)**

7.

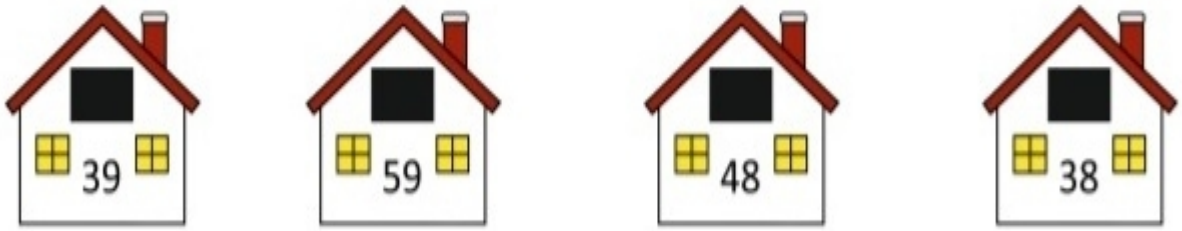

Which is the number of Gurpreet's house?

Gurinder **Harjit** **Gurpreet** **Harinder**

a) **Fifty nine** b) **Thirty nine** c) **Forty eight** d) **Thirty eight**

8.

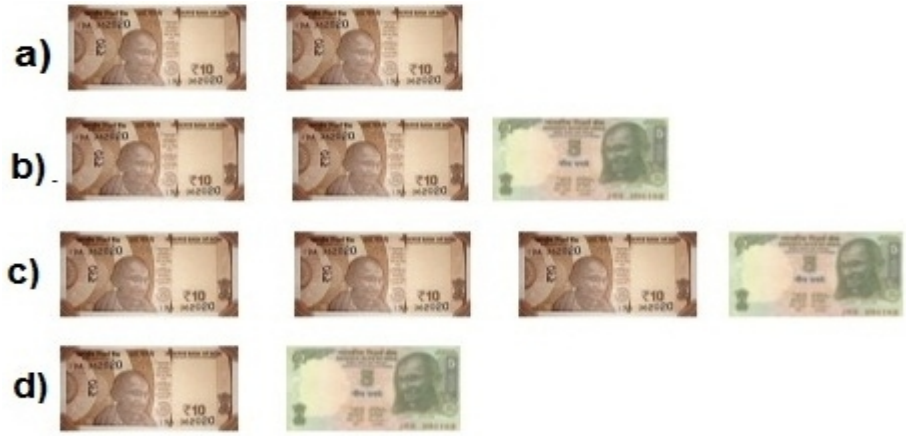

Jasveer's uncle gave her two 10 rupees note and she had rupees 35. Tell how much money she already had?

9. **Tick the correct statement.**

a) **20+5 is greater than 35** b) **35 is greater than 20+5**

c) **35 and 20+5 are equal** d) **None of these**

10. There was 40 students in a class. Among of them 27 students participated in the race. How many students did not participate in the race?

a) 27 b) 23 c) 13 d) 40

11. Which is the another method to write 5+5+5+5

a) 4×5 b) 5+5+5+5 c) 5+4 d) 5×5×5×5

12.

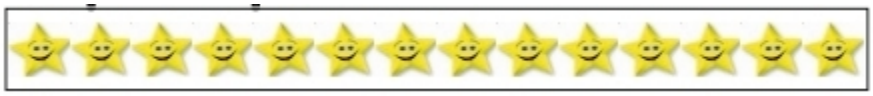

How many groups of 2-2 will be formed by stars?

a) 4 b) 2 c) 3 d) 7

13. Choose the correct picture for 1×4

a) 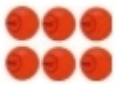 **b)** 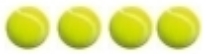 **c)** 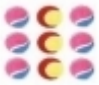 **d)** 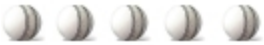

14.

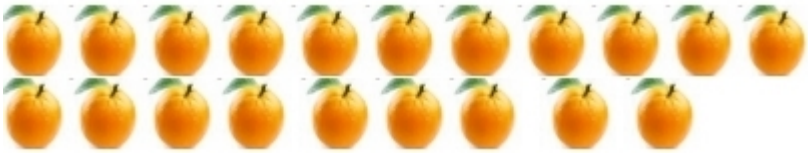

How many groups of 5-5 will be formed?

a) 5 b) 8 c) 4 d) 3

15. Which is the another method to write 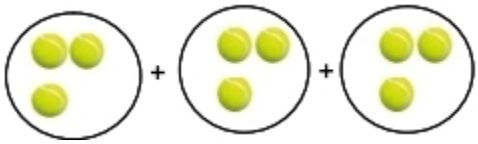

a) 3 b) 3×3 c) 3+3+3+3 d) 3-3-3

16.

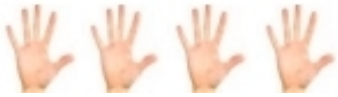

How can we write the fingers of hands in another method as shown in the picture below?

a) 4+4+4 b) 5+5+5 c) 4×5 d) 1+1+1+1

17.

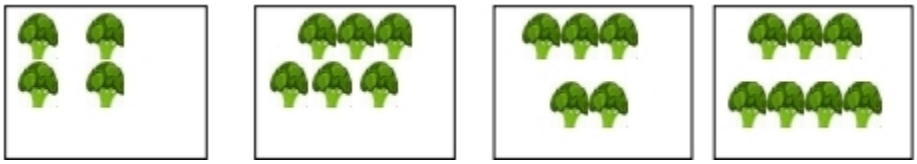

Which picture is showing the group of 7 ?

a) b) c) d)

18.

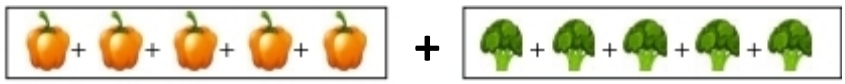

Write the correct answer as shown below.

a) 5×5 b) 5+5 c) 5×7 d) 5×3

19.

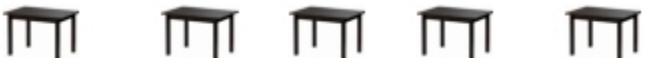

Which is the correct answer to count the legs of tables?

a) 3+3+3+3 b) 4+4+4+4 c) 3+3+3 d) 5×4

20. 6 groups of 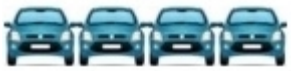 **cars = ?**

a) 6×4 b) 4+6 c) 4-6 d) 4+4

Subject – Math **Chapter – 4** **Class 2nd**

Each question has given for options. Tick the right option.

1. The number of Rahul's car is seventy two which car is belongs to Rahul from given below.

(a) 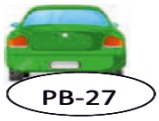

(b) 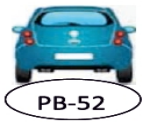

(c) 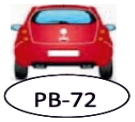

(d) 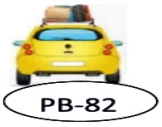

2. Find my companion 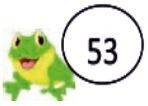

(a) 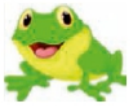 **(b)** 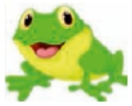 **(c)** 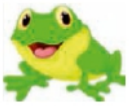 **(d)** 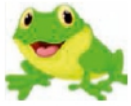

3 tens + 5 ones **2 tens + 5 ones** **5 tens + 2 ones** **5 tens + 3 ones**

3.

icecream	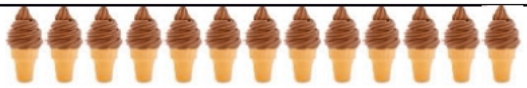
caps	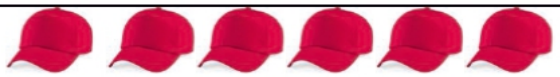
laddu	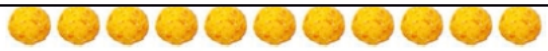
Milk bottle	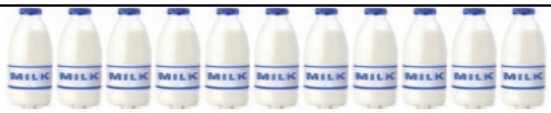

Which thing is more in number in given picture?

(a) 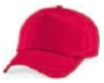 **(b)** 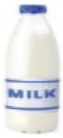 **(c)** 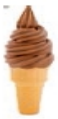 **(d)** 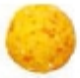

4 I am in between 49 and 59. To write me you need 5 tens and 4 ones. Tell who am i?

(a) 50 **(b) 52** **(c) 54** **(d) 56**

5. In summer vacation Aman planted 23 flower and 32 fruits plants. Which statement is correct from given below?

(a) Flowers and fruits plants are equal in number.

(b) Number of flower plants are less than the number of fruit plants.

(c) Number of flower plants are correct.

(d) All above statements are correct.

6. Here are the list of batsman who made maximum runs in cricket world cup 2019.

Player's Name	Runs
Virat Kohli	87
Rohit Sharma	92
M.S. Dhoni	56
Shikhar Dhawan	78
Rahul	39

Look at the list and arrange the runs in ascending order.

(a) 92,39,56,78,87 (b) 92,87,78,56,39 (c) 39,56,78,87,92 (d) 87,92,78,39,56

7. Which abacus is show the greater number?

(a)

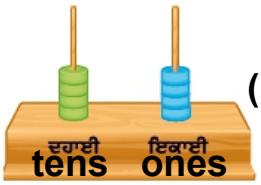

(b)

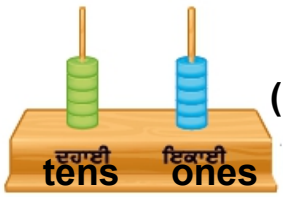

(c)

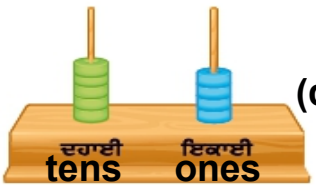

(d)

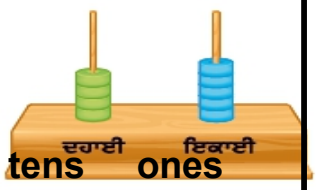

8. In 2nd class there are 12 girls and 12 boys. Which statement is correct from given below?

(a) Number of boys and girls are equal

(b) Number of girls and more than the number of boys.

(c) Number of girls are less than the number of boys.

(d) None of above statements.

9.

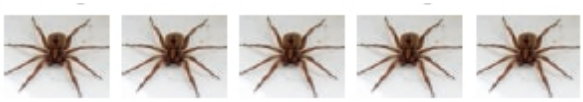

If a spider has eight legs then which is the correct answer for the total number of the legs of spiders given in picture below?

(a) 8x8x8x8x8 (b) 8+8+8+8 (c) 5+5+5+5+5 (d) 5x8

10.

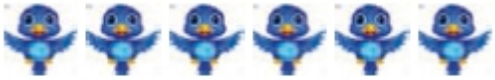

Birds given in the picture have_____ wings.

(a) 12 (b) 10 (c) 24 (d) 16

11.

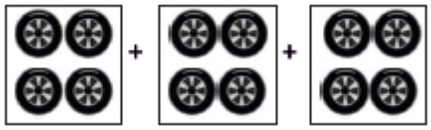

See and Write

(a) 3 times 6 (b) 4 times 6 (c) 3 times 4 (d) 4 times 4

12.

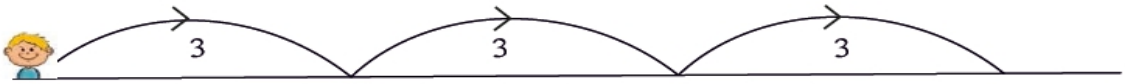

Harpal started to jump from 5 to 3 on which number did she reach to at her 3rd jump?

(a) 12 (b) 14 (c) 16 (d) 13

13.

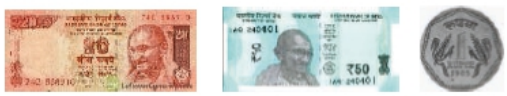

Tell right value of notes and coins given below.

(a) 71Rs (b) 10 Rs (c) 15 Rs (d) 25 Rs

14.

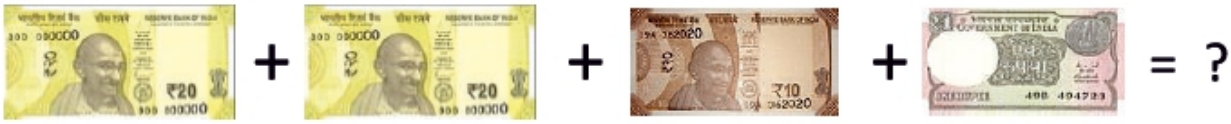

What is total value of notes given below.

(a) 51 (b) 55 (c) 60 (d) 41

15.

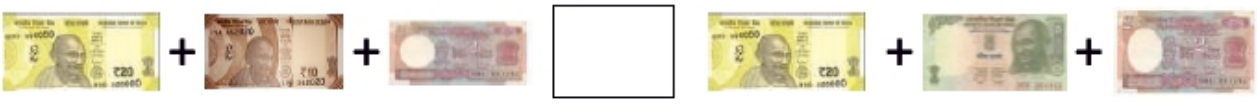

(a) = (b) < (c) > (d) None of these

16.

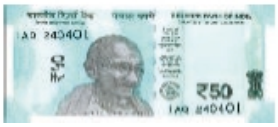

How many 5 Rs coins we get in change of given note?

(a) 6 (b) 4

(c) 10 (d) 7

17. How many twenty rupees notes are there in hundred rupees?

(a) 4 (b) 2 (c) 5 (d) 1

18. 8 ten rupees notes = ☐ rupees.

(a) 10 (b) 80 (c) 18 (d) 8

19.

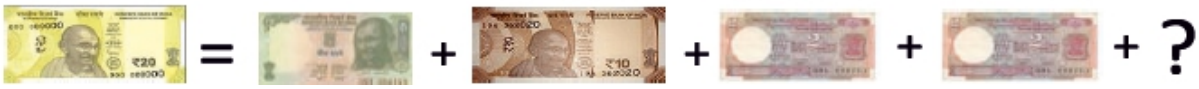

(a) 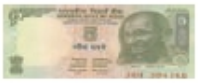 **(b)** 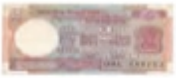 **(c)** 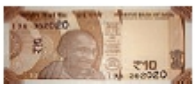 **(d)** 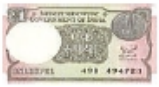

20.

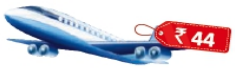

Choose the currency notes equal to the amount of toy aeroplane.

(a) 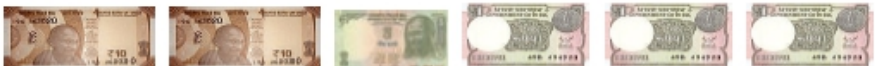

(b) 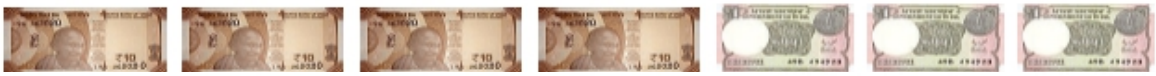

(c) 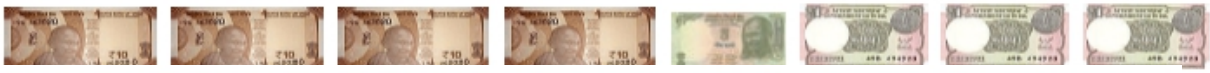

(d) 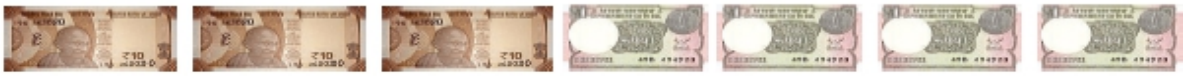

Class-2 **Worksheet-5** **Subject –Maths**

1.

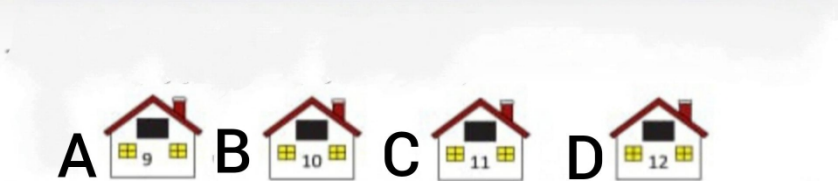

Which house number is the smallest two digit number?

2. 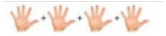 **4 times 5=**

(A)4×1 (B) 5 (C) 4×5 (D) 4

3. Which statement is correct for 3×9?

(a) There were 3 birds sitting on the tree, 3 flew away.

(b)Sukhdev distributed 9 biscuits equally to his 3 friends.

(c) 9 children were playing in the field, 3more children came.

(d)Avneet eats three cashews everyday, how many cashews will he eat in 9 days.

4.

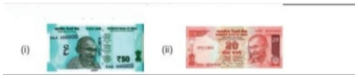

Which note is worth more?

(a) the price of (i) is higher.

(b) the price of (ii) is higher.

(c) the value of (i) and (ii) is equal.

(d) none.

5.if you have one note of Rs. 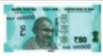 **and Rs .** 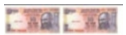 **then tell how much money you have?**

(A)60. (B) 70 (C)80. (D)90

6. Choose the correct answer for 20 rupee notes instead of 100 rupee note.

A 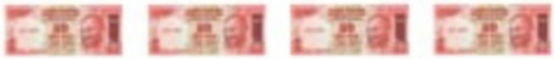

B 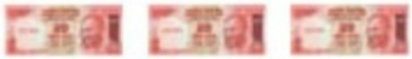

C 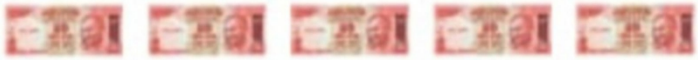

D 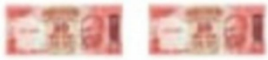

7.

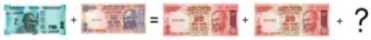

Choose the correct answer to equal Surjeet and Manjit's bucks.

Surjit. Manjit

(A) 10Rs. (B)20Rs. (C)50Rs. (D)5Rs.

8.

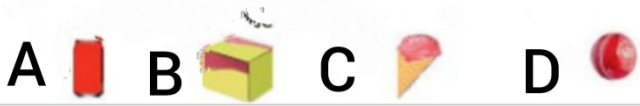

Which is an example of a cone in the pictures below?

---

9. How many diagonal lines are there in the diagram .

(A) 1 (B) 2 (C)3 (D)4

---

10. This hanger has……. horizontal lines?

(A) 4 (B) 3 (C)1 (D) 2

---

11. Which of the following does not have a straight line?

A 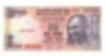 B 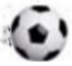 C 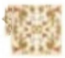 D 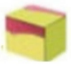

---

12. Holding a thread from both sides and pulling it tightly gives the thread the form of……..
(A) circle (B) straight (C) square (D) none

---

13. 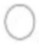 **has…… lines and ….. corners**
(A)One,two (B) one,one (C) zero, zero (D) two,two

---

14. In which diagram are three triangles formed ?

A 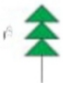 B 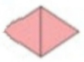 C 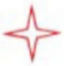 D 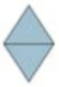

---

15. How many corners of 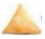
(A)two (B) four (C)three (D) none

---

16. 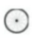 **What is your bicycle wheel like?**
(A)Triangle(B) rectangle(C) square (D)circle

---

17 The electric pole in the street is example of which line?
(A)Horizontal line(B) vertical lines (C)slanting line (D)curved line

18. There are girls named Lakshmi, Siya,Priya and Sonam in second class. Their weights are 22 kg.,27 kg.,35 kg.and 29 kg. respectively.

(1) show the weight of all in front their names.

Name.	Weight
Lakshmi.	. ……
Priya.	... . ……
Sonam.	... ……
Siya.	……..

19. Write the name of the highest and lowest weight baby as above.

20.

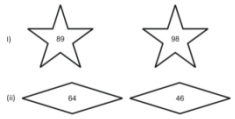

Fill the small numbers with blue and large number with red.

Class-2 **Worksheet-6** **Subject –Maths**

1.

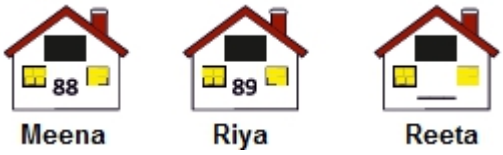

House of Meena, Riya and Reeta are serial Wise in same street. If Meena's house no. is 88 then what will be house no. of Reeta?

A. 87 B. 80
C. 88 D. 90

_____

2. **What number would be between 75 and 77?**
   A. 73 B. 74 C. 76 D. 78

_____

3. **Ram reach on number 3 in first jump and number 6 on second jump. On which number will he reach in third jump?**
   A. 3 B. 12 C. 9 D. 6

_____

4. **What exactly is the house** 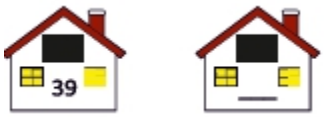

number after?
A. 38 B. 30 C. 40 D.50

_____

5.

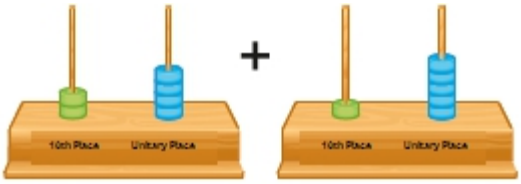

Choose the number of pearls in both counts?

A. 40 B. 24 C. 15 D. 39

6. Rani is to make a garland of 20 pearls. She has 14 pearls. How many more pearls does she need for the garland?

A. 20 B. 14 C. 34 D. 6

7.

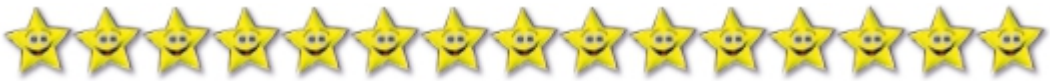

How many groups of stars can be made with 3 stars in each group?

A. 4 B. 2 C. 3 D. 5

8.

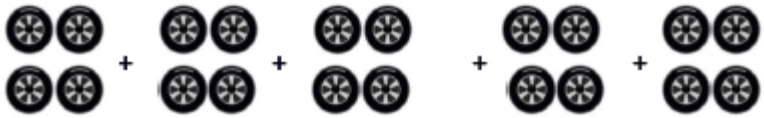

Count and tell:

A. 5 times 4 B. 4 times 5 C. 3 times 4 D. 4 times 4

9.

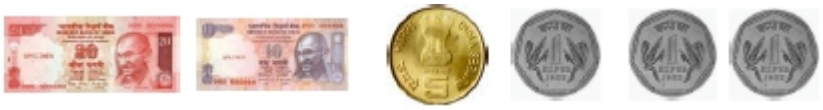

How much is the money. Count and tick the right answer:

A. 16 B. 25 C. 40 D. 38

10. 50 rupees =

A. 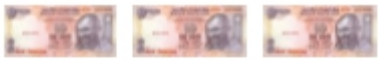

B. 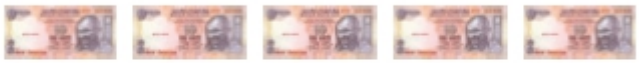

C. 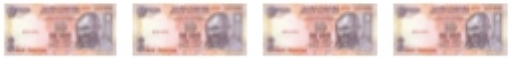

D. 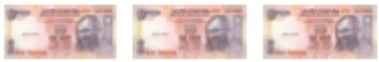

_____

_____

_____

11.Which shape is 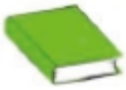 **this?**

A. Cone B. Cuboid C. Cube D. Cylinder

_____

_____

12.What is name of this 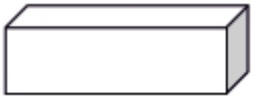 **figure?**

A. Cone B. Cuboid C. Cube D. Cylinder

_____

_____

13.

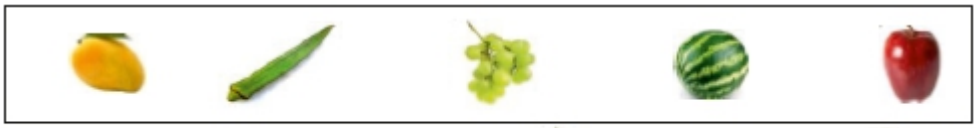

Select odd one out:

A. 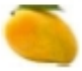 B. 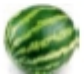 C. 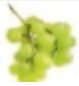 D. 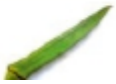

_____

_____

14.

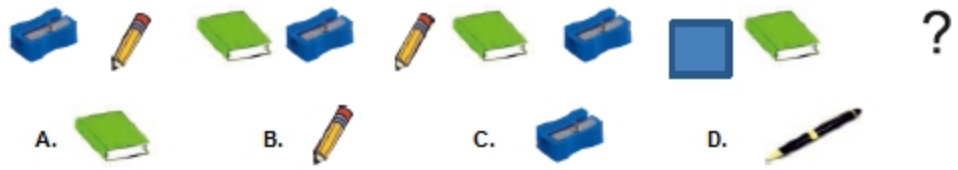

Select the appropriate item instead of '?'

_____

15.

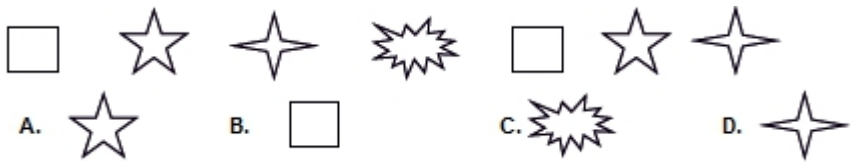

Which shape is required to move the pattern forward?

_____

16.

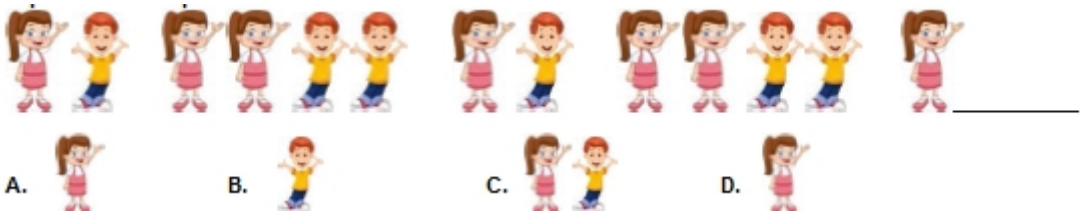

Complete the Sample:

_____

17.

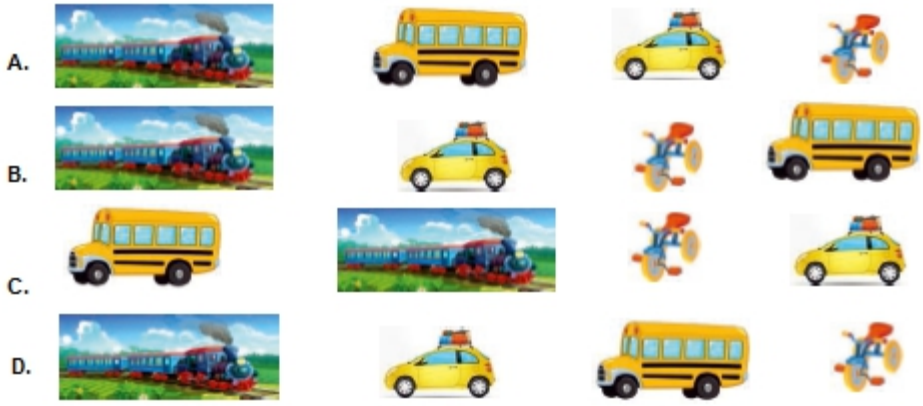

Give the correct order from larger to shorter:

_____

18.Which of the following is lightest?

A. 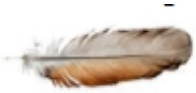 B. 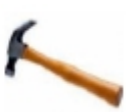 C. 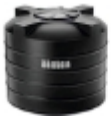 D. 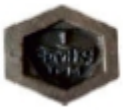

_____

19.Geeta's ribbon is as long as 20 match sticks and Reeta's ribbon is as long as 16 match sticks. Whose ribbon is longer and how much?

A. Geeta's, 9 match sticks **B. Reeta's, 4 match sticks**

C. Geeta's, 4 match sticks **D. Reeta's, 9 match Sticks**

_____

20.(i) Weight of 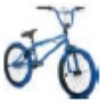 **is _____ than** 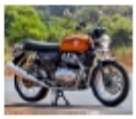

weight of

A. Heavy **B. Light** **C. Same as before** **D. None of the above**

(ii) There are 10 oranges in a basket. We took out 4 oranges. The weight of Basket____

A. Light **B. Heavy** **C. Same as before** **D. None of the above**

SUBJECT MATHS **CHAPTER -1 TO 8**

WORKSHEET – 7

1.

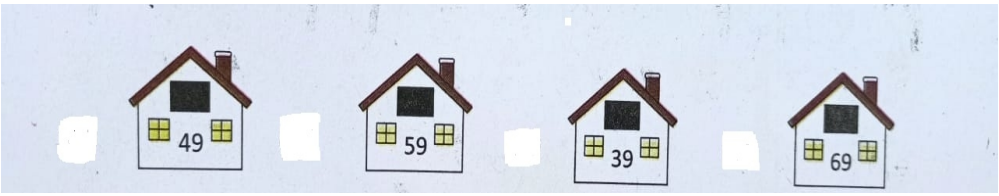

Harish'shouse number is forty nine. Tell me which is his house ?

a) **b)** **c)** **d)**

2 .

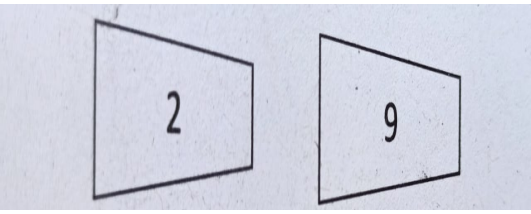

How many numbers will be formed with the given cards ?

a) 3 **b) 1** **c) 4** **d) 2**

3.How many ones and tens in number eighty nine ? Write the number in digits .

Tens	ones

in digits -----

a) 8 Tens and 9 Ones
b) 7 Tens and 9 ones
c) 9 Tens and 9 Ones
d) 5 Tens and 9 ones

4. There are 62 bananas on a banana 's plant . The monkey ate 30 of them, how many bananas are left on the plant ?

a) 22 **b) 32** **c) 19** **d) 92**

5.

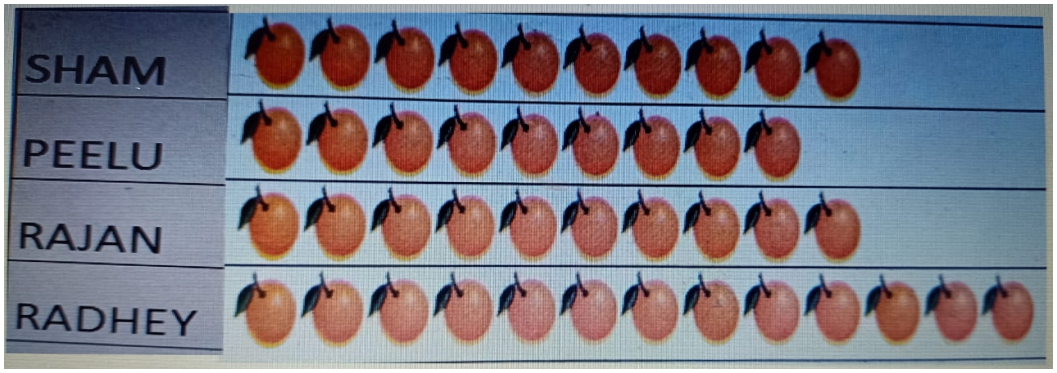

The figure below shows the oranges eaten by different children : -

How many oranges did the children eat ?

a) 40 b) 42 c) 35 d) 45

6. 5+5+5+5+5+5+5 = 7x _____

a) 6 b) 7 c) 4 d) 5

7.

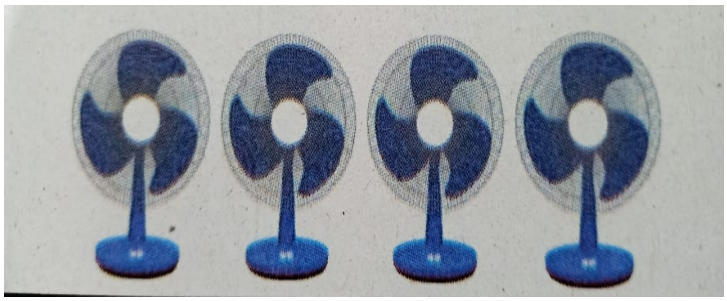

3 blades of fan but 4 times = 4x_____

a) 6 b) 2 c) 4 d) 3

8.

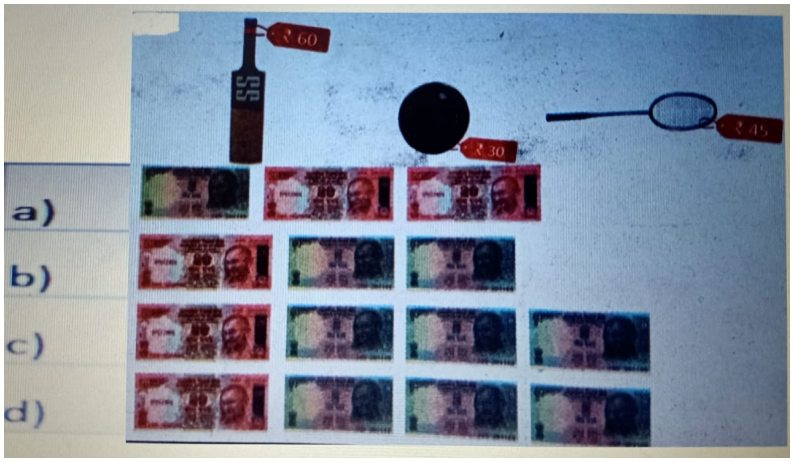

Which notes will Ranjit Singh use to buy the ball from the following toys ?

9.

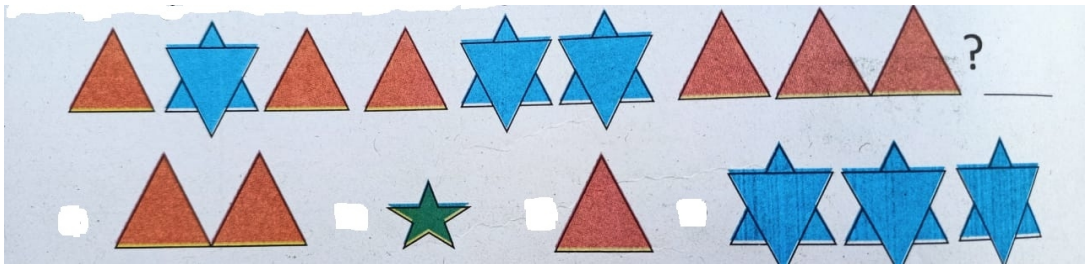

Look the pattern carefully and move on :--------

a) **b)** **c)** **d)**

10.

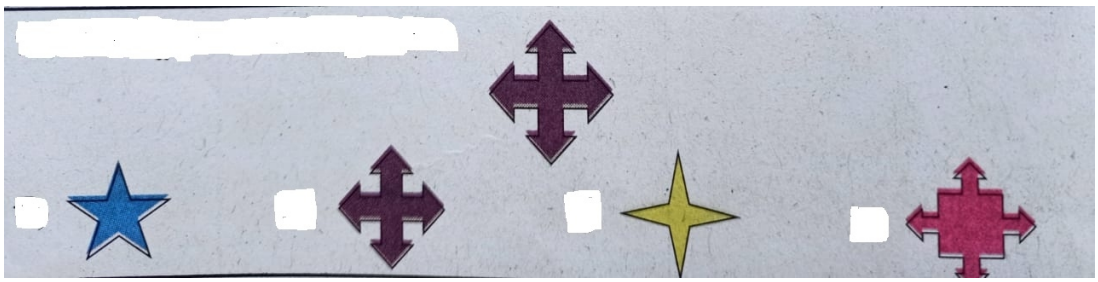

Find the given shape :

a) **b)** **c)** **d)**

11.

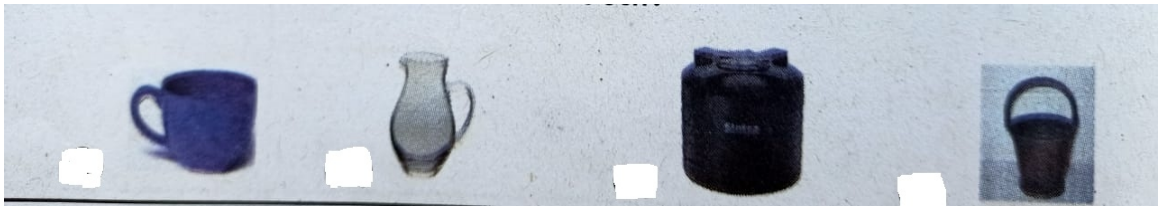

Which pot will have highest amount of water ?

a) **b)** **c)** **d)**

12. How to measure the length of 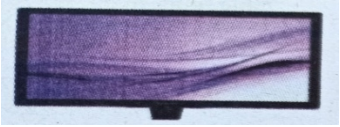 will easy ?

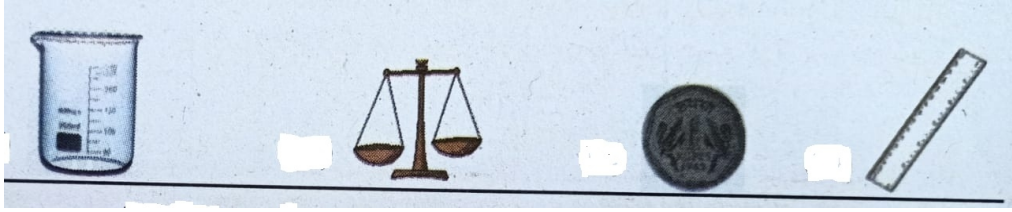

a) b) c) d)

13. What time is it when you get ready and come to school ?

a) night b) evening c) afternoon d) morning

14.

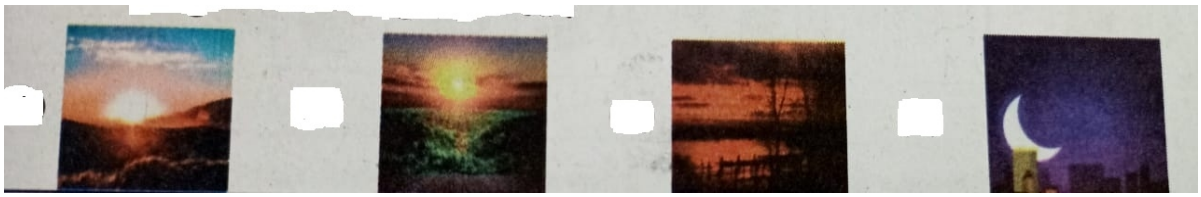

When grandmother tell you story ?

a) b) c) d)

15. 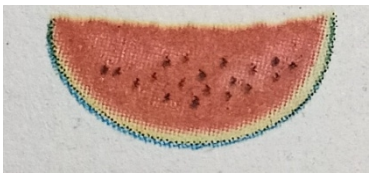 Look at the picture and tell me in which season you eat this fruit ?

a) summer b) autumn c) winter d) spring

16. How long does a tree grow ?

a) in hours b) days c) years d) minutes

17. In which month school has summer vacation ?

a) December b) April c) February d) june

18. 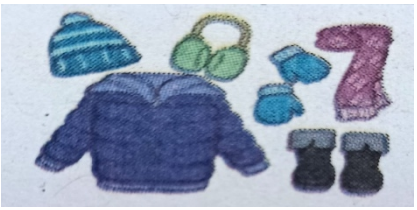 **Look at the picture and tell us during which month we use these clothes ?**

a) June b) July c) August d) January

19. 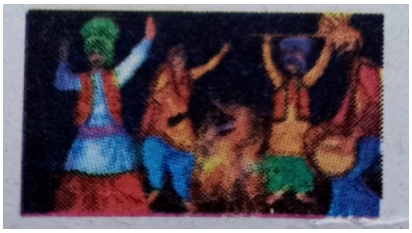 **In which month the festival of Lohri come ?**

a) June b) February c) January d) April

20.

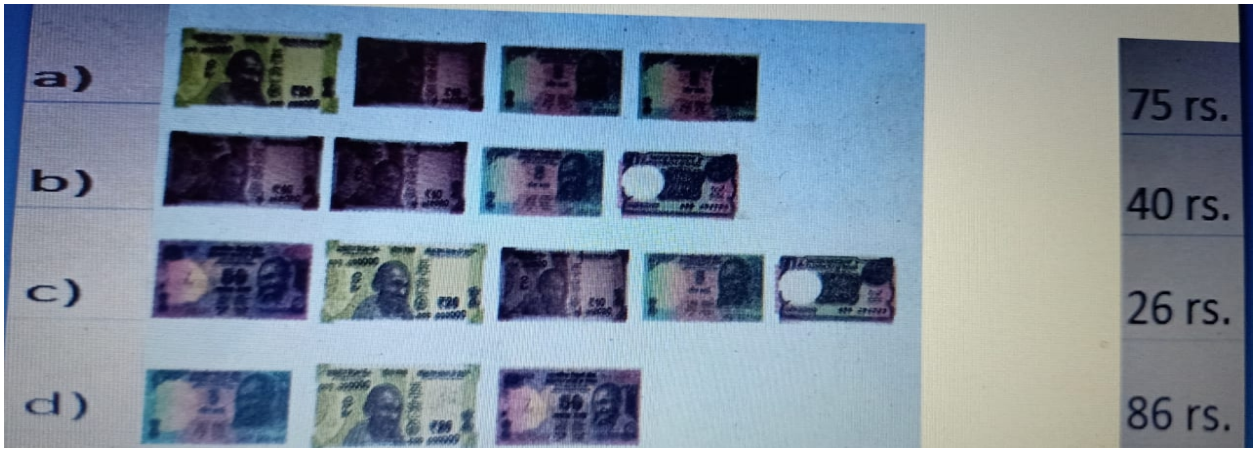

match :-

Subject – Math **Class 2nd** **Chapter – 8**

Each questions has four options. Tick the right answer.

1. Number of more leaves are _____.

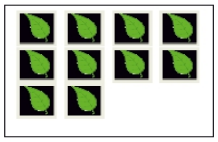

(a)

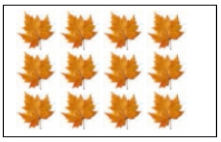

(b)

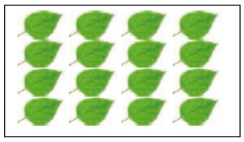

(c)

2. I am in between 35 and 45. To write me you need 3 tens and 7 ones. Tell me who am i?

(a) 30 (b) 32 (c) 37 (d) 35

3. There were 30 students in a class. Among them 20 students take part in race. How many students we there take part in race?

(a) 20 (b) 30 (c) 10 (d) 40

4. Tarleen,Manmeet and supreet have balls as given in table. How many balls do Tarleen has more than Manveet?

Name	Balls
Tarleen	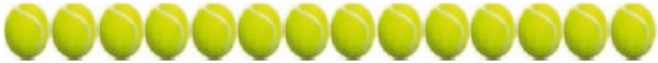
Manveet	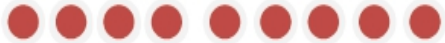
Surpreet	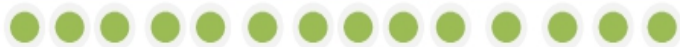

(a)38 (b) 5 (c) 3 (d) 4

5. 4 x 8 =_____

(a)8 – 4 8 ÷ 4 (c) 8+8+8+8 (d) 8 + 4

6.

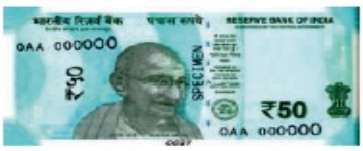

Tell which pair of coins is equal to given notes.

(a) 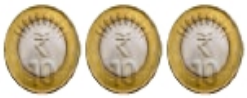

(b) 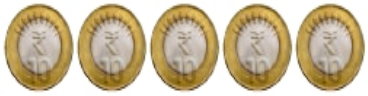

(c) 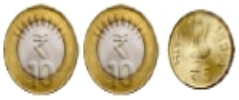

(d) 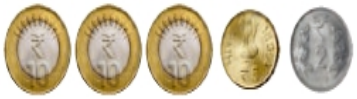

7. Put tick the against greatest currency from given below.

(a) 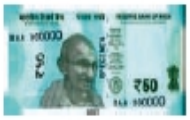

(b) 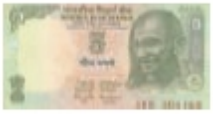

(c) 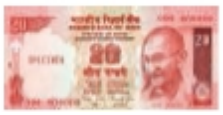

(d 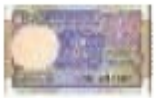

8. Which line represents the diagonal line from given below?

(a) 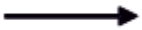

(b) 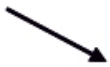

(c) 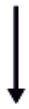

(d) 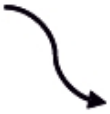

9.

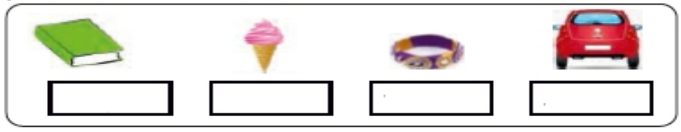

Here are the price of things given below.With the help of three prices fill in the blanks given below.

25 Rs 10 Rs 20 Rs 65 Rs

(a) 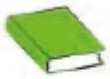 + 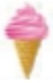 = ... Rs

(b) 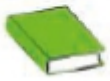 + 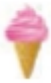 + 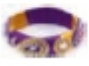 = ...

Rs

10.

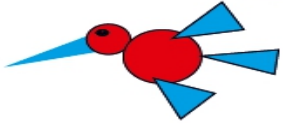

Beak, wings and tail of a sparrow represents which type of shape?

(a)circle (b) Square (c) Triangle (d) Rectangle

11.

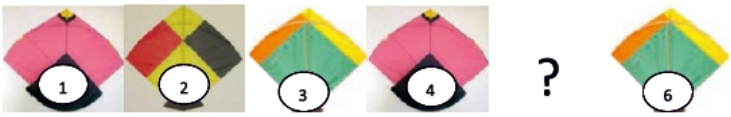

Which number of kites at ___?___ from given below.

(a) 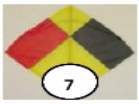

(b) 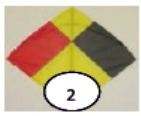

(c) 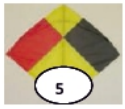

(d) 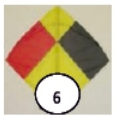

12. Which is used from given below to know whether the things are heavy and ligh

(a) 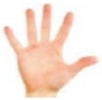

(b) 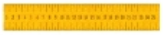

(c) 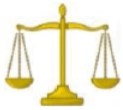

(d) 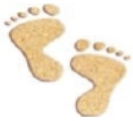

13. Length of a table is 15 hand spans length of a blackboard is 20 hand spans. Which has short length?

(a) blackboard (b) Table (c) Both are equal in length (d) None of these

14.

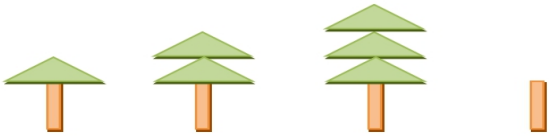

Complete the pattern:-

(a) 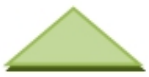

(b) 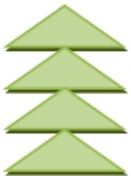

(c) 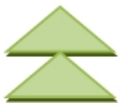

(d) 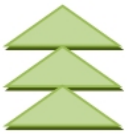

15. According to calendar which day is falls on 23 September?

(a) Wednesday (b) Monday (c) Saturday (d) Friday

SUN	MON	TUE	WED	THU	FRI	SAT
1	2	3	4	5	6	7
8	9	10	11	12	13	14
15	16	17	18	19	20	21
22	23	24	25	26	27	28
29	30					

16.

Day	Present Student
Mon	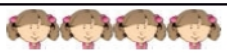
Tue	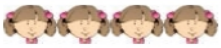
Wed	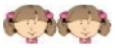
Thu	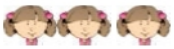
Fri	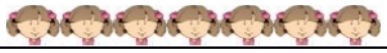
Sat	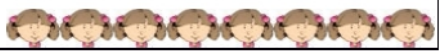

(i) On which day less students are present?
(a)Monday (b) Tuesday (c) Friday (d) Wednesday

(ii) On which days equal number of students are present in the class?
(a)Monday, Tuesday (b) Tuesday, Saturday
(b)Thursday, Wednesday (d) Thursday Saturday

17.

Bags	Number of Mangoes
1	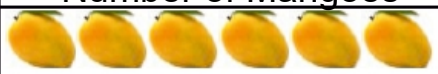
2	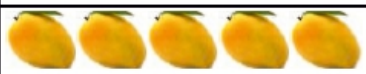
3	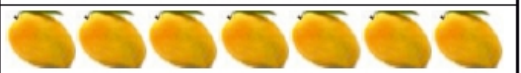
4	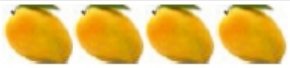
5	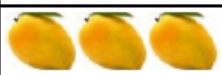

(i) How many total mangoes are there in bag no 2 and 5?
(a) 5 (b) 8 (c) 3 (d) 10

(ii) Which bag has least mangoes from all bags?
(a) 1 (b) 4 (c) 5 (d) 2

18.

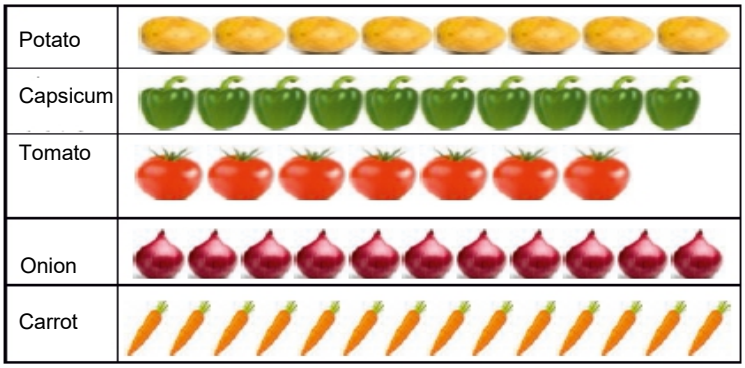

A Shopkeeper has vegetables as given below.

Which vegetables is least in numbers?

(a) Carrots (b) Tomato (c) Potato (d) Capsicum

19. Which clock represents your school going time (summer) from given below?

(a) 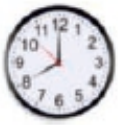 (b) 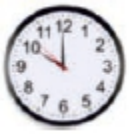 (c) 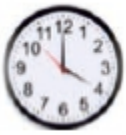 (d) 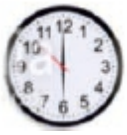

20.Which Vegetable is more in number from above chart?

(a) Carrots (b) Onion (C) Capsicum (d) Potato

Class 2nd worksheet-9

Each question has 4 options. Tick the correct option.

1)

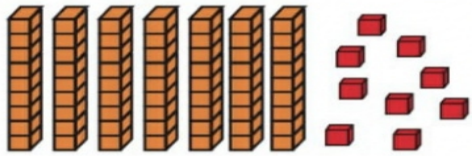

How much it is ?

1)69 2)79 3)59 4)89

2)Answer the questions according to the table given below .

Days of weeks	Temperature(in degree)
Monday	33
Tuesday	38
Wednesday	41
Thursday	24

a)Tell the highest temperature in the week ?

1) 33 2)41 3)24 4)38

b)What is the temperature on first day of the week ?

1)33 2)77 3)30 4)38

3)

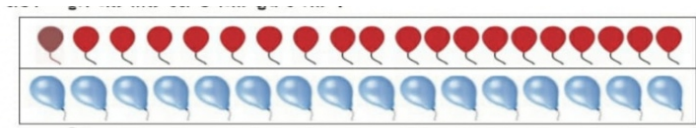

A balloon seller has 36 balloons of red and blue colors , Out of which 20 red balloons has been sold .How many blue balloons he had ?

1)17 2)23 3)16 4)40

4)

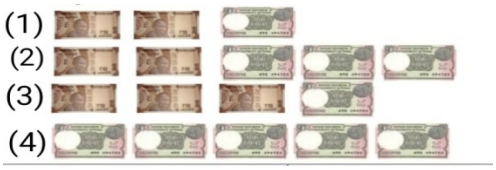

Gashmi'sMami gave her two notes of 10-10 and she has 51 rupees total now. Tell how much rupees she hadbefore ?

5)

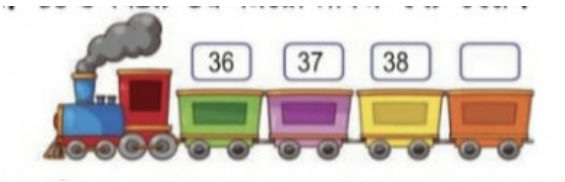

What will be the number in the box after 38?

1)37 2)36 3)38 4)39

6)

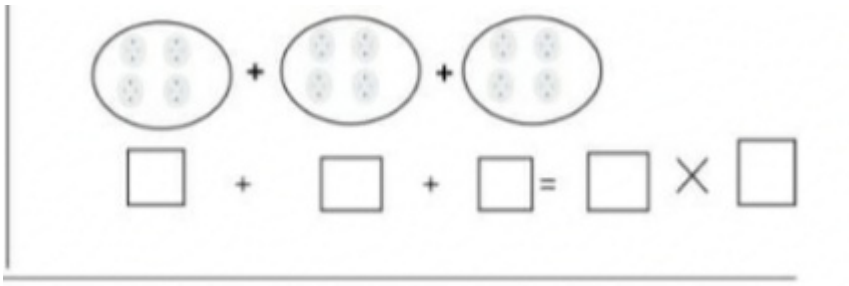

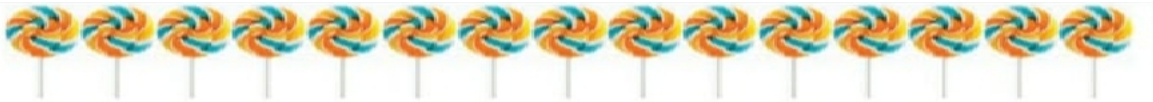

Write the multiple addition into multiplication .

7.

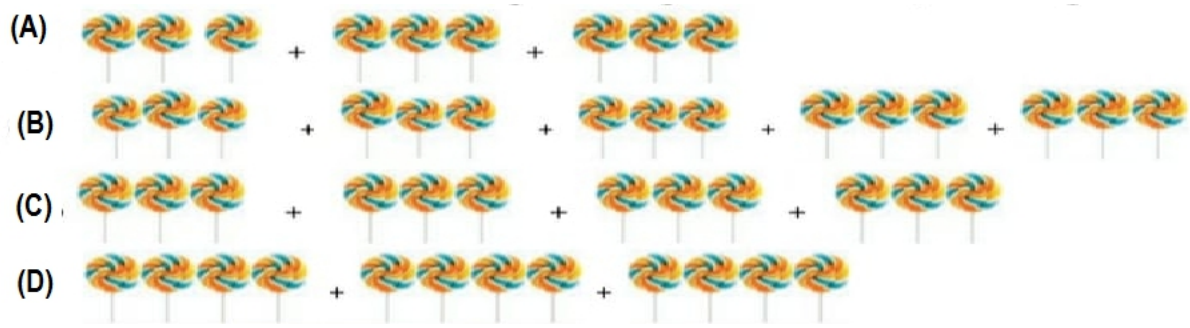

Rasleen has 15 lollipops. It has been divided into groups of 3. Which is correct group?

8. Gurinder has Rs 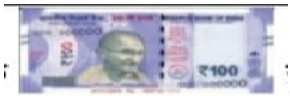 . He has bought following things:

Thing	Cost (in Rs)
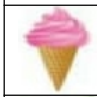	10
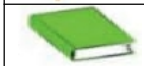	55
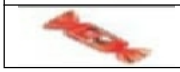	05

How much money left with him after buying these things?

9.

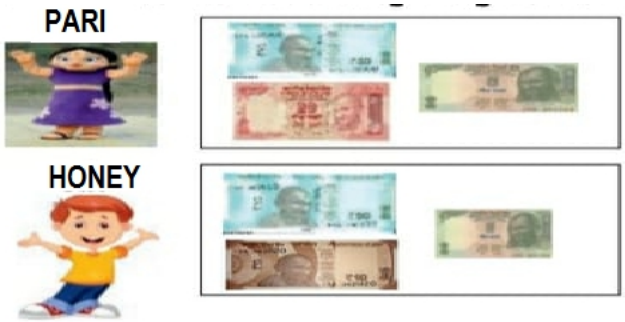

Pari and Honey has money mentioned below:

Who has more money?

a. Pari b. Honey c. both has equal money d. no one

10.

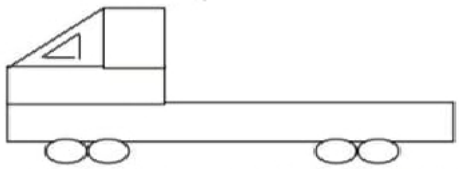

Which shape has come four times?

a. circle b. triangle c. square d. rectangle

11.

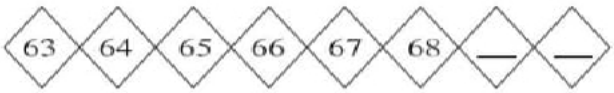

Complete the following pattern

a. 69, 70? b. 68. 67 c. 68, 69 d. 66, 67

12. Which is the heaviest thing from following pictures?

(A) 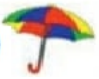 (B) 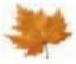 (C) 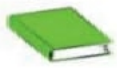 (D) 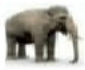

13. What can be used to measure the weight of watermelon?

(A) 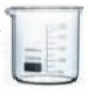 (B) 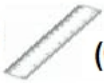 (C) 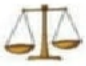 (D) 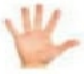

14. An electric pole in a street is an example of which line?

a. Horizontal line b. Vertical line c. Diagonal line d. Curved line

15. Select the appropriate alphabet below to complete the series:

W	M	W	M	W	M	?	M

(a) E (b) M (c) N (d) W

16. Raman is bigger than Ajit, but smaller than Muni, who is the biggest ?

(1) Muni (2) Raman (3) Ajit (4) None

17.

First Month	Second Month	Third Month	Forth Month	Fifth month	Sixth Month	Seventh Month	Eighth Month	Ninth Month	Tenth Month	Eleventh Month	Twelfth month
January	February	March	April	May	June	July	August	September	October	November	December
31	28	31	30	31	30	31	31	30	31	30	31

There are -------- months in a year.

(a) 31 (b) 365 (c) 7 (d) 12

18. Which statement is incorrect :--

(a) The calendar tells us about the days. (b) The calendar tells us about the weeks.

(c) The calendar tells us about the months. (d) The calendar tells us about the way.

19. your mom uses rolling board (chakla) what is its shape ?

(a) 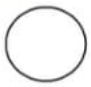 (b) 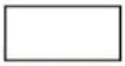 (c) 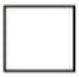 (d) 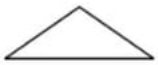

20.

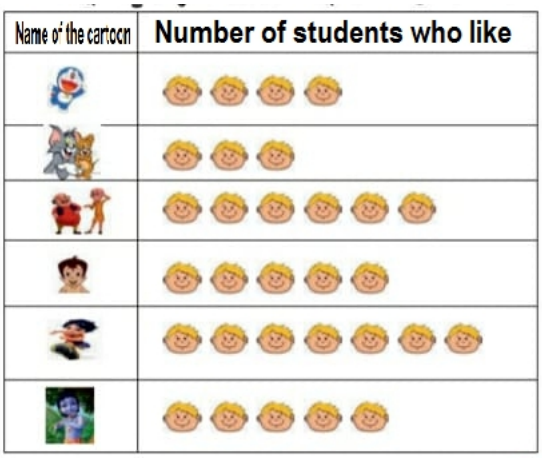

Read the picture graph and answer the following questions.

which two cartoons liked by the equal students

(a) 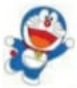 and 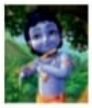

(b) 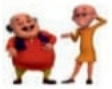 and 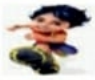

(c) 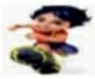 and 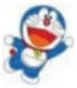

(d) 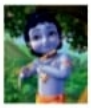 and 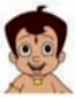

Class 2nd **Worksheet -10** **Chapter – 1 to 9**

1.

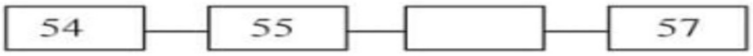

See picture and give answer of the following:

(a) 50 (b) 52 (c) 56 (d) 58

2.

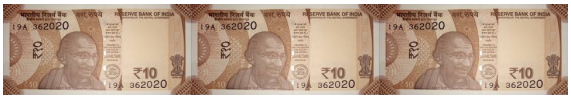

Count the total money given below.

(a) 40 (b) 30 (c) 20 (d) 50

3. **Manmeet has 3 note of rs 10 and Surpreet has 2 notes of rs 10 . How much total money they both have together ?**

(a) 40 (b) 50 (c) 30 (d) 20

4.

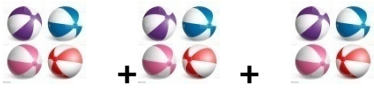

Count the number of balls.

(a) 4 +4 + 4 + 4 **(b) 3 + 3 + 3**

(c) 4 +4 + 4 **(d) 3 + 3 + 3 + 3**

5.

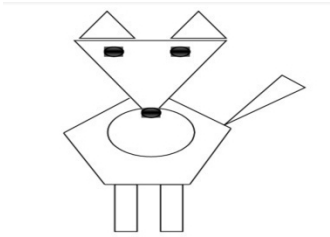

Count the number of triangles in given picture.

(a) 6 (b) 7 (c) 4 (d) 5

6. **Which utencilcotains maximum water ?**

(a) 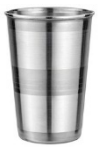 **(b)** 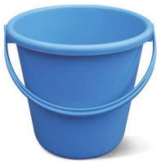 **(c)** 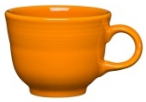 **(d)** 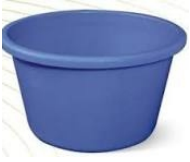

7. **See the pictograph and give answer of the following question:**

Eatable things	Number of children who like
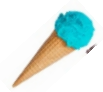	☺ ☺ ☺ ☺ ☺ ☺ ☺ ☺ ☺
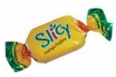	☺ ☺ ☺ ☺ ☺ ☺
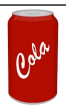	☺ ☺ ☺ ☺

What is most favoutritething ?

(a) ice-cream **(b) toffee**

(c) cold drink **(d) ice-cream and toffee**

8.

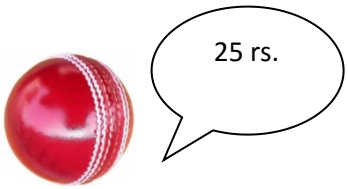

Find the value of ball:

(a) 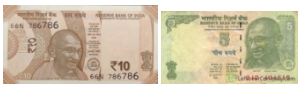 **(b)** 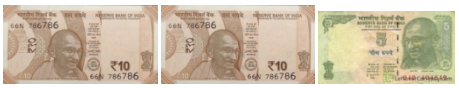

(c) 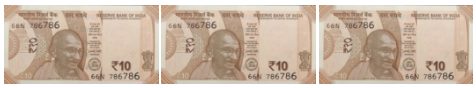 **(d)** 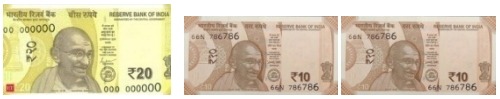

9. How many ones and how many tens are there in number forty six? Also write forty six in numbers and words.

tens	Ones

In numbers…….. in words……..

10. I have to make a garland of 45 flowers. I have 35 flowers, how many more flowers do I need to make the garland?

35	+	?	=	45

11. complete the patterns:

(a)

AB	CD		GH			MN

(b)

5	10	15			30

12. Put the right sign (√) next to the right statement and the wrong sign (×) next to the wrong statement.

(a) The greatest number of two digits is 10. ( )

(b) The smallest number formed by 2 and 5 is 52. ( )

(c) The smallest number is 75 out of 76,75,77,78. ( )

13. Fill in the blanks:

(i) 5 → 1 → 2 → .....

(ii) 89 ☐ 79 (>, <, =)

(iii) The place value of 7 out of 27 is.....

14. There are 28 stories in a story book. Raman has read 20 stories from that book. How many more stories does Raman have to read?

15.

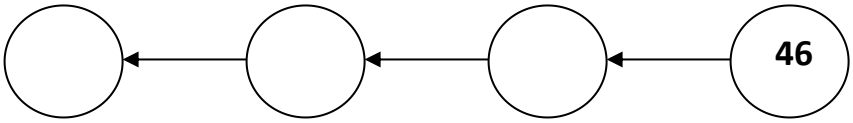

subtract 46-28 (by breaking a number)

16.

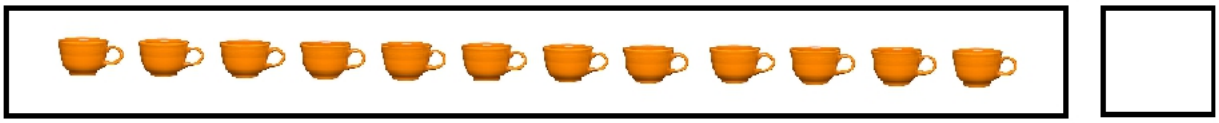

How many children will be divided into 12 cups in groups of 2-2?

17.

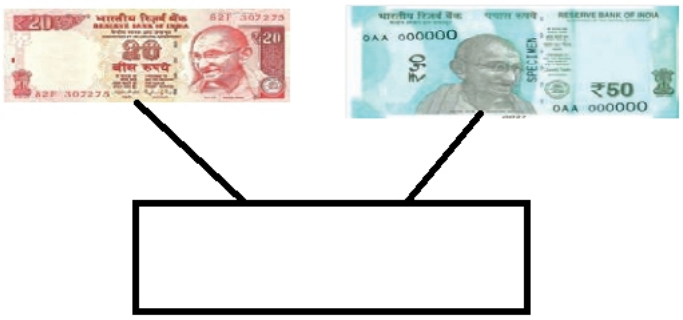

How many rupees does jyoti has in total?

18.

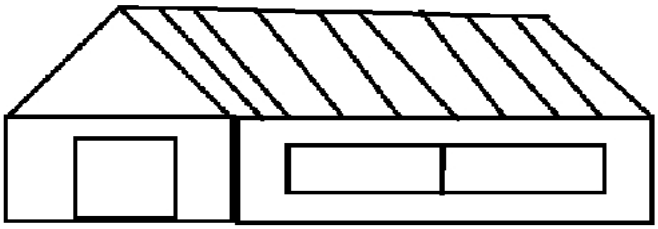

Answer the following questions by looking at the picture of house :

Q 1. State the number of vertical lines
Q 2. State the number of horizontal lines
Q 3. State the number of diagonal lines

19.

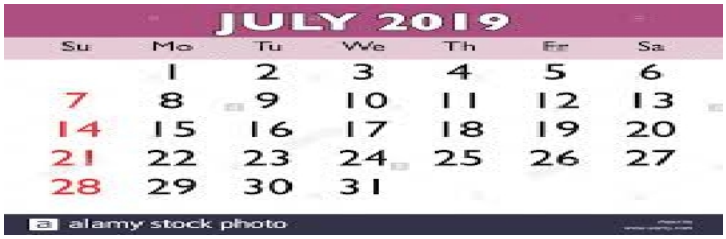

See the Calendar of 2019:-

JULY 2019

Su	Mo	Tu	We	Th	Fr	Sa
	1	2	3	4	5	6
7	8	9	10	11	12	13
14	15	16	17	18	19	20
21	22	23	24	25	26	27
28	29	30	31			

alamy stock photo

Q 1. What is the day on july 17, 2019 ?
Q 2. Write the date of the first Sunday in July month ?

20.

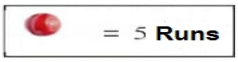

NAME OF PLAYER	RUNS MADE
Raman	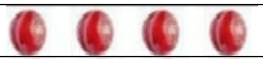
Gurpreet Singh	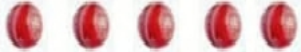
Agam	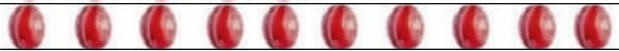
Pardeep	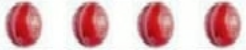
Amanpreet	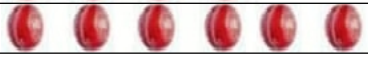

Q 1. Which player has scored the most run?

Q 2. How many runs did Agam score ?

Q 3. How many runs did all the players score together ?

Q 4. Which two player score equel runs?