Chapter – 3

Patterns

Ex 3.1

Question 1.
Find the angle of the given shapes using the equilateral triangle.

i)

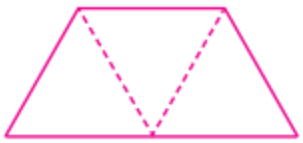

Answer:

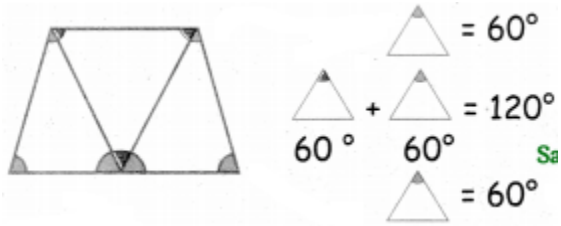

ii)

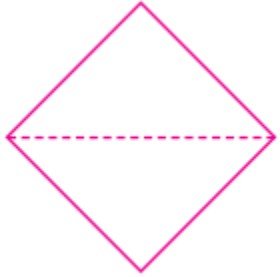

Answer:

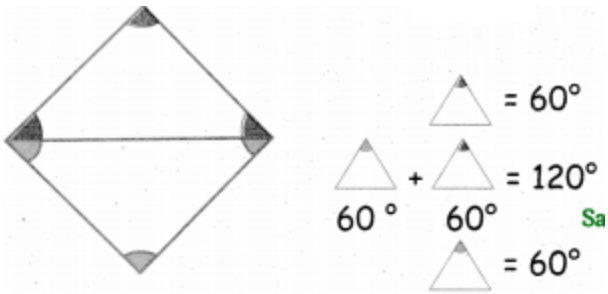

Question 2.
Find the angles of a rectangle using a circle.

Answer:

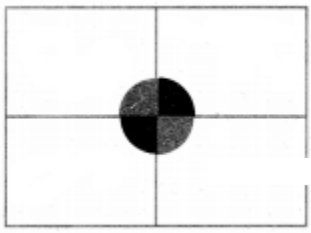

Angle of a circle is 360° ○
$= 360 \div 4 = 90$

Ex 3.2

Question 1.
Mention the time in the clock when the angle is

i) 180°

Answer:

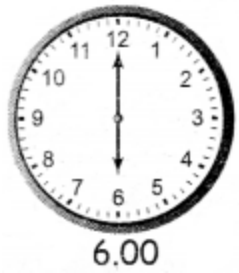

ii) 90°

Answer:

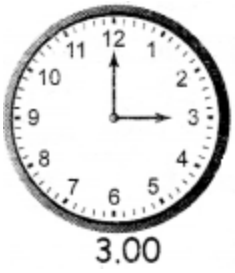

iii) 60°.

Answer:

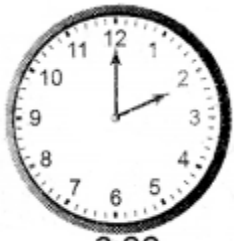

2.00

Question 2.

Find the angle made by the hands of the clock at the given time.

i)

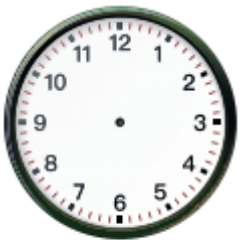

11'o Clock

_____

Answer:

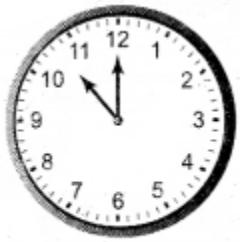

30°

ii)

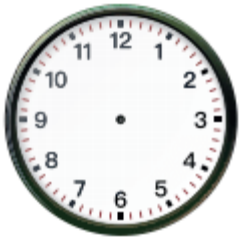

9'o Clock

_____

Answer:

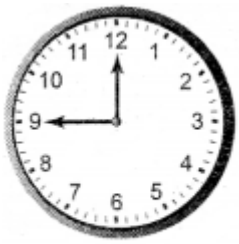

90°

iii)

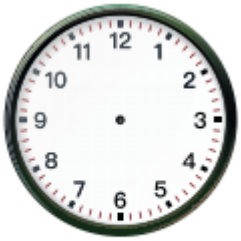

6'o Clock

Answer:

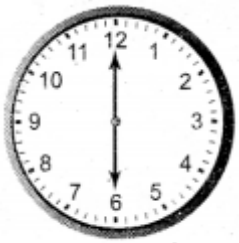

180°

iv)

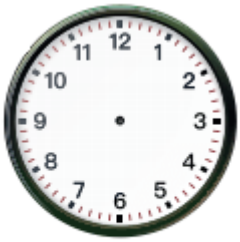

06:10

Answer:

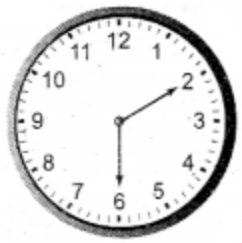

120°

v)

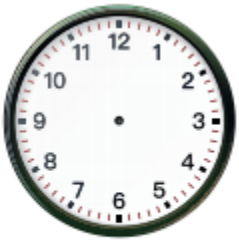

06:45

Answer:

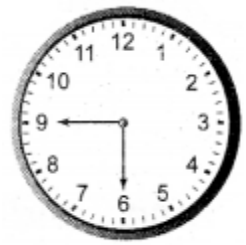

90°

vi)

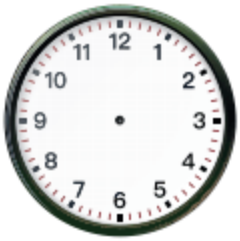

06:30

Answer:

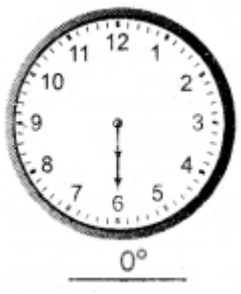

Ex 3.3

Question 1.
Write down the collection of words by ending with "ENT" AND "HT".

(i) WENT, SENT, B____ , R____ , T____

Answer:
BENT, RENT, TENT

(ii) NIGHT, LIGHT, R____, B____, M____

Answer:
RIGHT, BIGHT, MIGHT

Question 2.
Fill in the blanks

(i) C__AT, B__ AT, G__AT

Answer:
COAT, BOAT, GOAT

(ii) R __D, B__D, W__D

Answer:
REb, BEb, WED

InText Questions

Activity:1 (Text Book Page No.16)

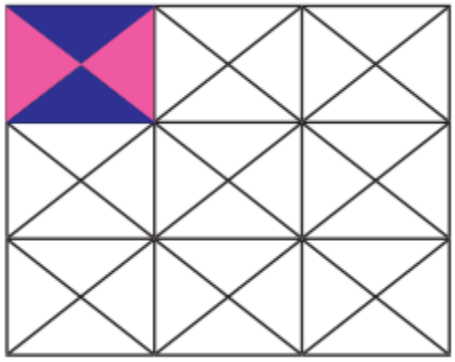

Continue the pattern as done in first to complete the tile.

Answer:

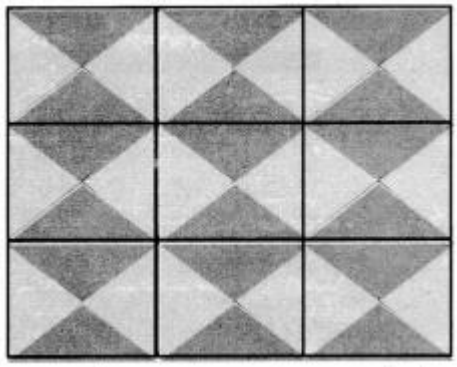

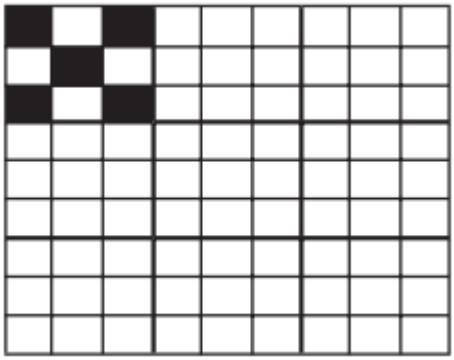

Answer:

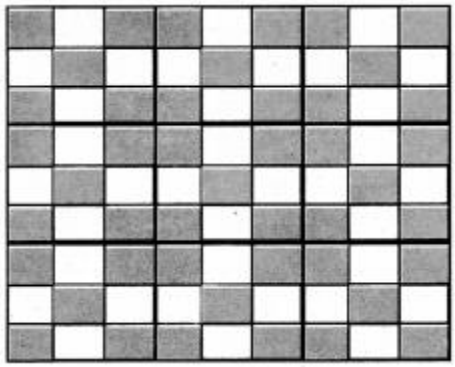

Activity:2 (Text Book Page No.16)

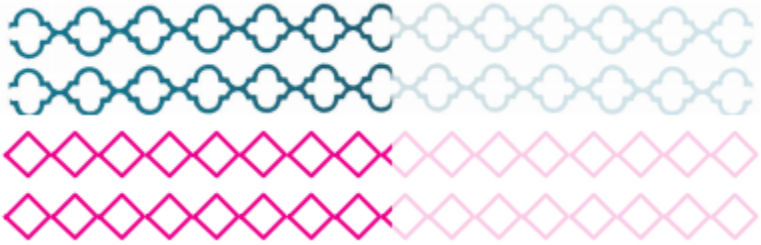

Continue the border stripe.

Answer:

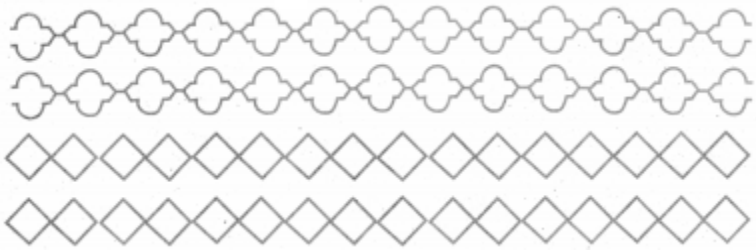

Activity:3 (Text Book Page No.16)

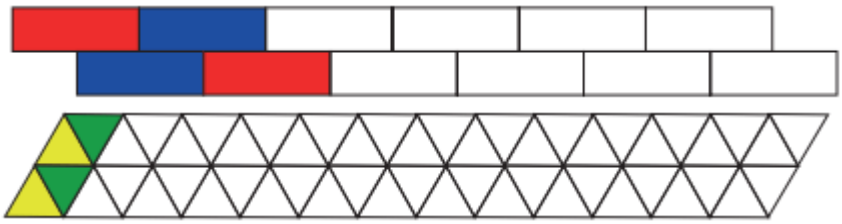

Answer:

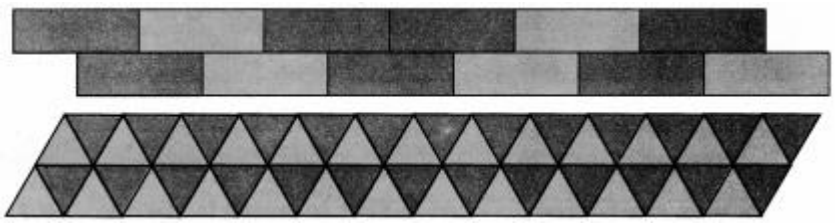

Activity:4 (Text Book Page No.22)

Arrange the given words to form a pattern
Depth, called, walked, mice, played, pulled, breadth, rice, length, width, price, voice

_____, _____, _____, _____,
_____, _____, _____, _____,
_____, _____, _____, _____,

Answer:
Depth, breadth, length, width
called, walked, played, pulled
nice, rice, price, voice