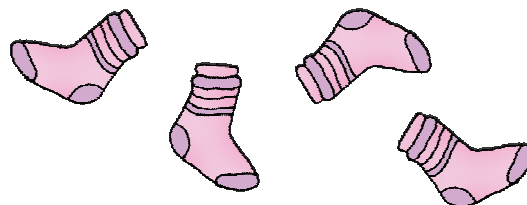

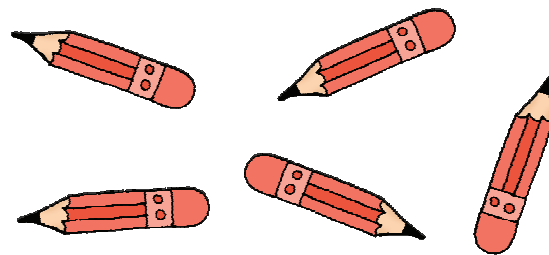
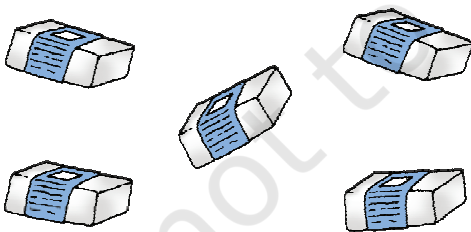
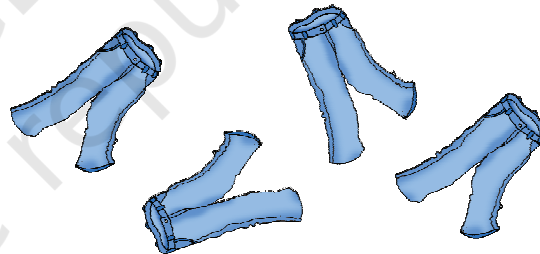
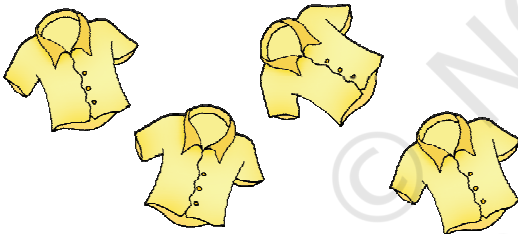







Numbers from One to Nine

As many as



Teachers Note


Refer to page no. 138 to develop understanding of numbers from 1 to 9.

2018-19





Counting



One One One
One little baby
eating a bun.

Two Two Two
Two little children
go to the zoo.



Three Three Three
Three green parrots flying free.

Four Four Four
Four hungry pups
want to eat more.




Five Five Five
Five honey bees are
going to the hive.

Six Six Six
Six tiny nails
Soni has to fix.




Seven Seven Seven
Seven little dwarfs
are going to heaven.



Eight Eight Eight
Eight fat rats
chase a cat.



Nine Nine Nine
Nine red ants
walk in a line.







More or Less

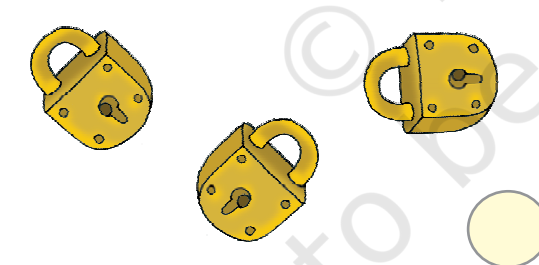

Tick(✓) more.

 More <input checked="" type="checkbox"/>	 Less <input type="checkbox"/>
---	---

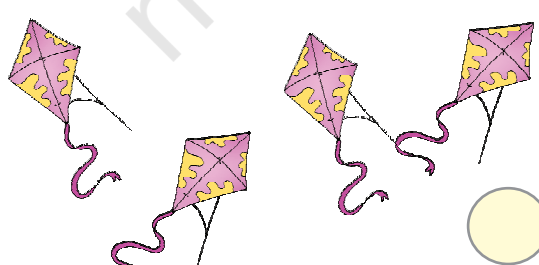
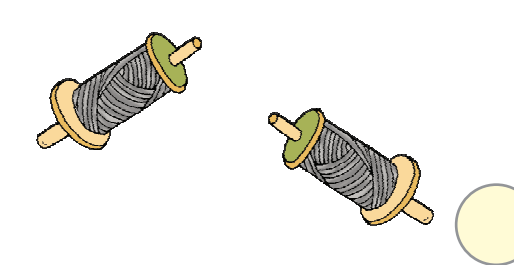
Tick(✓) more.

 <input type="checkbox"/>	 <input type="checkbox"/>
--	---

Tick(✓) less.

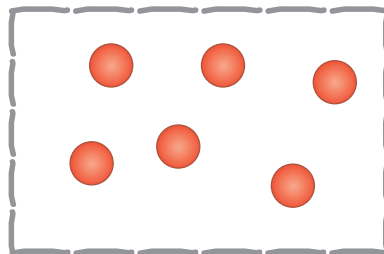
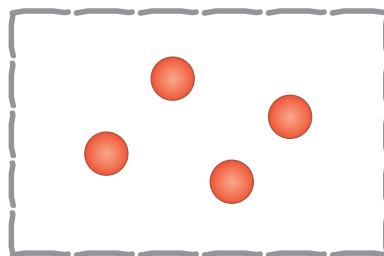
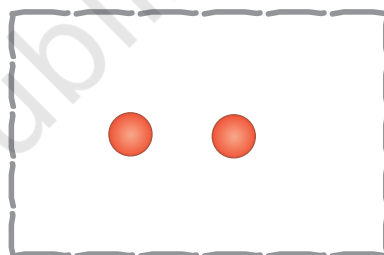
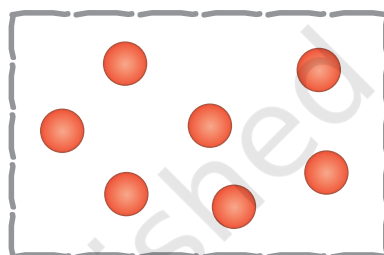
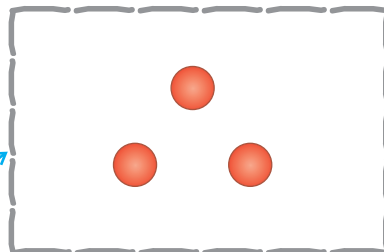


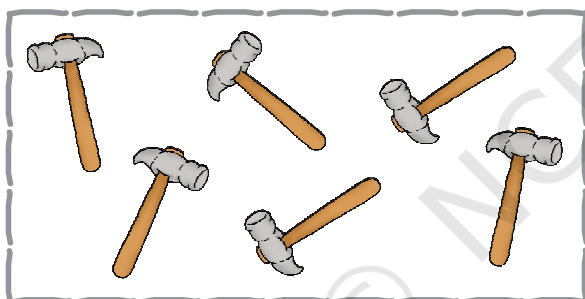


 <input type="checkbox"/>	 <input type="checkbox"/>
---	--

Tick(✓) more.

 <input type="checkbox"/>	 <input type="checkbox"/>
---	--

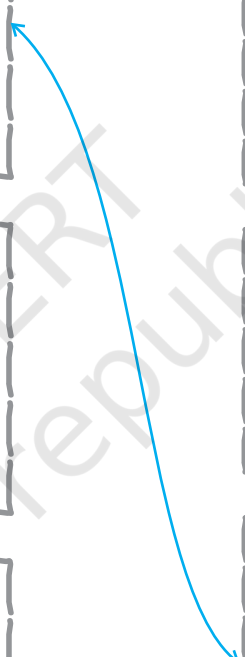
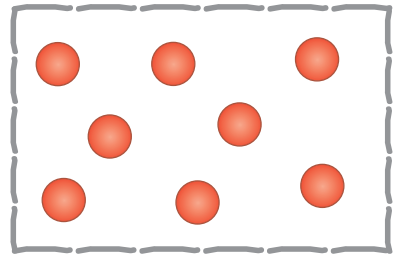
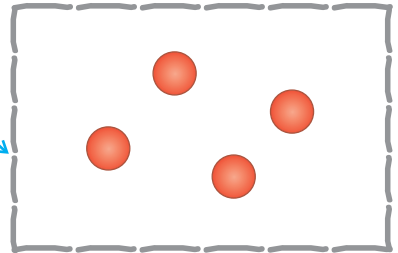
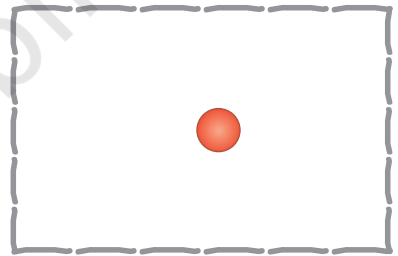
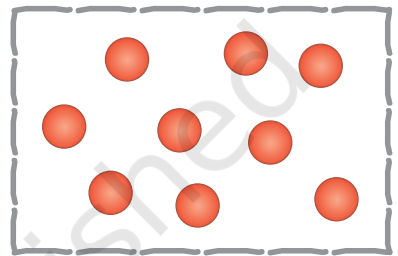
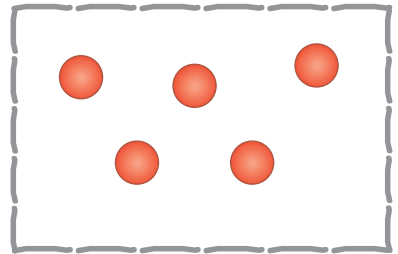
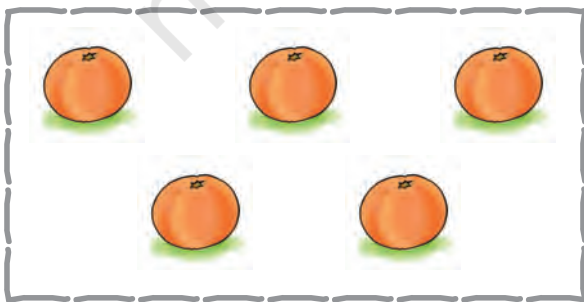



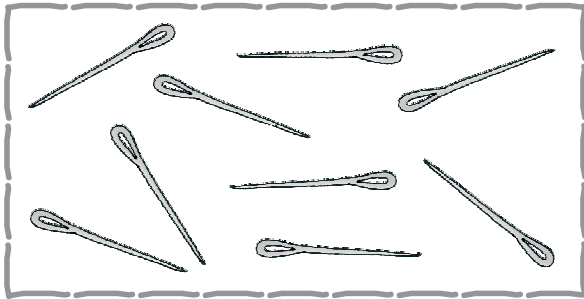




Count and Match





Count and Match





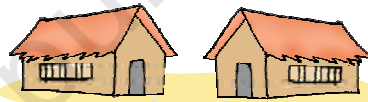

...						




Two



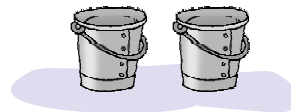
2
Two



2



2



2


2						

Three



3

Three



3



3

3

3						





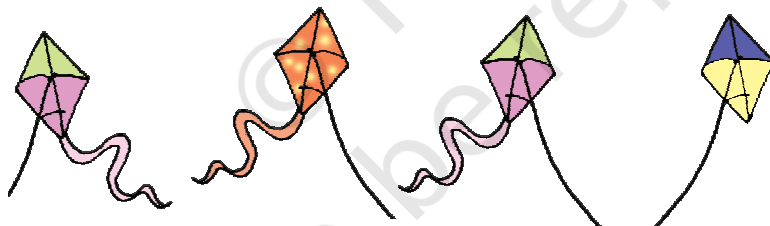
Four




4
Four



4



4





4

4						



5

Five



5

5





5

5						





Count and match.



4

3


2

1

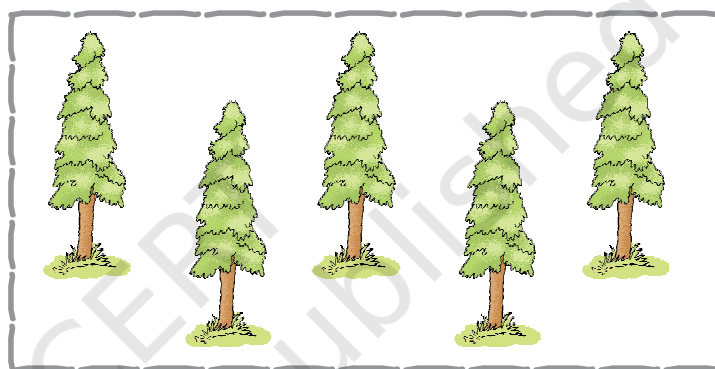
5

Make groups of


4 bottles




3 Trees



2 Drums




5 Lanterns






Colour 5 balloons




Colour 4 flowers



Colour 2 trees



Colour 3 boats




Six



6

Six



6						

6


6

6






Seven



7
Seven



7



7



7

7						




Eight




8

Eight



8



8



8

8						






Nine



9

Nine



9




9




9

9						

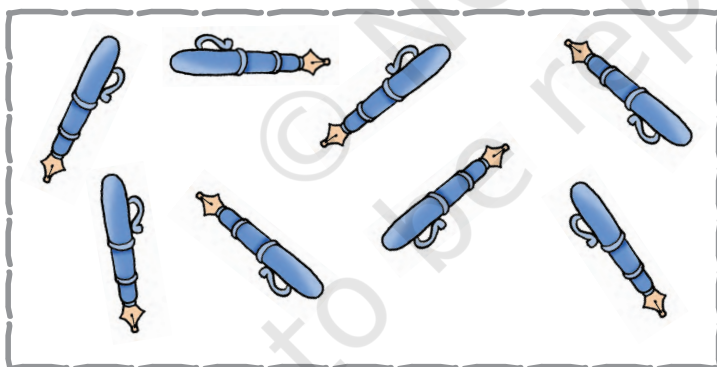
Count and match.




6



8



9




7





Make groups of


6 Leaves




7 Glasses



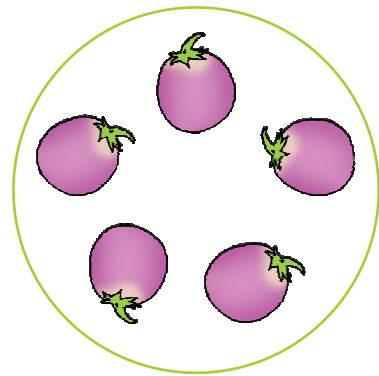

8 Potatoes



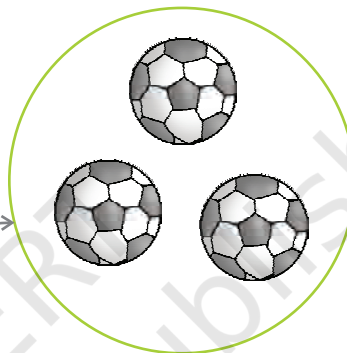

9 Ants



Match the numbers with the pictures.



1

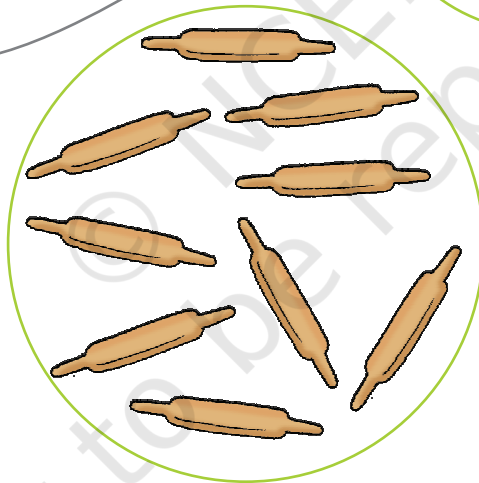


6

2

7

3




8

4

9

5







Colour 6 birds




Colour 9 mangoes




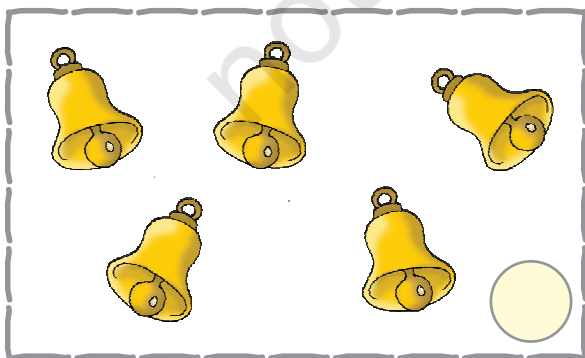


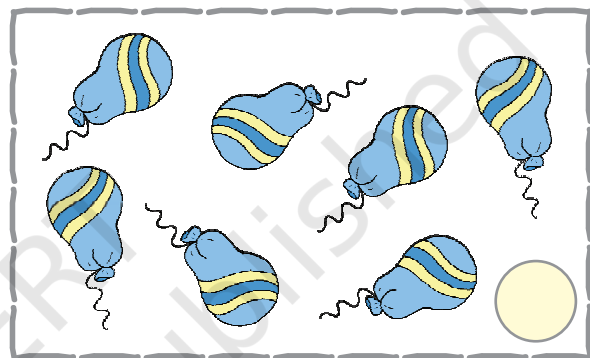



Colour 1 elephant



Colour 7 bricks










Name these things and write their number in the circle.

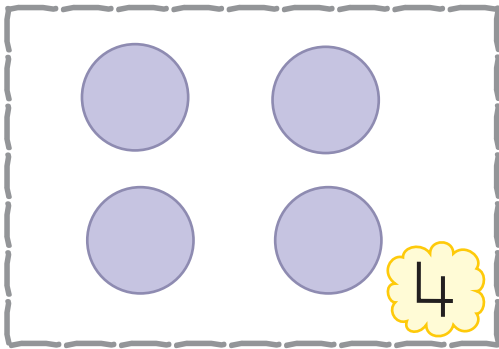




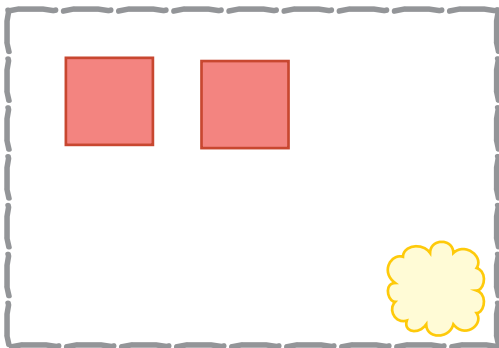
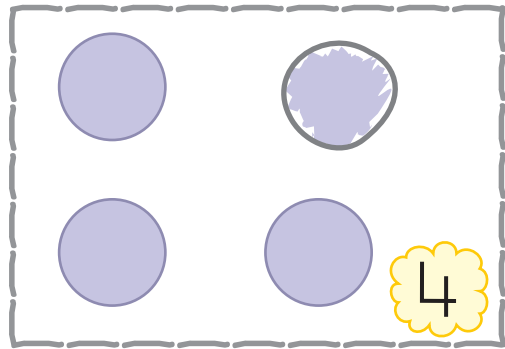
Colour the collection which has more objects.




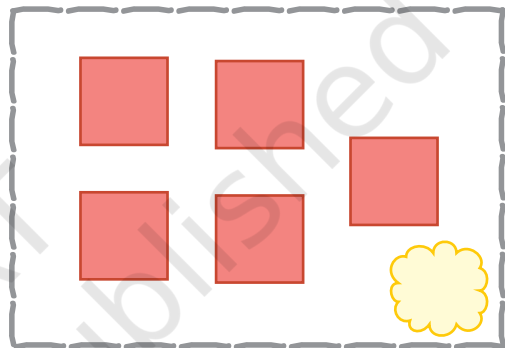
Make the collection equal.




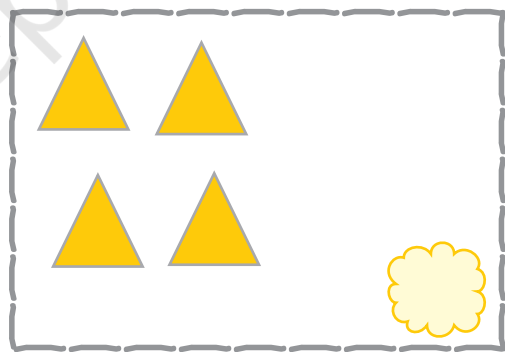
=




=



=



=






Join in order.



Write the missing number.




What comes before and after 5?




What comes before 6?




What comes after 1?




What comes before and after 4?



What are the next numbers?





What are the next numbers?






Zero


Five juicy mangoes
kept in a basket.
If you pick and eat one
how many will be left?





Four juicy mangoes
kept in a basket.
If you pick and eat one
how many will be left?



Three juicy mangoes
kept in a basket.
If you pick and eat one
how many will be left?



Two juicy mangoes
kept in a basket.
If you pick and eat one
how many will be left?



One juicy mango
kept in a basket.
If you pick and eat one
how many will be left?


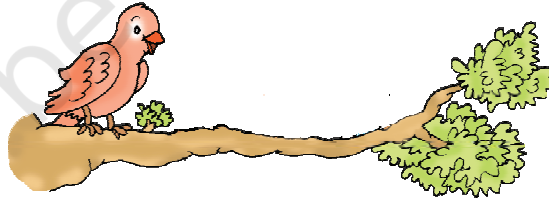





0

Zero




Count and write the number of birds on the branch.







How many in the cage.




3 Mice



Mouse




Mice



Mice

How many balloons in the hand.



3 Balloons



Balloons



Balloon



Balloons
