WORK SHEET NO. 4 Date_____

Month_____

<u>Competency : Ability to Compute</u>

1.

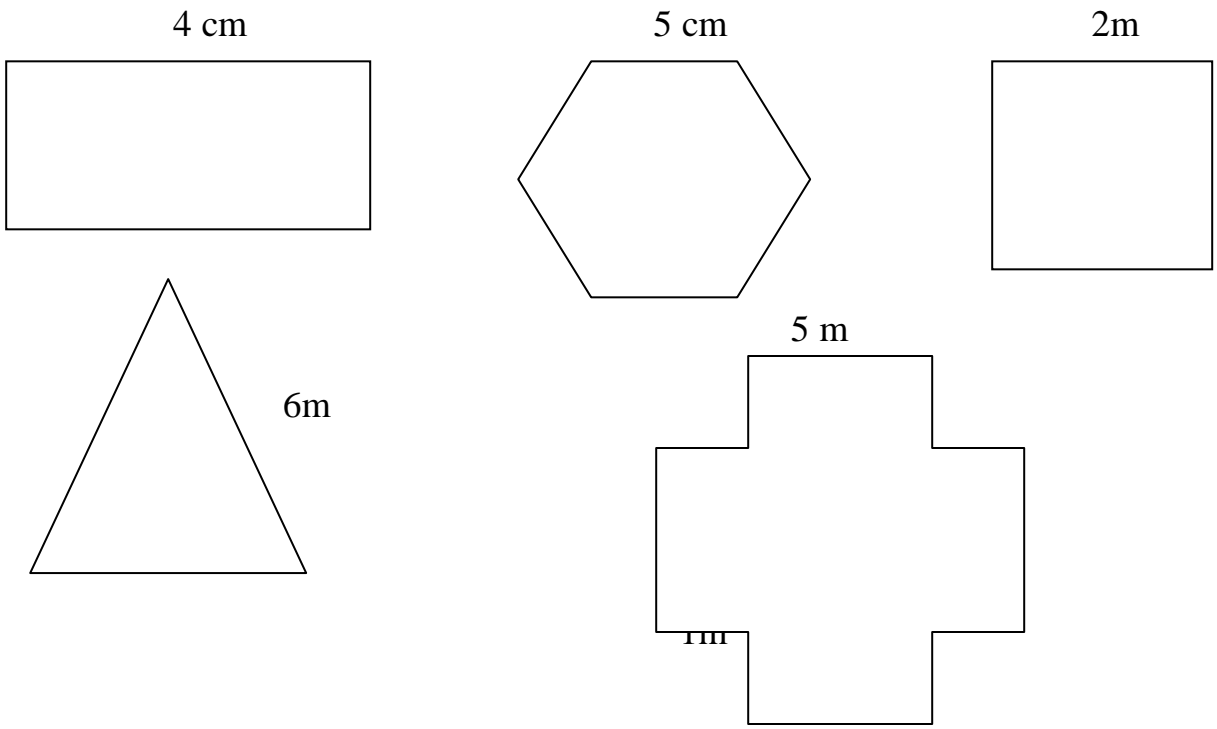

Find the boundary for the following figures:

2. Answer the following:

1.Find the boundary around a square field of 13m and 65 cm.

2.Find the distance around a rectangular table of length 50 cm and width of 20m.

3. Find the length of the barbed wire required to go around 4 times a rectangular field 63m and width of 35 m.

Teacher's sign. **Parents' sign.**