Water & Mirror Images

Skill Based Questions

Q.1. *Fill in the blanks*:

Directions: *Complete the following statements with an appropriate word / term to be filled in the blank space(s).*

1. In each of the questions draw mirror and water image of given objects.

	Object	MIRROR IMAGE	WATER IMAGE
(i)	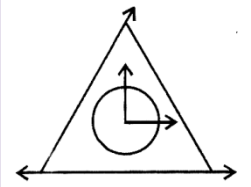		
(ii)	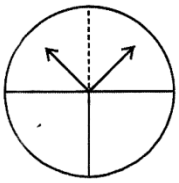		
(iii)	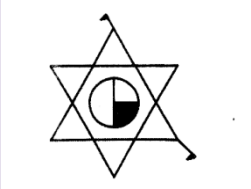		
(iv)	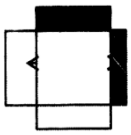		
(v)	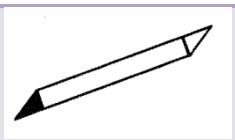		

(vi)	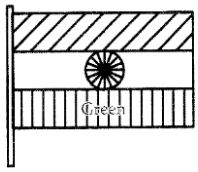		
(vii)	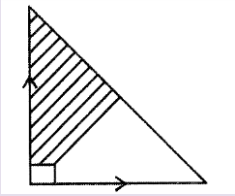		
(viii)	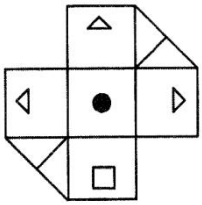		
(ix)	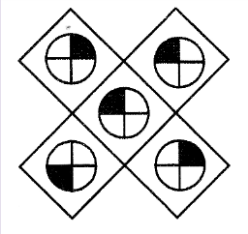		
(x)	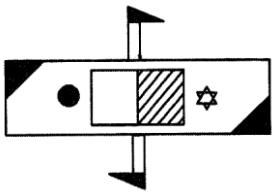		

2. In the following questions, the position of hour- hand and minute – hand of a clock are given. You have to draw the positions of hour hand and the minute hand of that clock as seen in a mirror and write the time.

	Positions of hour hand and minute hand	**Draw the positions of hour- hand and the minute hand as seen in a plane mirror**
(i)	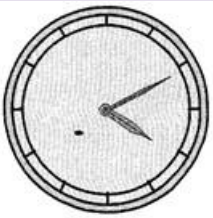 time 4 : 10	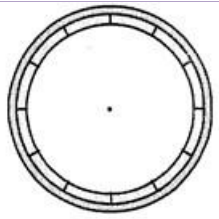 time .....
(ii)	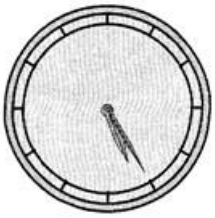 time 5 : 25	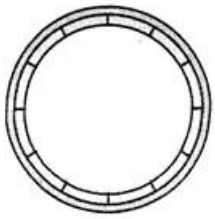 time .....
(iii)	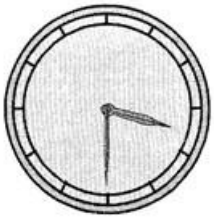 time 3 : 30	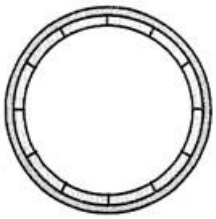 time .....
(iv)	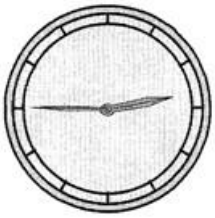 time 2 : 45	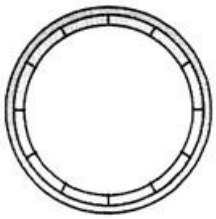 time .....

(v)	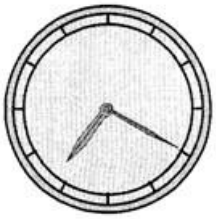 time 7 : 20	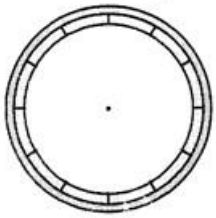 time .....
(vi)	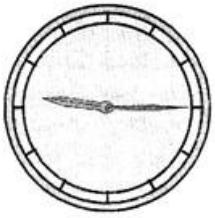 time 9 : 15	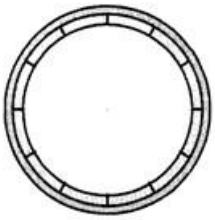 time .....
(vii)	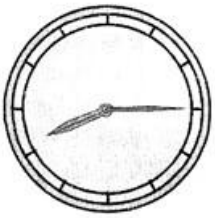 time 8 : 15	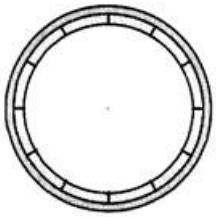 time .....
(viii	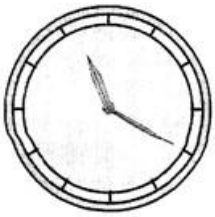 time 11 : 20	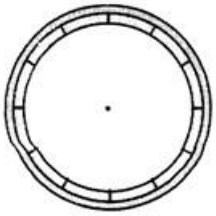 time .....
(ix)	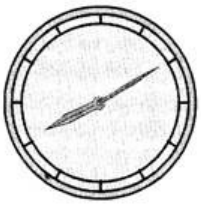 time 8 : 10	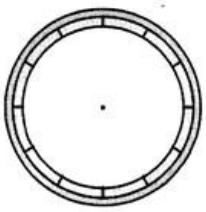 time .....
(x)	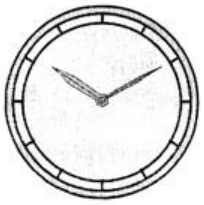 time 10 : 10	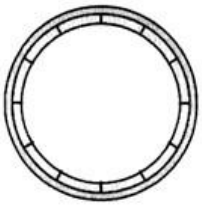 time .....