WORK SHEET NO. 1 Date_____

Month_____

Competency : Understanding Basic Concepts

1. **Shade the given figures according to the fractions:**

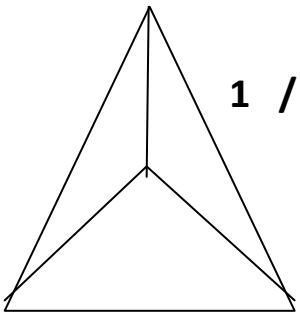

1 / 3

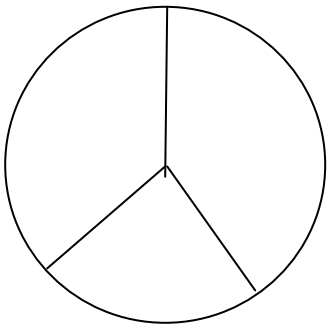

2 / 3

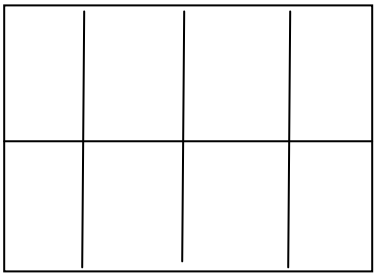

3/8

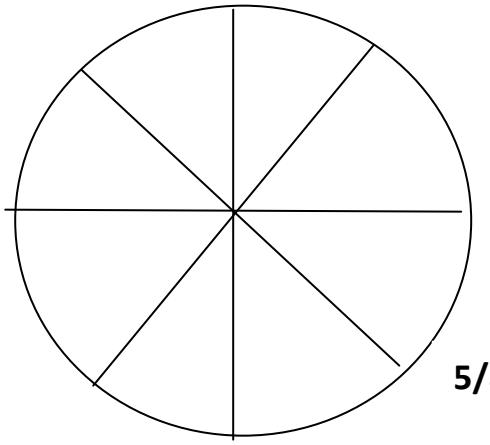

5/8

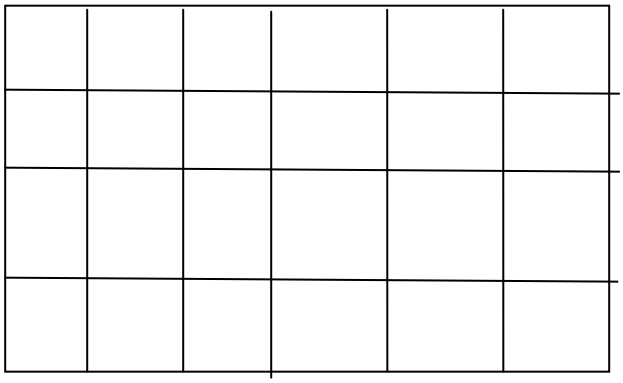

10/24

Teacher's sign. **Parents' sign.**