(Reasoning Workbook Question)

QUESTIONS

Direction (1-12): In each of the following questions, a transparent sheet in Fig. (X) with a design and a dotted line on it is given. This sheet X is to be folded along the dotted line. Choose the correct figure from the four alternatives that is similar to the folded form of Fig (X).

1.

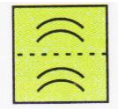

Fig. (X)

(a) 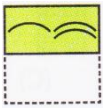

(b) 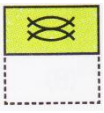

(c) 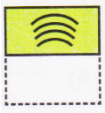

(d) 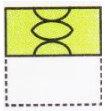

2.

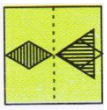

Fig. (X)

(a) 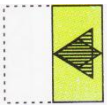

(b) 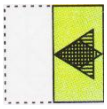

(c) 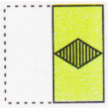

(d) 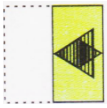

3.

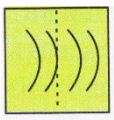

Fig. (X)

(a) 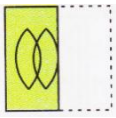

(b) 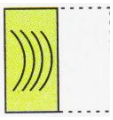

(c) 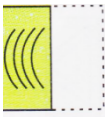

(d) 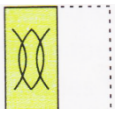

4.

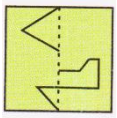

Fig. (X)

(a) 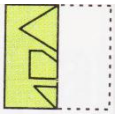

(b) 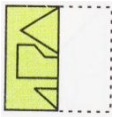

(c) 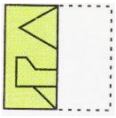

(d) 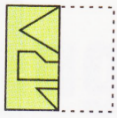

5.

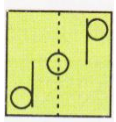

Fig. (X)

(a) 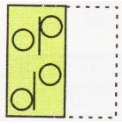

(b) 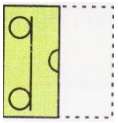

(c) 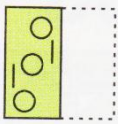

(d) 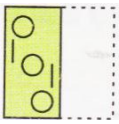

6.

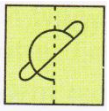

Fig. (X)

(a) 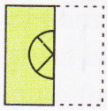

(b) 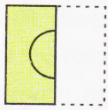

(c) 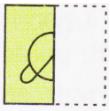

(d) 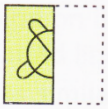

7.

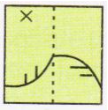

Fig. (X)

(a) 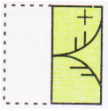

(b) 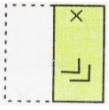

(c) 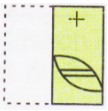

(d) 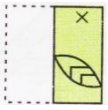

8.

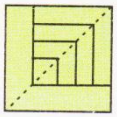

Fig. (X)

(a) 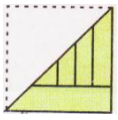

(b) 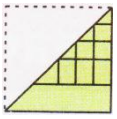

(c) 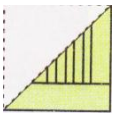

(d) 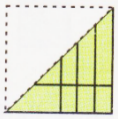

9.

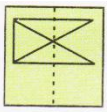

Fig. (X)

(a) 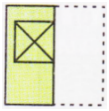

(b) 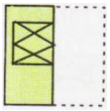

(c) 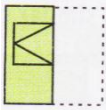

(d) 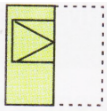

10.

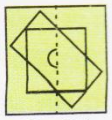

Fig. (X)

(a) 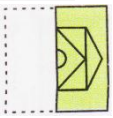

(b) 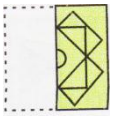

(c) 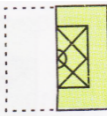

(d) 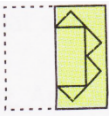

11.

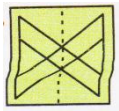

Fig. (X)

(a) 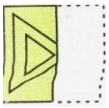

(b) 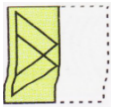

(c) 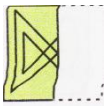

(d) 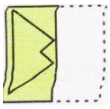

12.

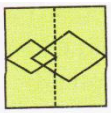

Fig. (X)

(a) 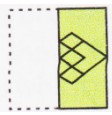

(b) 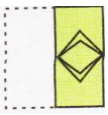

(c) 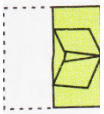

(d) 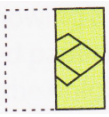

Direction (13-18): There are three forms X, Y and Z of a sheet of paper. Figures X and Y respectively show the two consecutive folds of the sheet. And the figure Z shows cuts of the folded sheet. Choose one figure from the four options (A), (B), (C) and (D), that is the unfolded form of the sheet.

13.

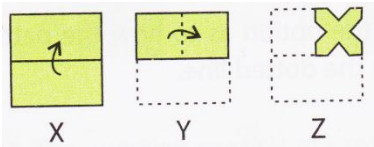

(a) 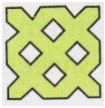

(b) 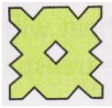

(c) 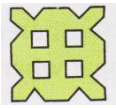

(d) 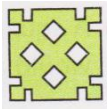

14.

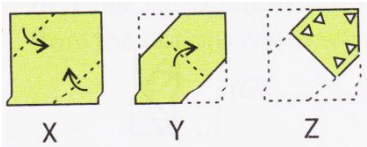

(a) 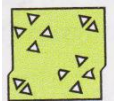

(b) 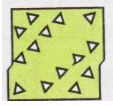

(c) 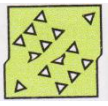

(d) 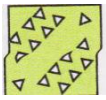

15.

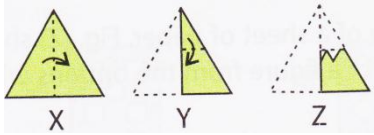

(a) 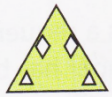

(b) 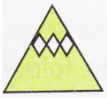

(c) 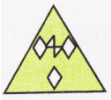

(d) 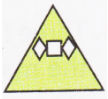

16.

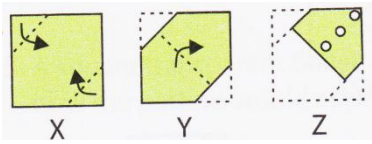

(a) 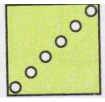

(b) 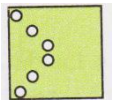

(c) 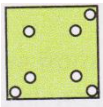

(d) 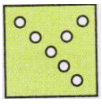

17.

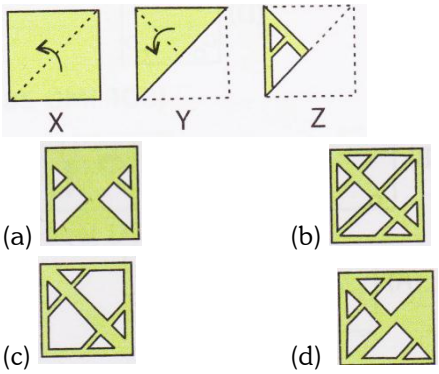

18.

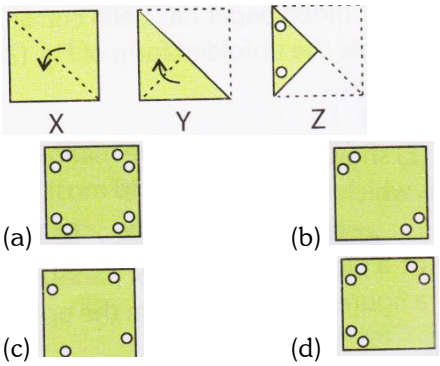

19.

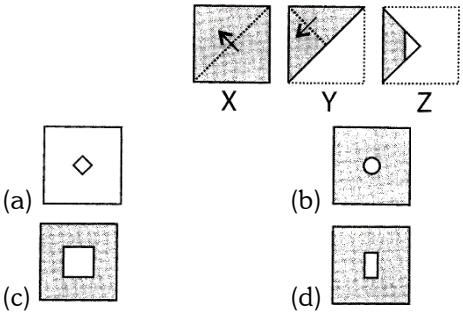

The question consist of a set of three figures X, Y and Z showing a sequence of folding of a piece of paper. Fig. (Z) shows the manner in which the folded paper has been cut. Select the figure from the options which would most closely resembles the unfolded form of fig. (Z). **(SOF NCO 2016)**

20.

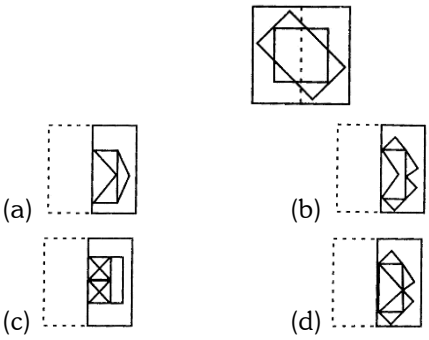

A square transparent sheet with a pattern is given. Find the option as to how the pattern would appear when the transparent sheet is folded along the dotted line.

21.

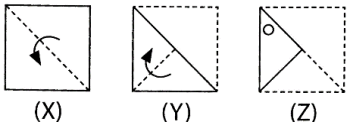

Three figures (X), (Y) and (Z) shows a sequence of folding of a sheet of paper. Fig. (Z) shows the manner in which the folded paper has been cut. Select a figure from the options which represents the unfolded form of Fig. (Z).

(a) 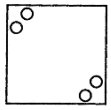

(b) 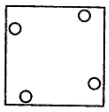

(c) 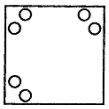

(d) 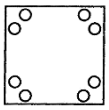

22.

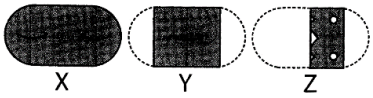

The given question consists of a set of three figures X, Y and Z showing a sequence of folding of a piece of paper. Fig. (Z) shows the manner in which the folded paper has been cut. Select a figure from the options which would most closely resemble the unfolded form of Fig. (Z). **(SOF NCO 2017)**

(a) 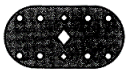

(b) 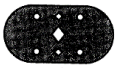

(c) 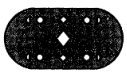

(d) 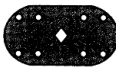

23.

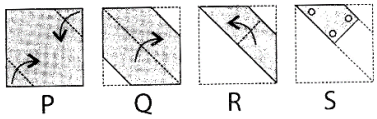

The given question consists of a set of four figures P/Q, Rand S showing a sequence of folding of a piece of paper. Fig. (S) shows the manner in which the folded paper has been cut Select the figure from the options which would most closely resemble the unfolded form of Fig, (S)

(a) 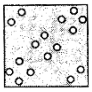

(b) 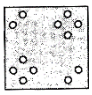

(c) 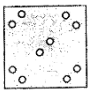

(d) 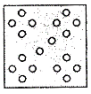

24.

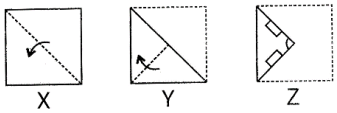

The question consists of a set of three figures X, Y and Z showing a sequence of folding a piece of paper. Fig. (Z) shows the manner in which the folded paper has been cut. Select the figure from the options which would most closely resembles the unfolded form of Fig. (Z).

(a) 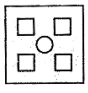

(b) 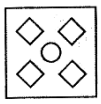

(c) 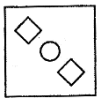

(d) 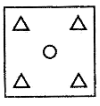

25.

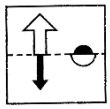

A square transparent Sheet (X) with a pattern is given. Select a figure from the options as to how the pattern would appear when the transparent sheet is folded along the dotted line. **(SOF IMO 2017)**

Sheet (X)

(a) 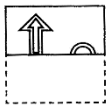

(b) 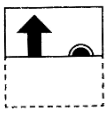

(c) 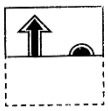

(d) 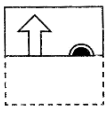

ANSWER - KEY									
1.	B	**2.**	B	**3.**	A	**4.**	C	**5.**	B
6.	D	**7.**	D	**8.**	A	**9.**	D	**10.**	B
11.	B	**12.**	A	**13.**	A	**14.**	B	**15.**	B
16.	A	**17.**	C	**18.**	A	**19.**	C	**20.**	D
21.	A	**22.**	A	**23.**	A	**24.**	B	**25.**	C

EXPLANATIONS

1. (b)

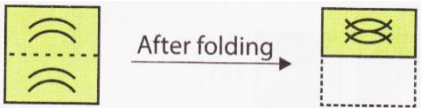

2. (b)

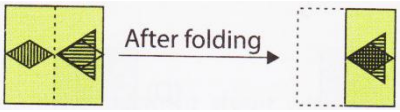

3. (a)

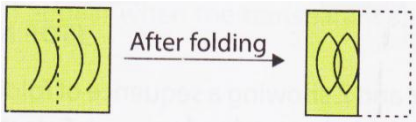

4. (c)

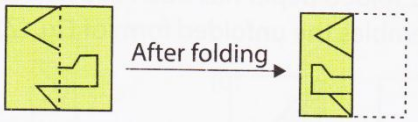

5. (b)

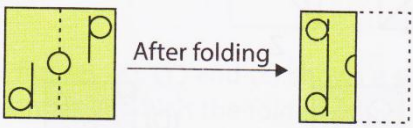

6. (d)

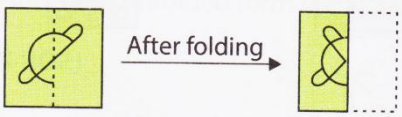

7. (d)

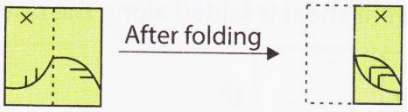

8. (a)

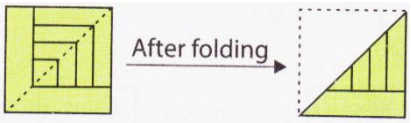

9. (d)

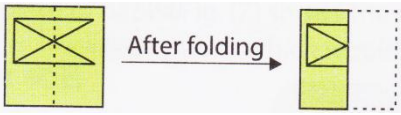

10. (b)

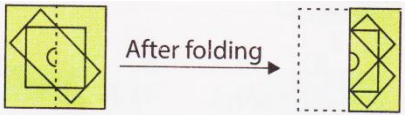

11. **(b)** 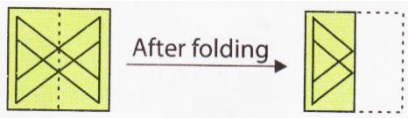

12. **(a)** 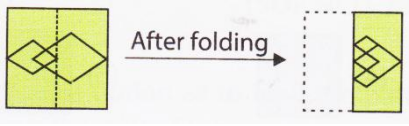

13. **(a)** 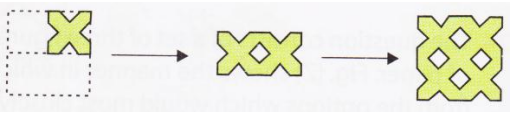

14. **(b)** 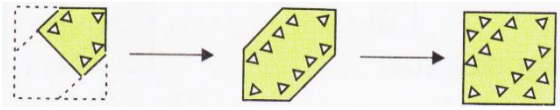

15. **(b)** 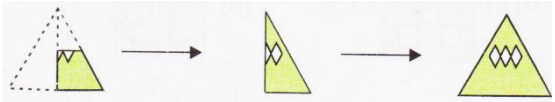

16. **(a)** 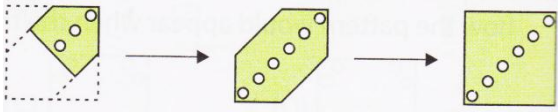

17. **(c)** 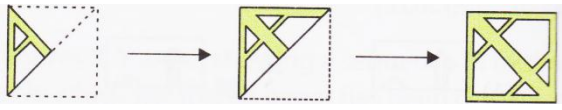

18. **(a)** 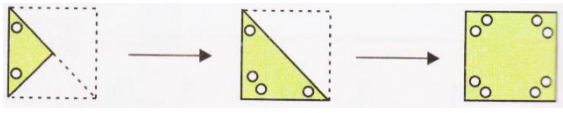