Figure Formation

Check Your Concepts

Q.1. *Match the following*:

Directions: *Given below are two columns - column I and column II. Match the two columns and write the correct answer in the given blank grid.*

1. Which of the figure in Column I can be formed from the pieces given in Column II. Match the appropriate pair.

COLUMN – I		COLUMN – II	
A.	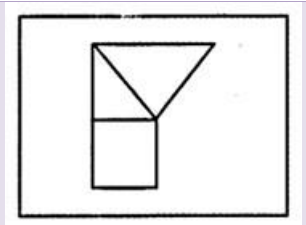	**(i)**	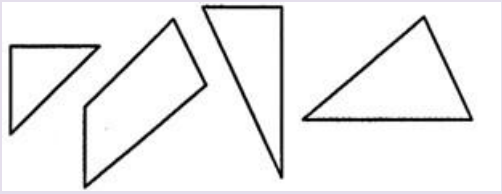
B.	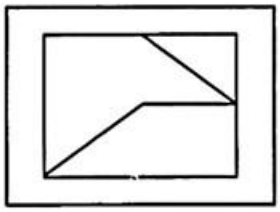	**(ii)**	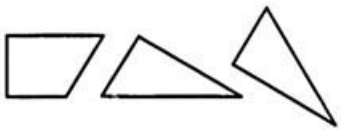
C.	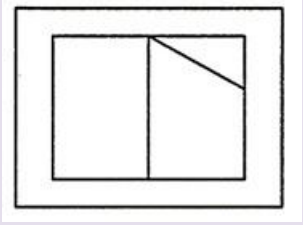	**(iii)**	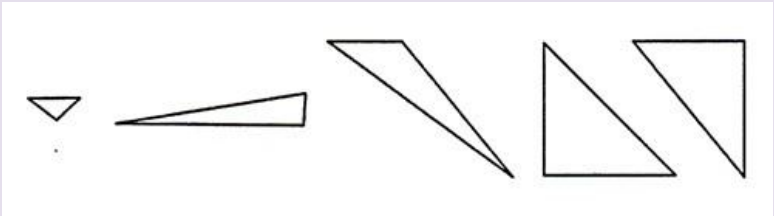
D.	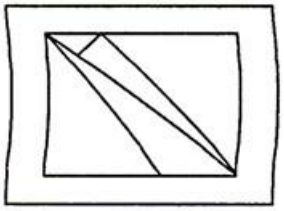	**(iv)**	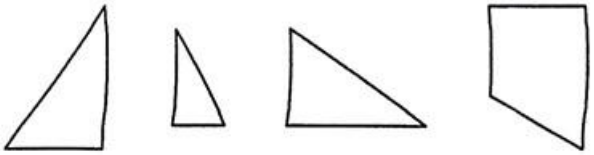

E.	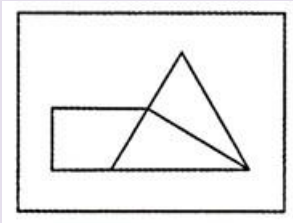	**(v)**	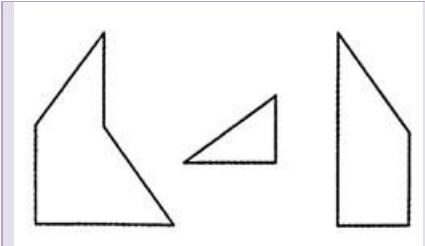
F.	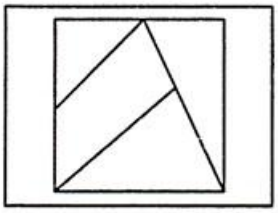	**(vi)**	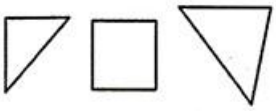

Q.2. ***Multiple choice questions*:**

Directions: *Read the following questions and choose the answer that best answer the question.*

1. In each of the following questions, you are given a figure (X) followed by four alternative figure (a), (b), (c) and (d) such that figure (X) is embedded in one of them. Pick out the alternative figure which contain figure (X) as its part.

(i)

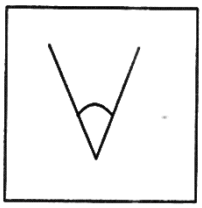

(X)

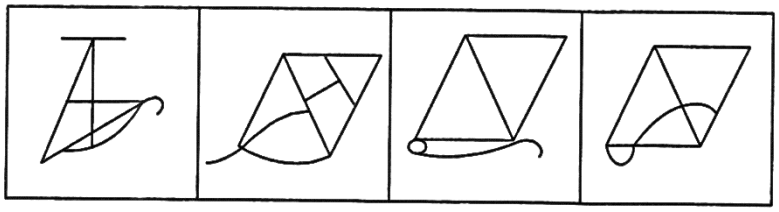

(a) (b) (c) (d)

(ii)

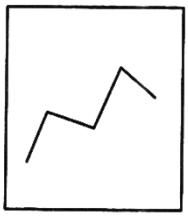

(X)

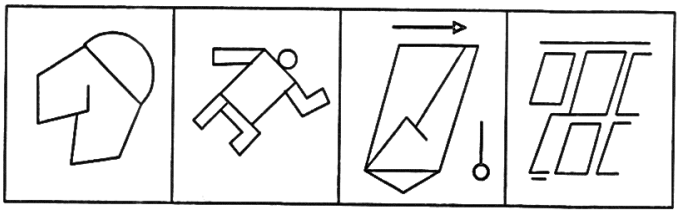

(a) (b) (c) (d)

(iii)

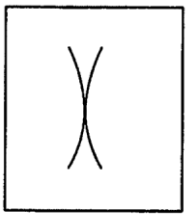

(X)

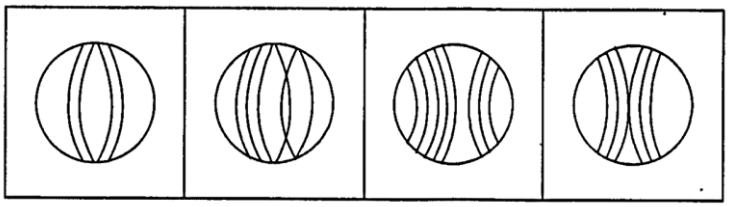

(a) (b) (c) (d)

(iv)

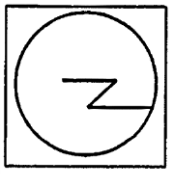

(X)

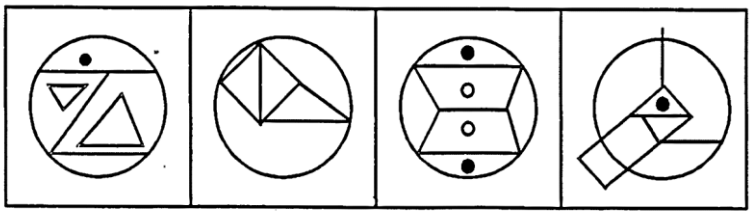

(a) (b) (c) (d)

(v)

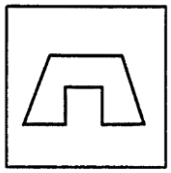

(X)

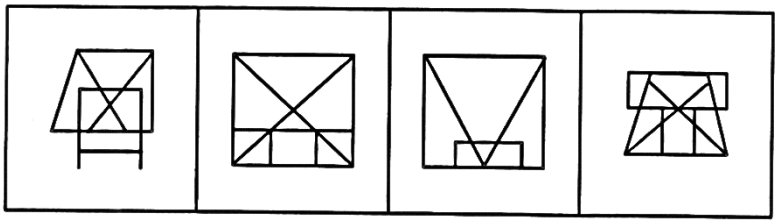

(a) (b) (c) (d)

(vi)

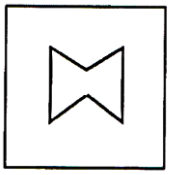

(X)

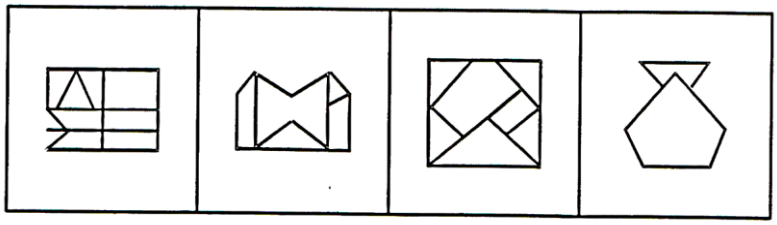

(a) (b) (c) (d)

(vii)

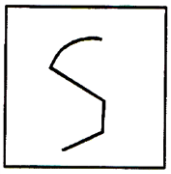

(X)

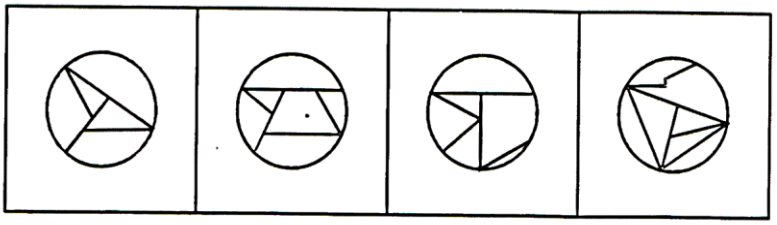

(a) (b) (c) (d)