Chapter -1

Shapes And Space

Question 1:

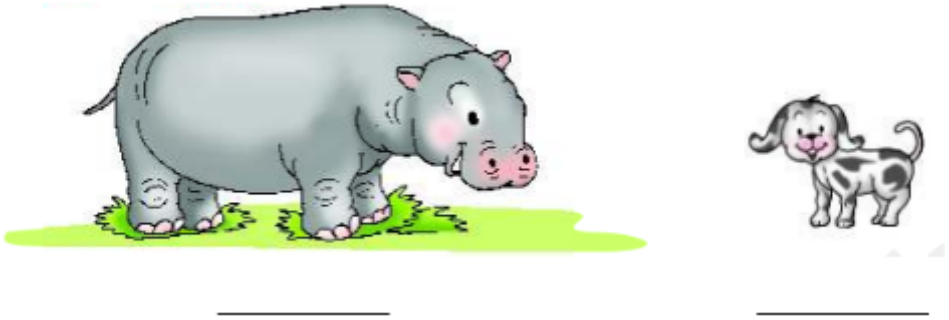

Tick (✓) the **bigger**.

Answer:

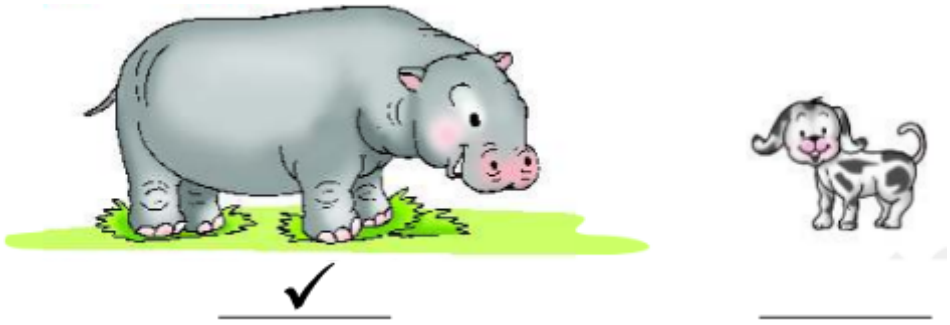

Question 2:

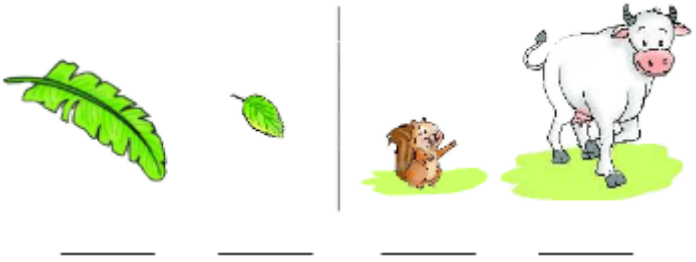

Tick (✓) the **smaller**.

Answer:

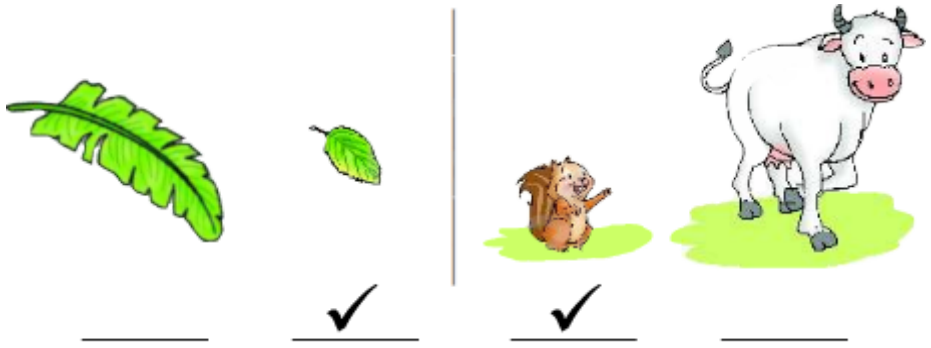

Question 3:

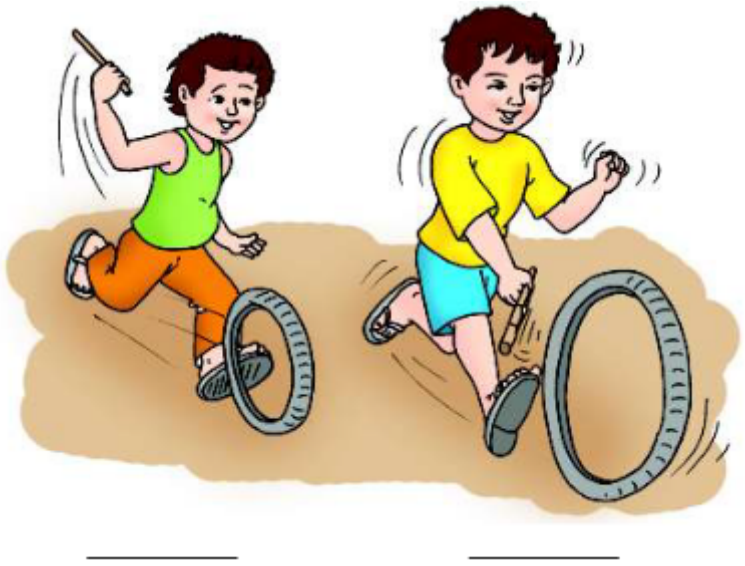

Tick (✓) the **smaller** tyre.

Answer:

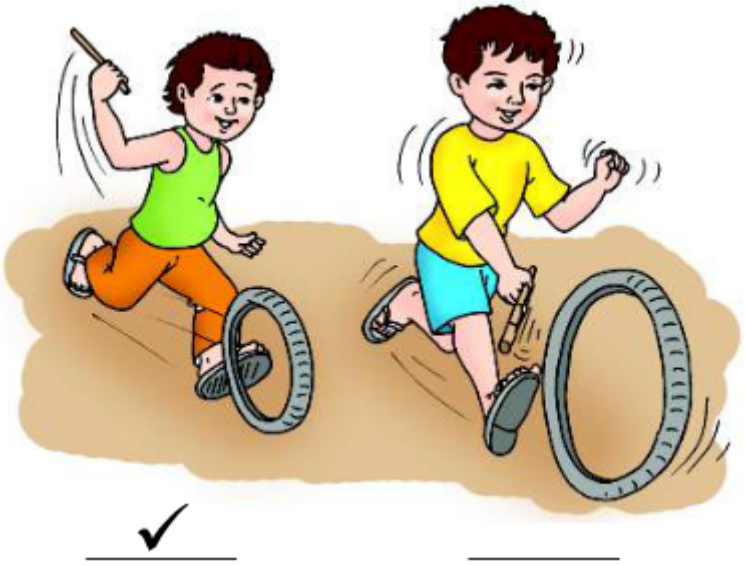

Question 4:

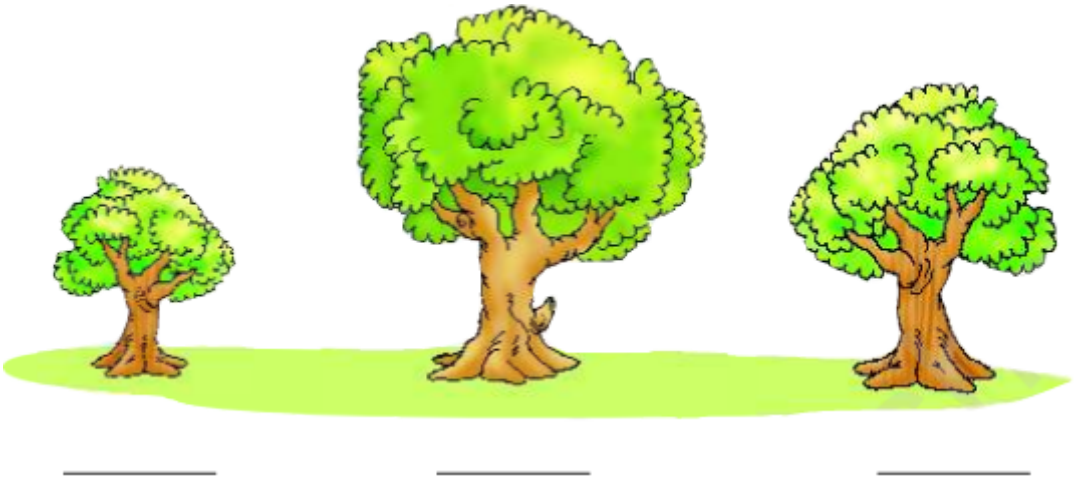

Tick (✔) the **smallest** tree.

Answer:

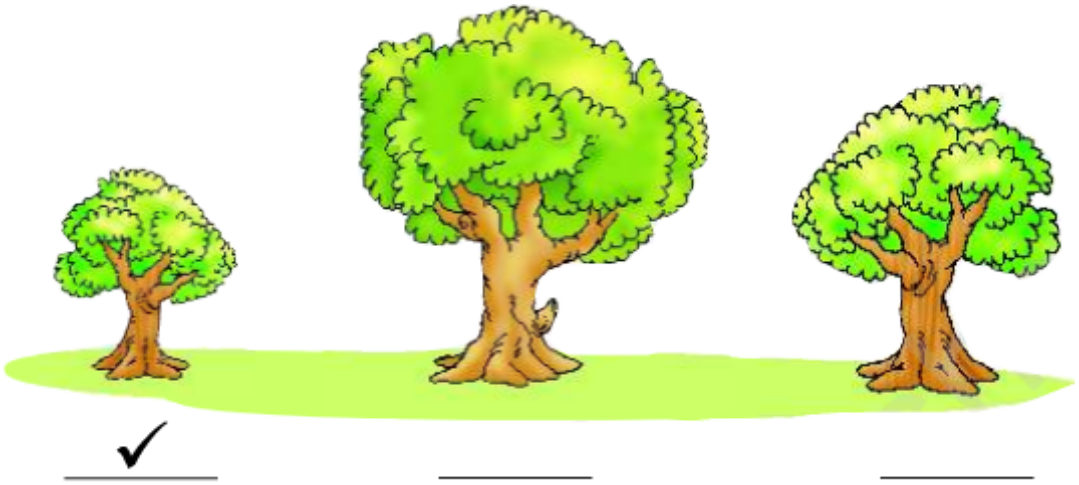

Question 5:

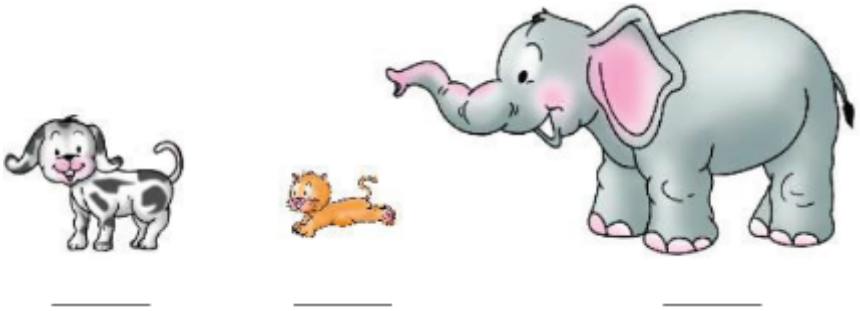

Tick (✔) the **biggest** animal.

Answer:

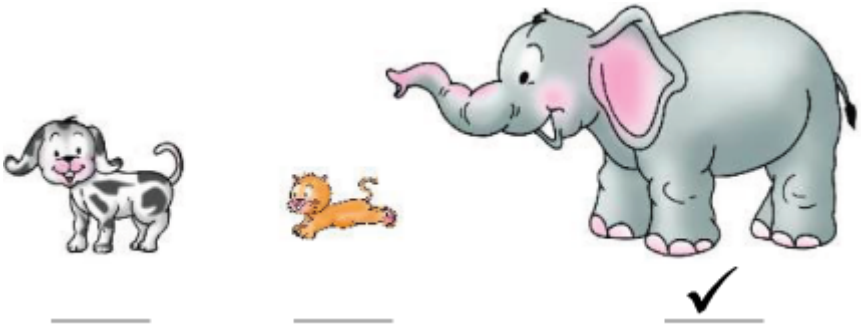

Question 6:

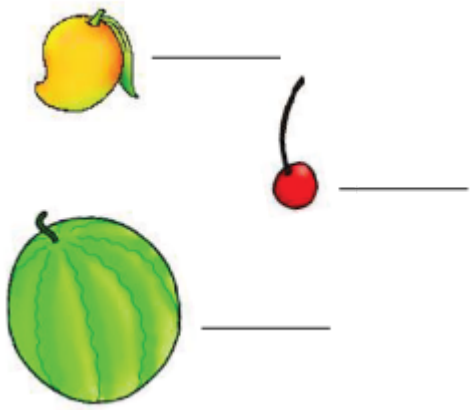

Tick (✔) the **smallest** fruit.

Answer:

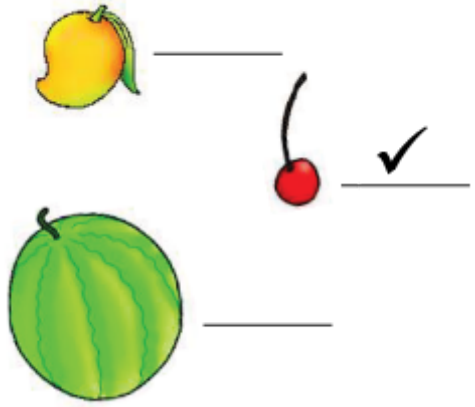

Question 7:

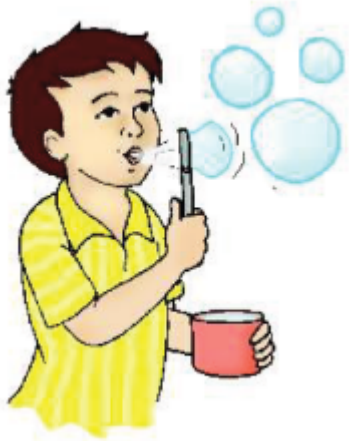

Tick (✔) the **biggest** bubble.

Answer:

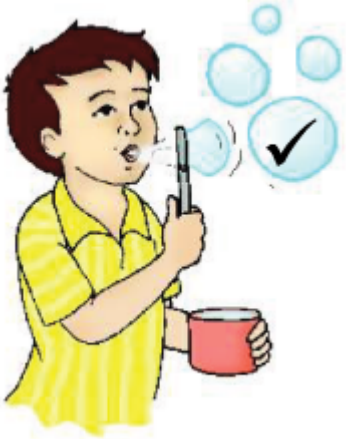

Question 8:

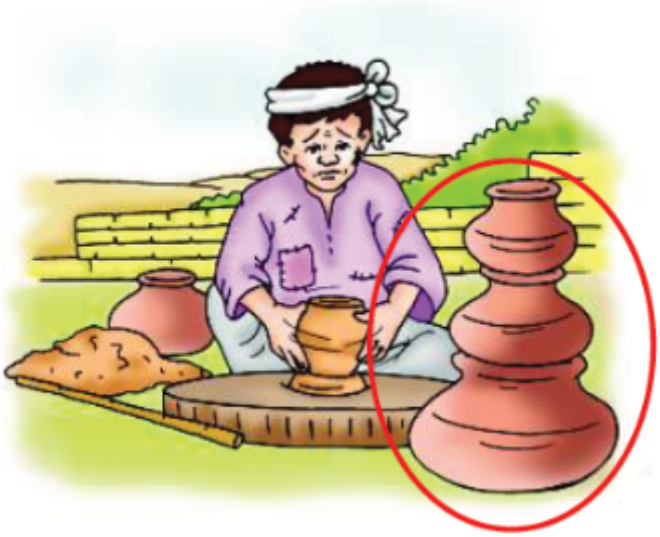

Tick (✔) the pot on the **top**.

Answer:

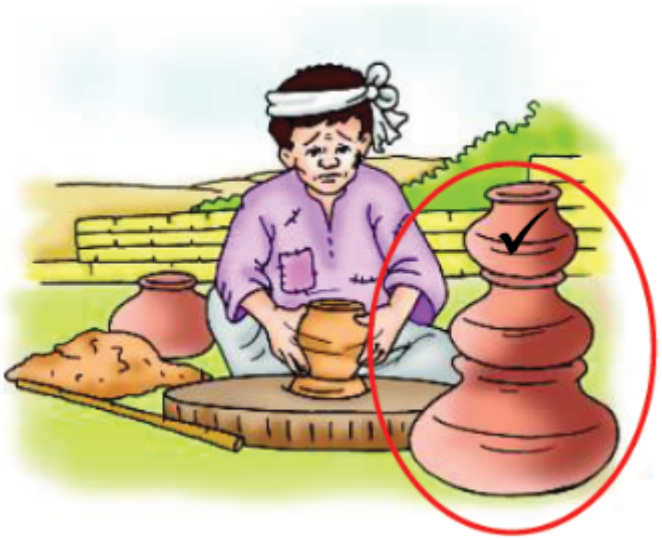

Question 9:

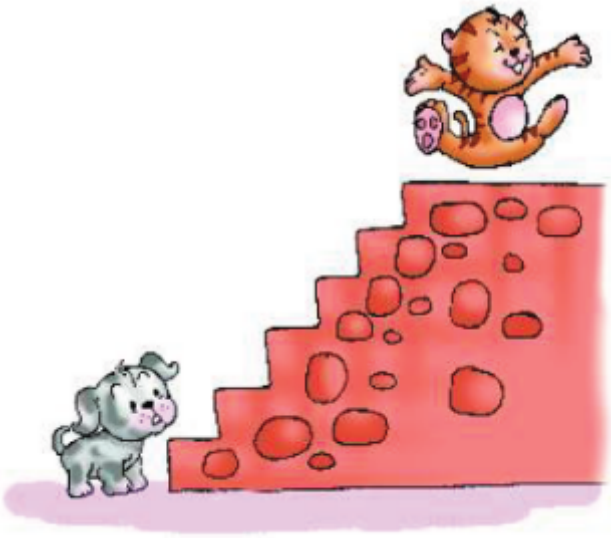

Tick (✔) the animal at the **bottom** of the stairs.

Answer:

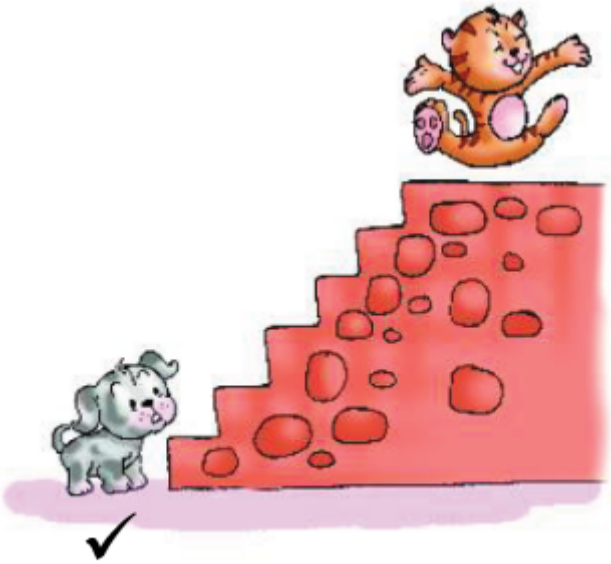

Question 10:

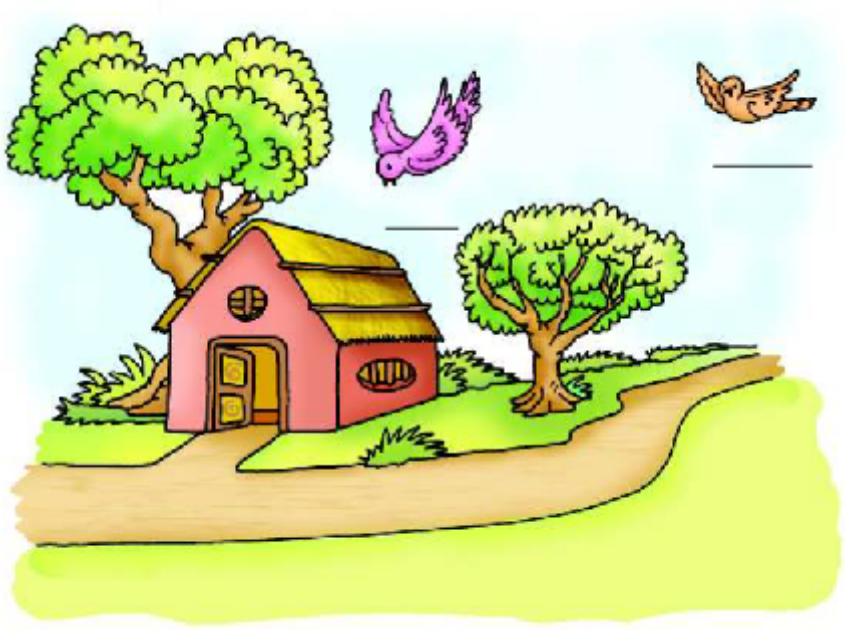

Tick (✔) the bird **nearer** to home.

Answer:

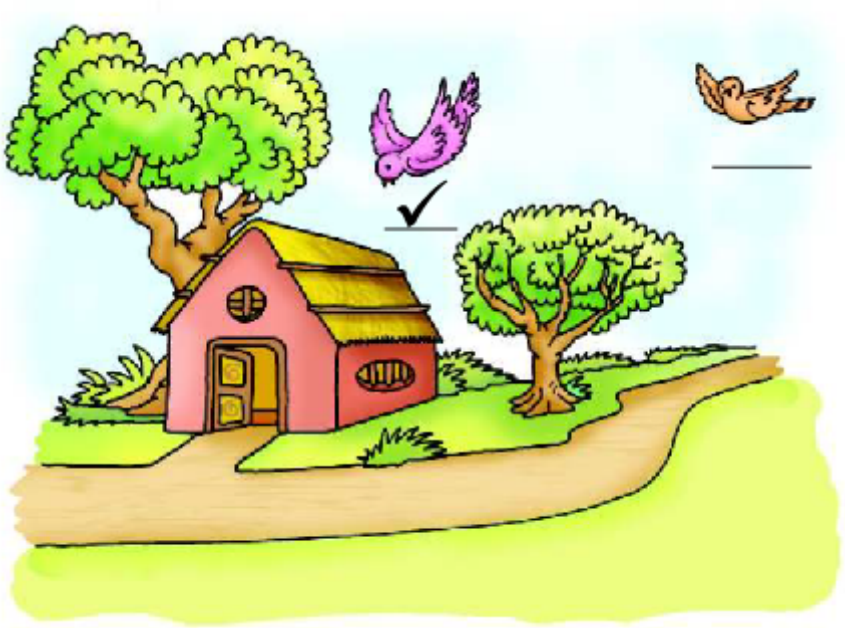

Question 11:

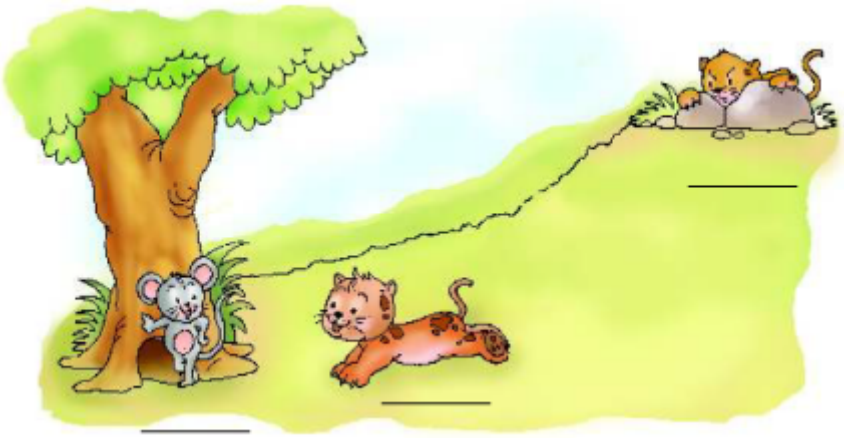

Tick (✔) the cat **farther** from the tree.

Answer:

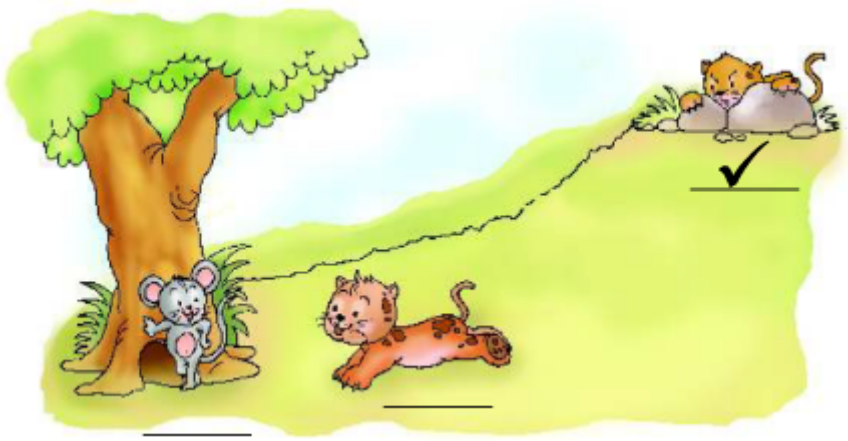

Question 12:

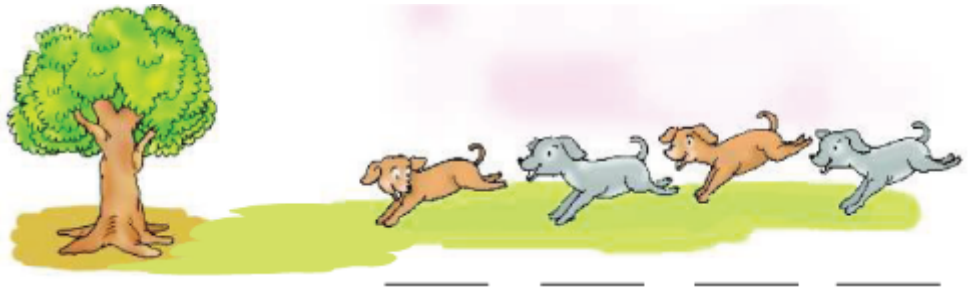

Tick (✔) the puppy **farthest** from the tree.

Answer:

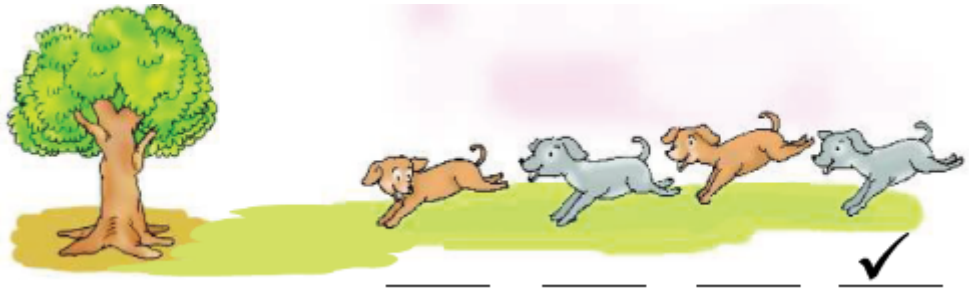

Question 13:

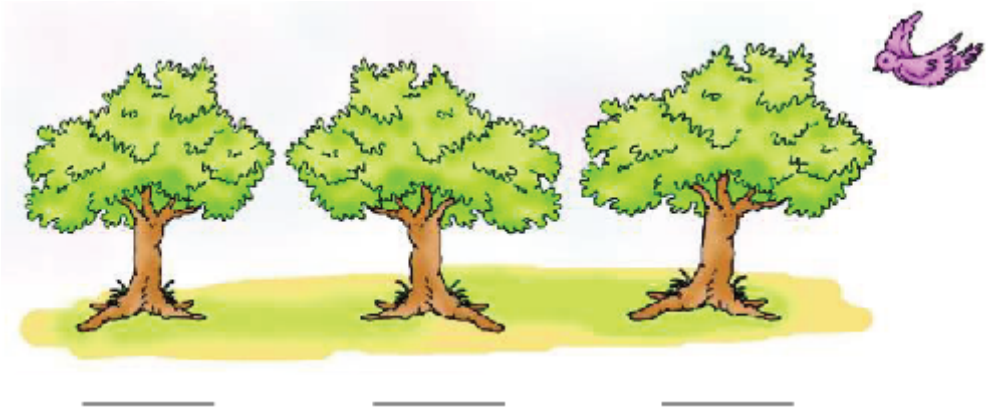

Tick (✔) the tree **nearest** to the bird.

Answer:

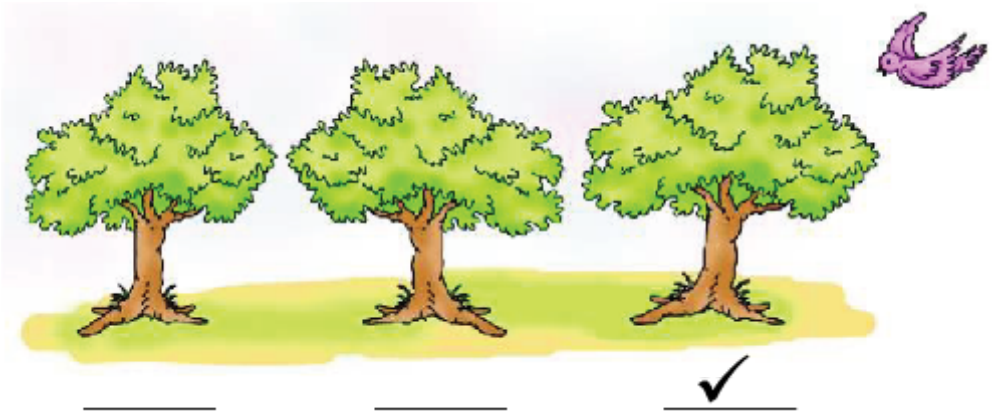

Question 14:

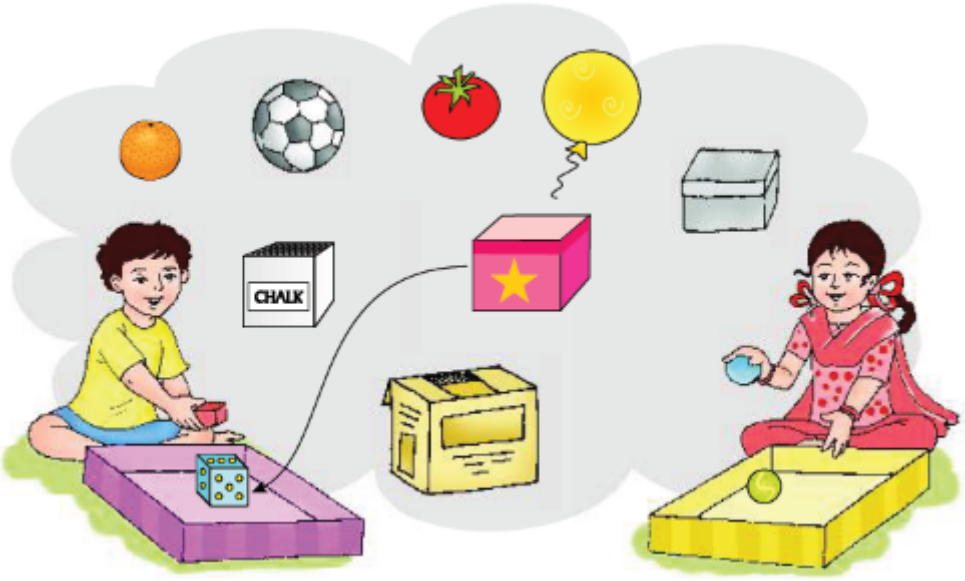

Put the shapes in the pink and yellow boxes by drawing a line.

Answer:

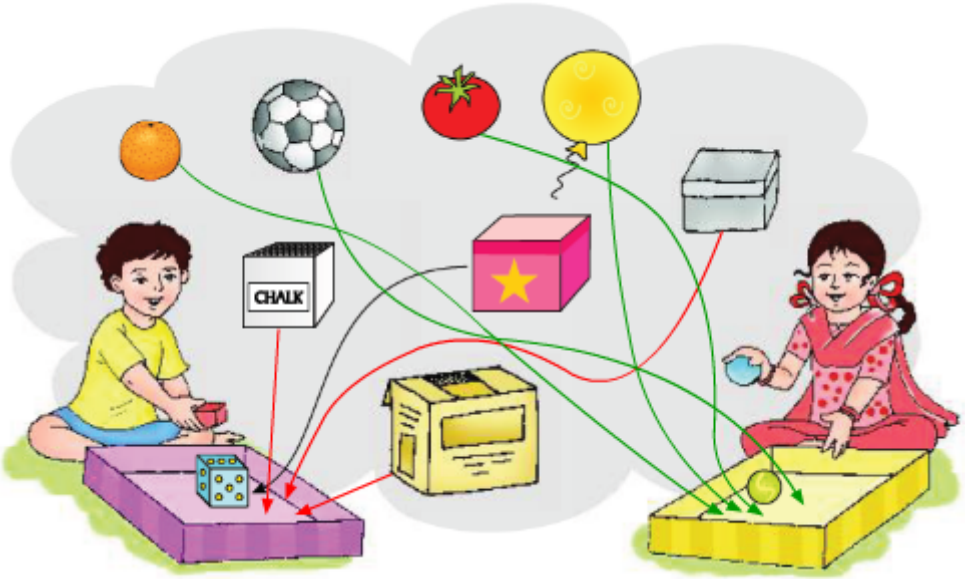

Question 15:

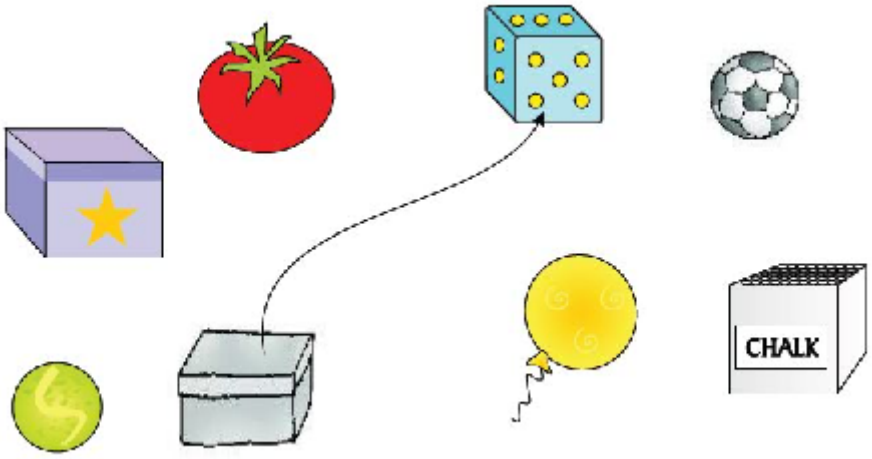

Match the similar shapes by drawing a line.

Answer:

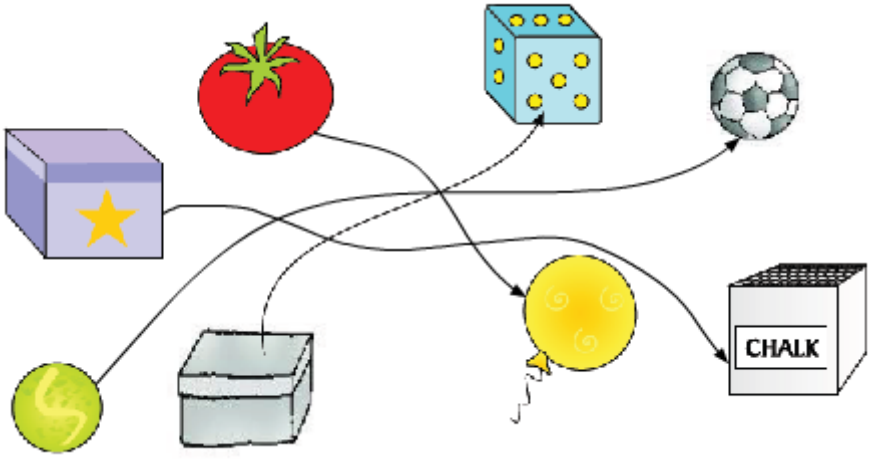

Question 16:

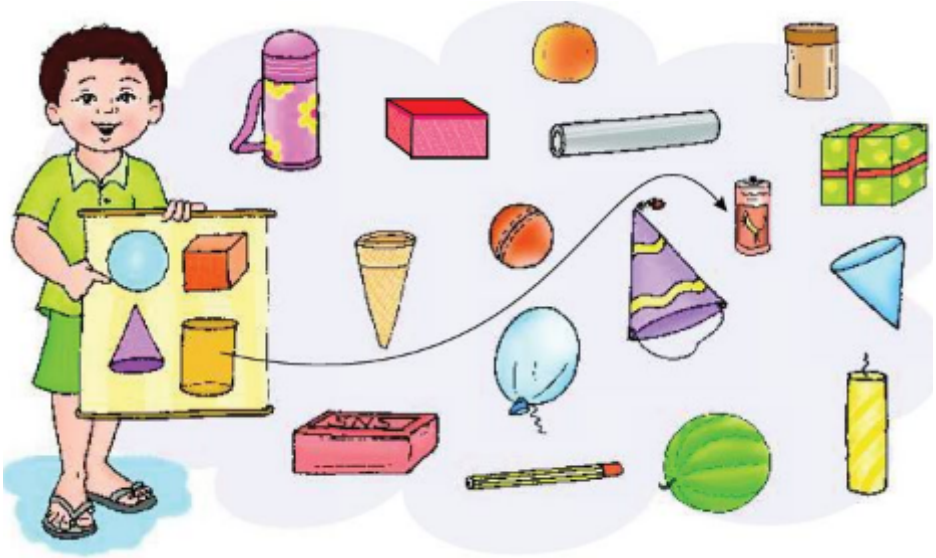

Sort shapes by joining with similar shapes.

Answer:

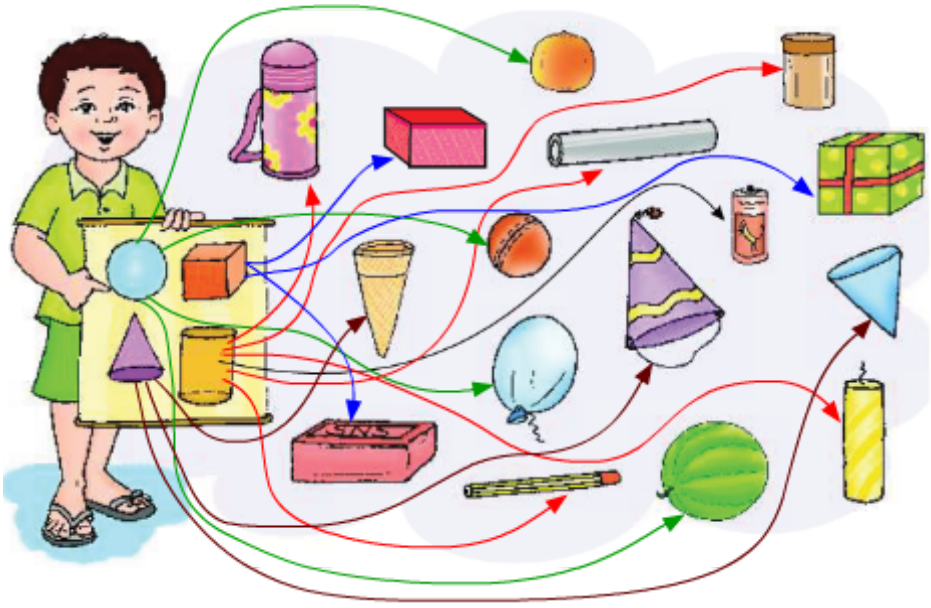

Question 17:

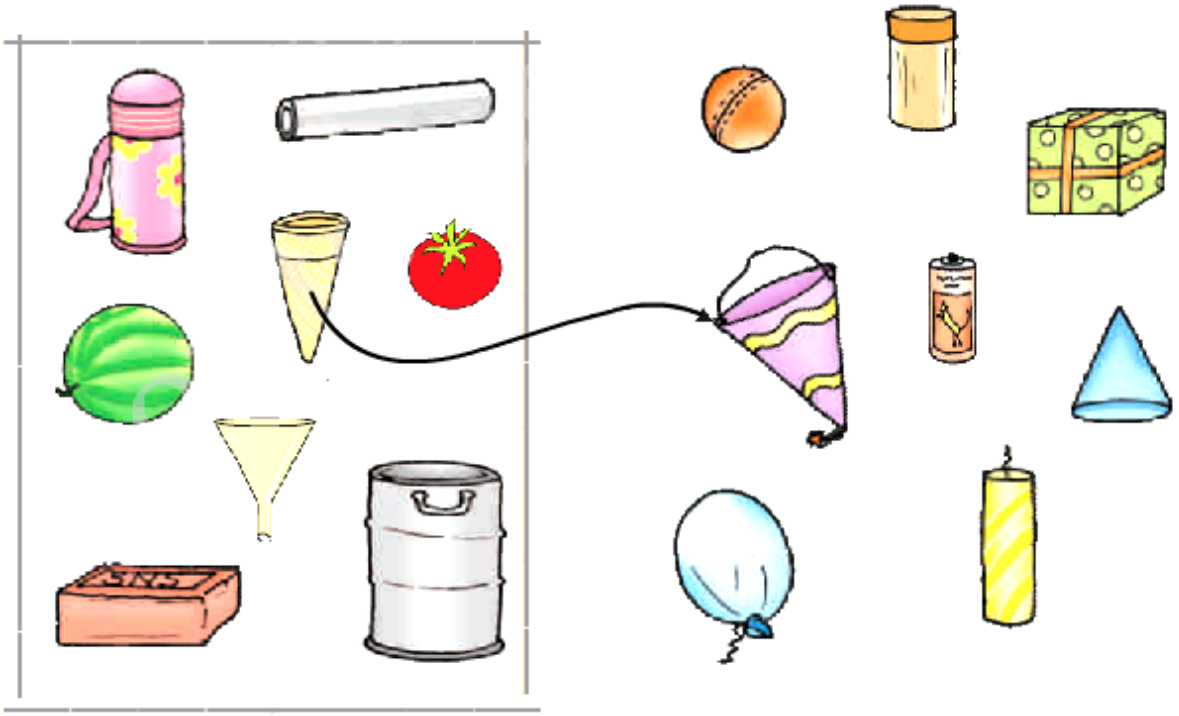

Make pairs of similar shapes.

Answer:

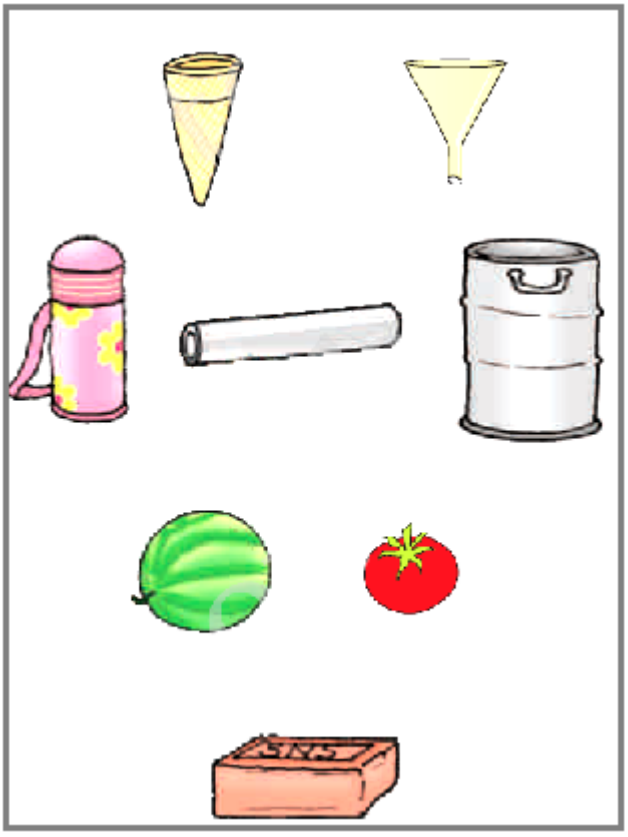

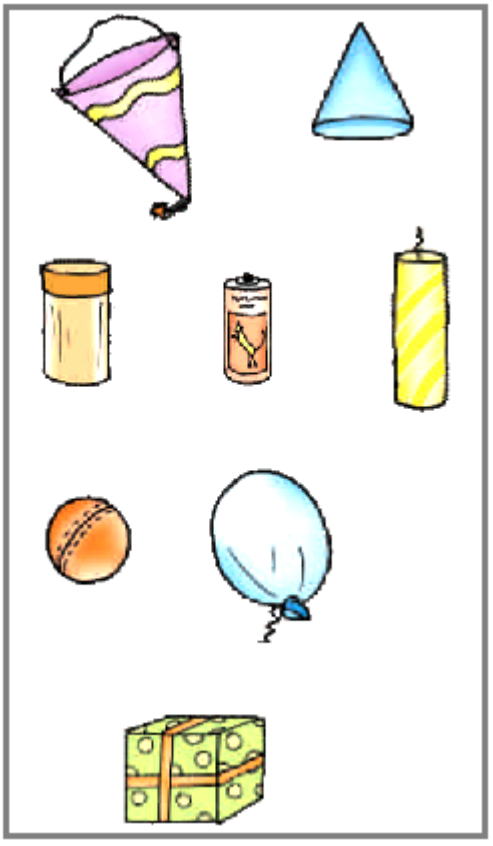

Question 18:

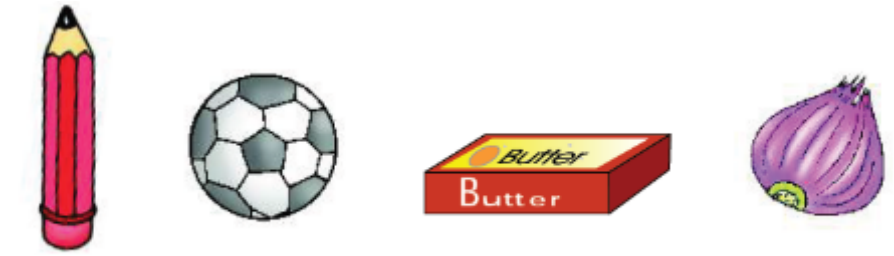

Tick (✔) the objects that will **roll**.

Answer:

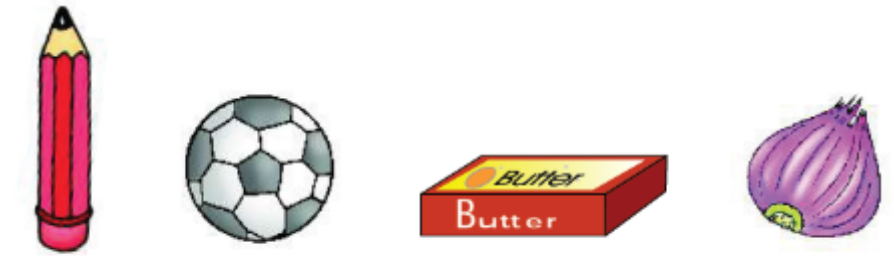

Question 19:

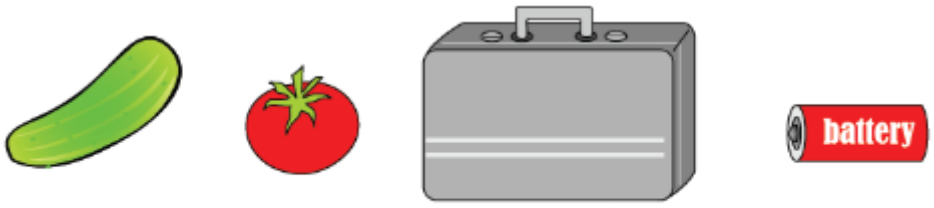

Tick (✔) the objects that will **slide**.

Answer:

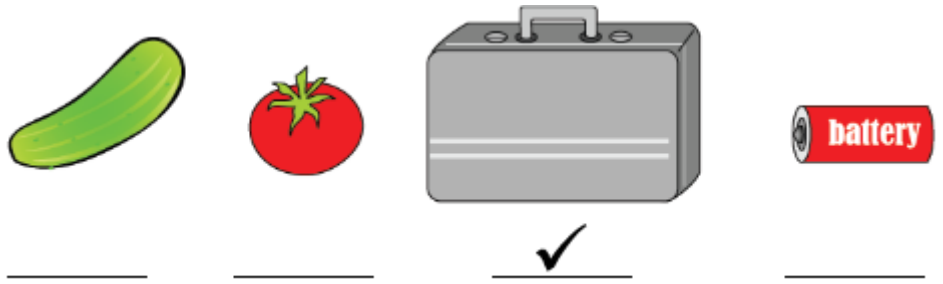

Question 20:

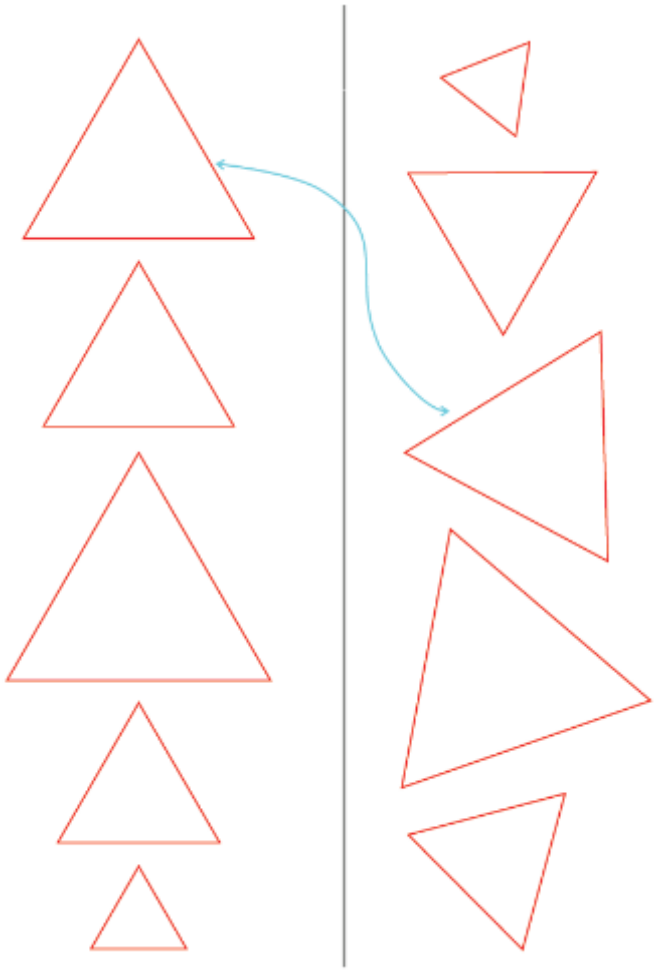

Match the shapes of same sizes.

Answer:

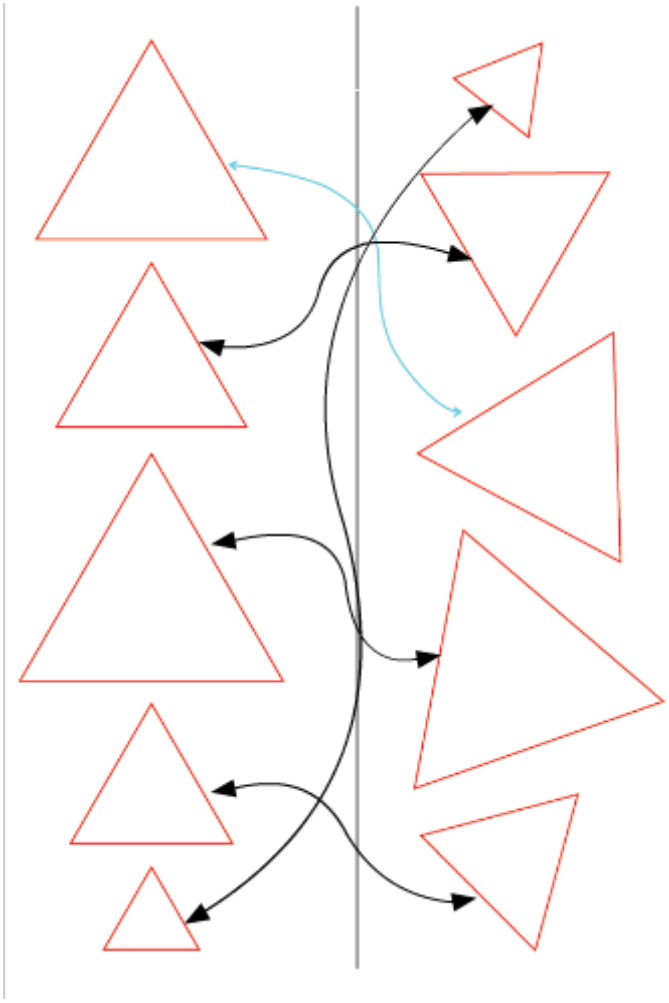

Question 21:

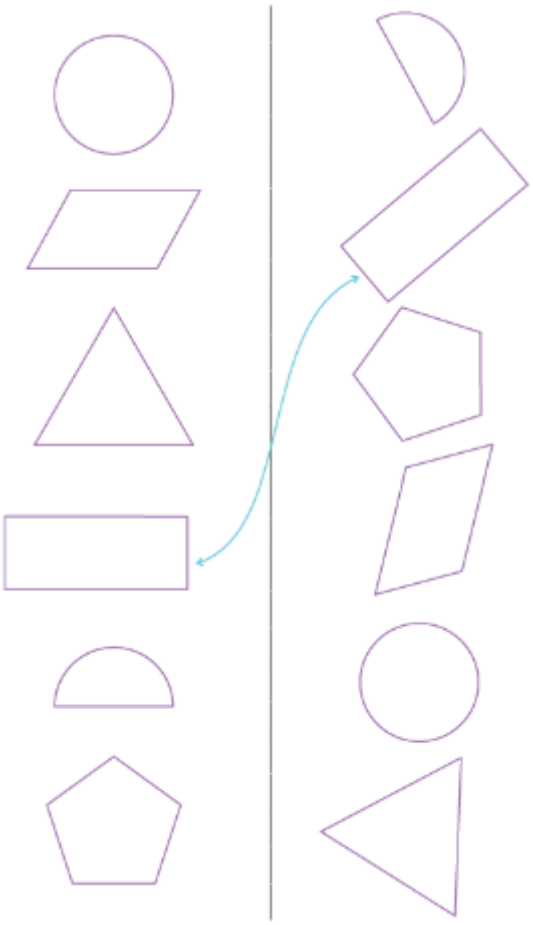

Match the same shapes.

Answer:

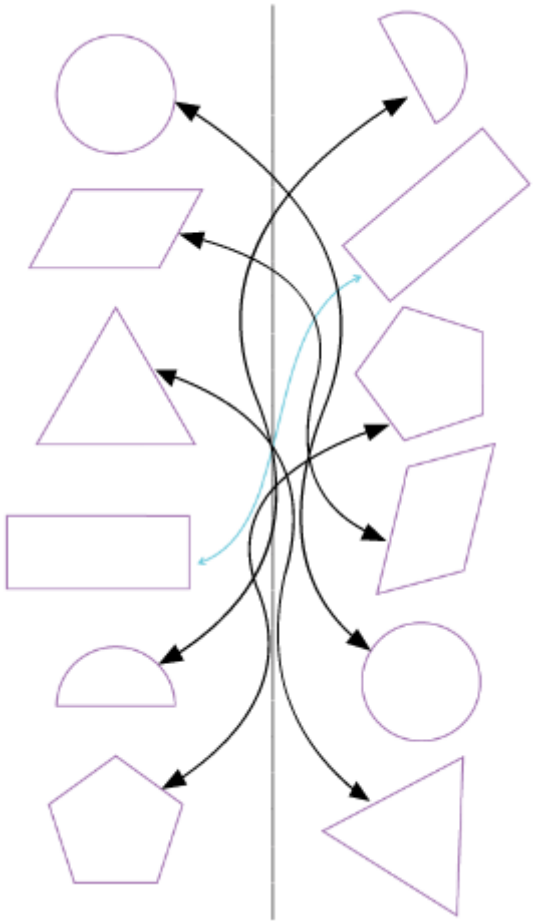

Question 22:

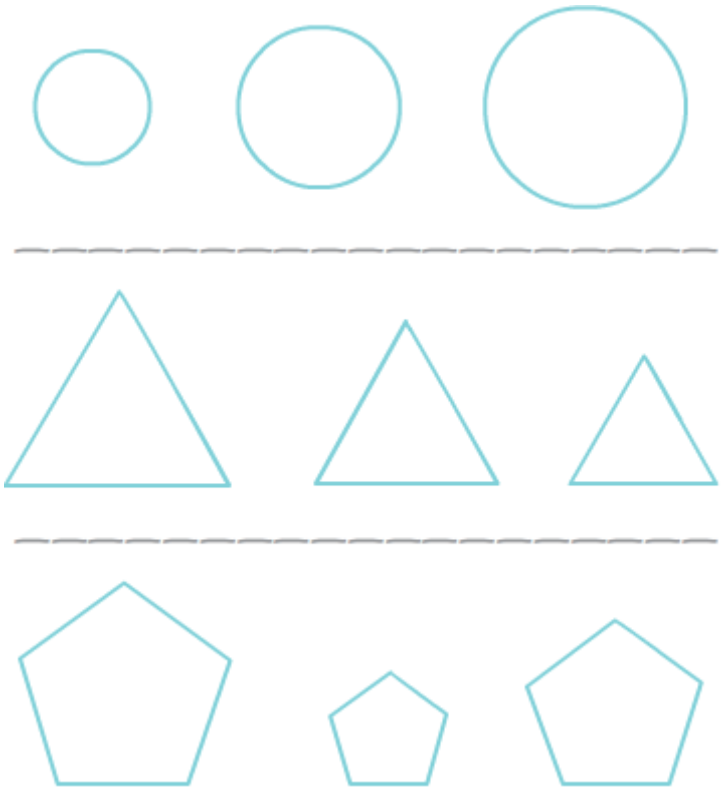

Colour the **smallest** shape.

Answer:

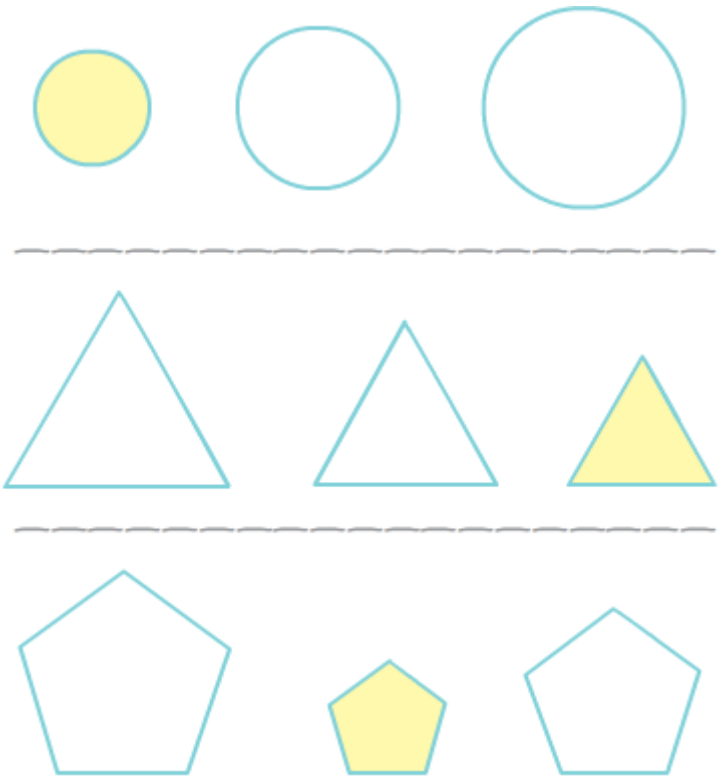

Question 23:

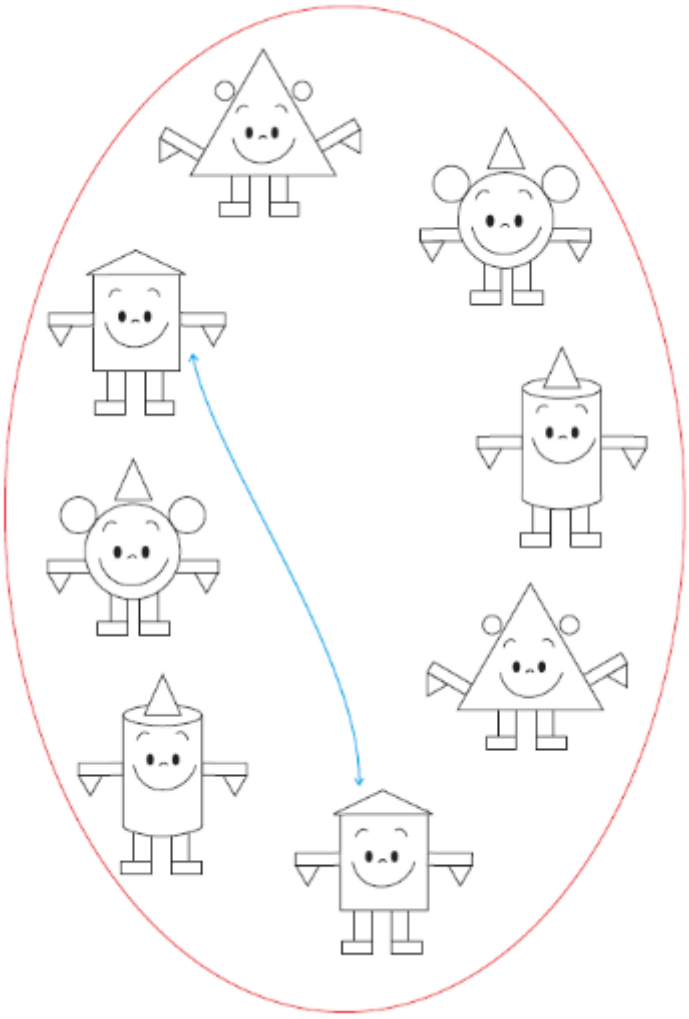

Join the similar shapes.

Answer:

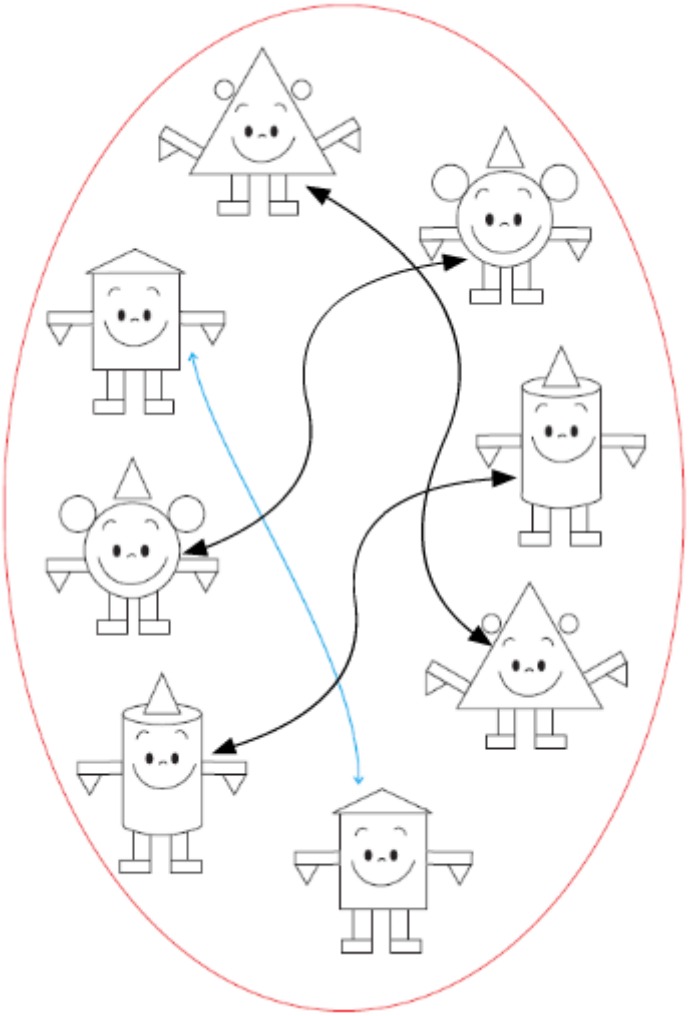

Question 24:

Colour 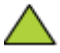 green, 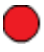 red and 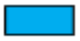 blue.

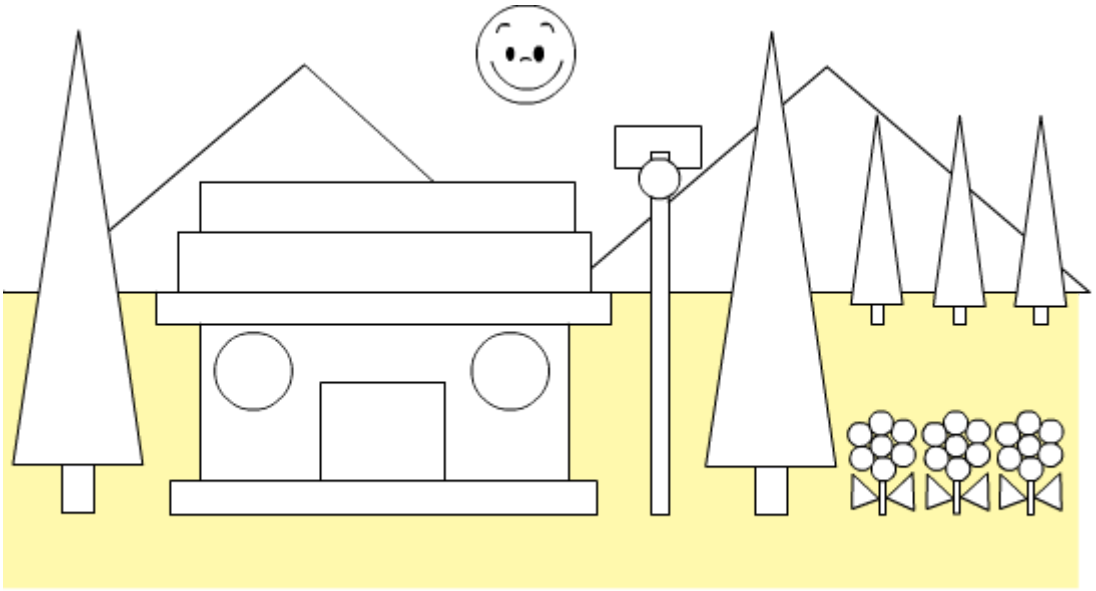

Answer:

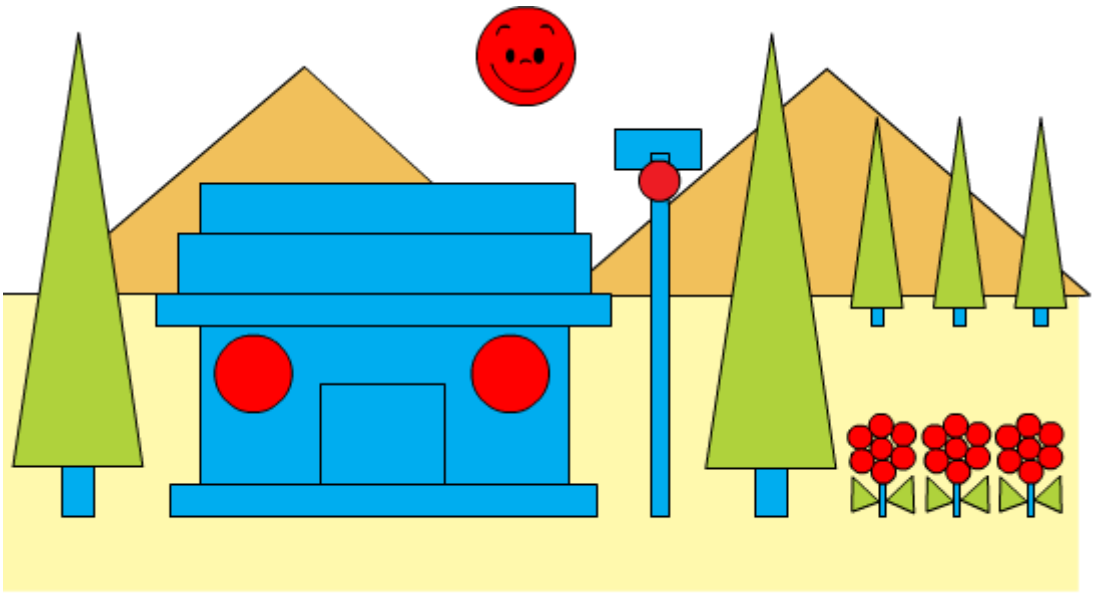

Question 25:

Colour 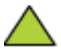 green, 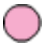 pink and 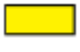 yellow.

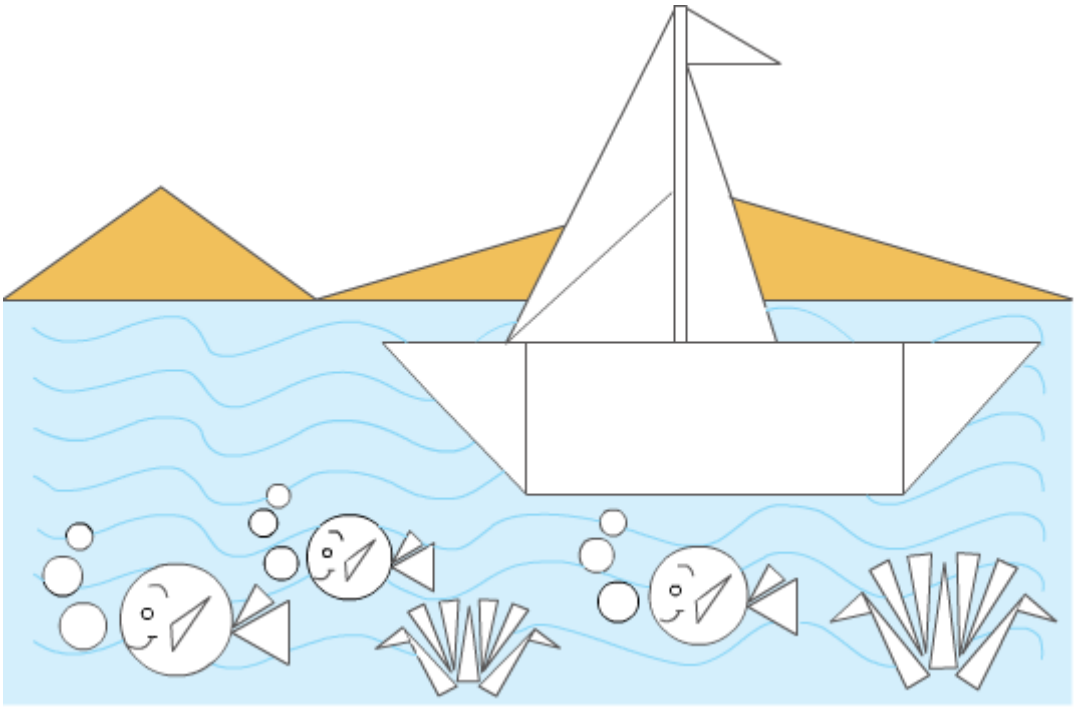

Answer:

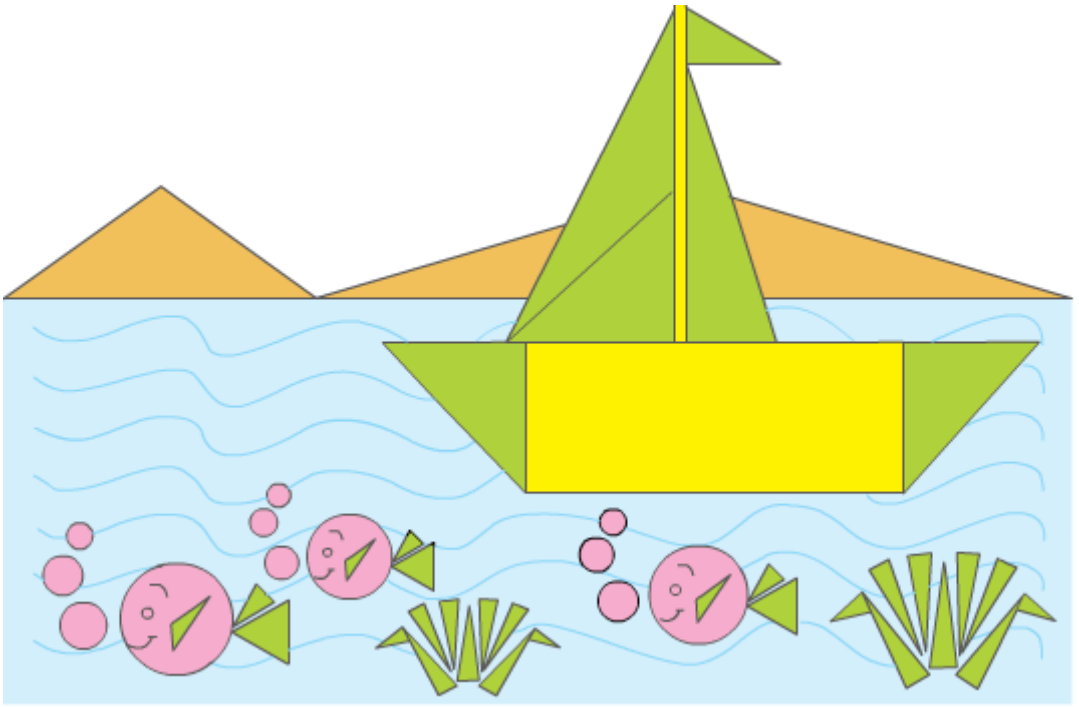