Session 2012-2013

Worksheet Subject : Maths

Name …….…… Date :…….…… Class/sec: II ___

1. Fill in the blanks:
   - A joker's cap is in the shape of a _____.
   - A _____ has one curved and a plane surface.
   - Opposite faces of a _____ are equal.
   - A matchbox is an example of a _____.
   - A rectangle has _____ corners.

2. Match the objects with the correct shape:

COLUMN A	COLUMNN B
Cone	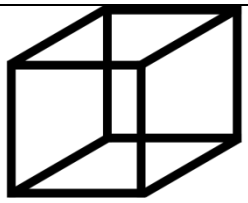
Cube	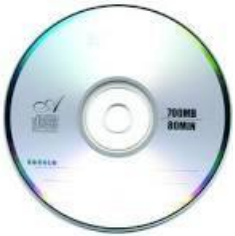
rectangle	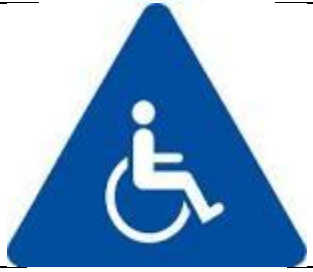
Triangle	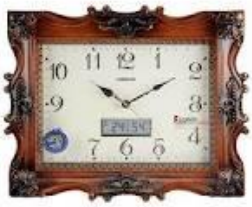
Circle	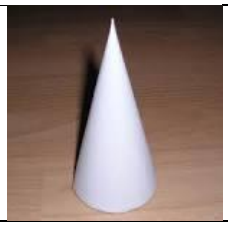

3.

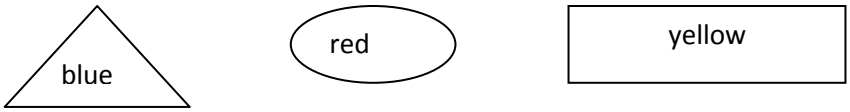

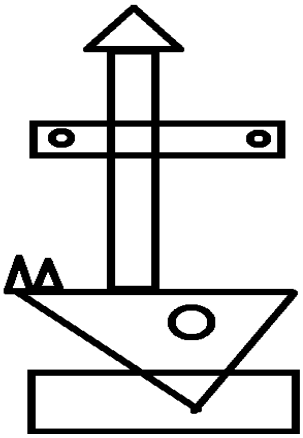

Count and write the number of different shapes in each figure. Also colour the shapes as directed:

_____, _____, _____

3.

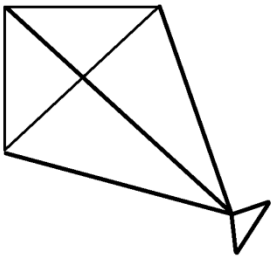

Count and write the number of triangles in the given figure:

4.

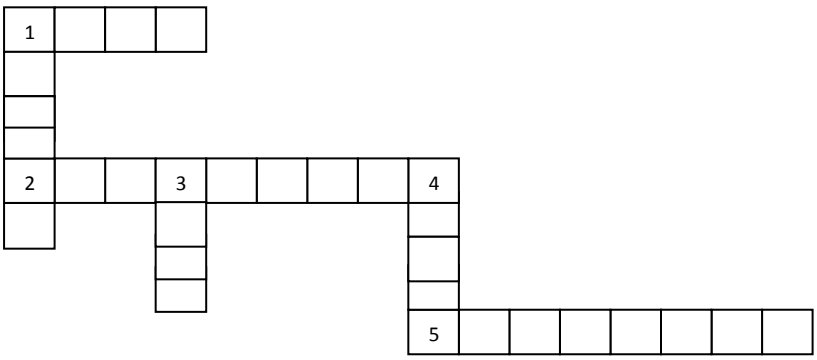

Solve the crossword:

Across:

1. Another word for equal
2. My opposites sides are equal
5. I have three corners

down:

1. My all sides are equal
3 An example of cone
4. A cube has _____ corners.