Chapter 5
Information Processing

Mark routes for the given locations.

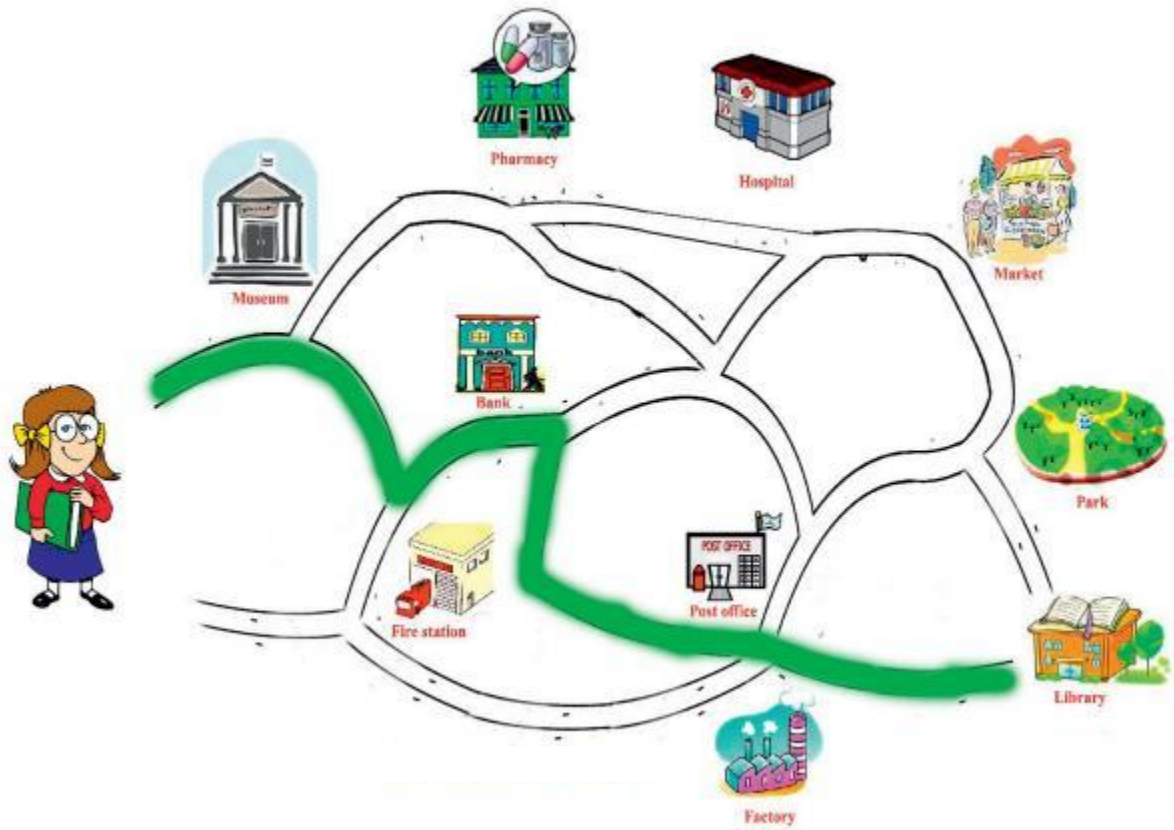

Given below is a map of a town showing some important places/ landmarks. Divya wants to go to the library. One of the ways to reach the library from her house is shown below.

Observe the map and answer the following questions.

Question 1.
Name the location she passed in the given route.
Answer:
Bank and Post office.

Question 2.
From the library, Divya needs to reach pharmacy. Trace the path and name the landmarks between library and pharmacy.

Answer:
Park, Market, Hospital.

Question 3.
Trace another route from Divya's house to reach library.

Question 4.
Mention any two places between museum and park.
Answer:
Pharmacy, Hospital, Market.

Exercise (Text Book Page No. 32):

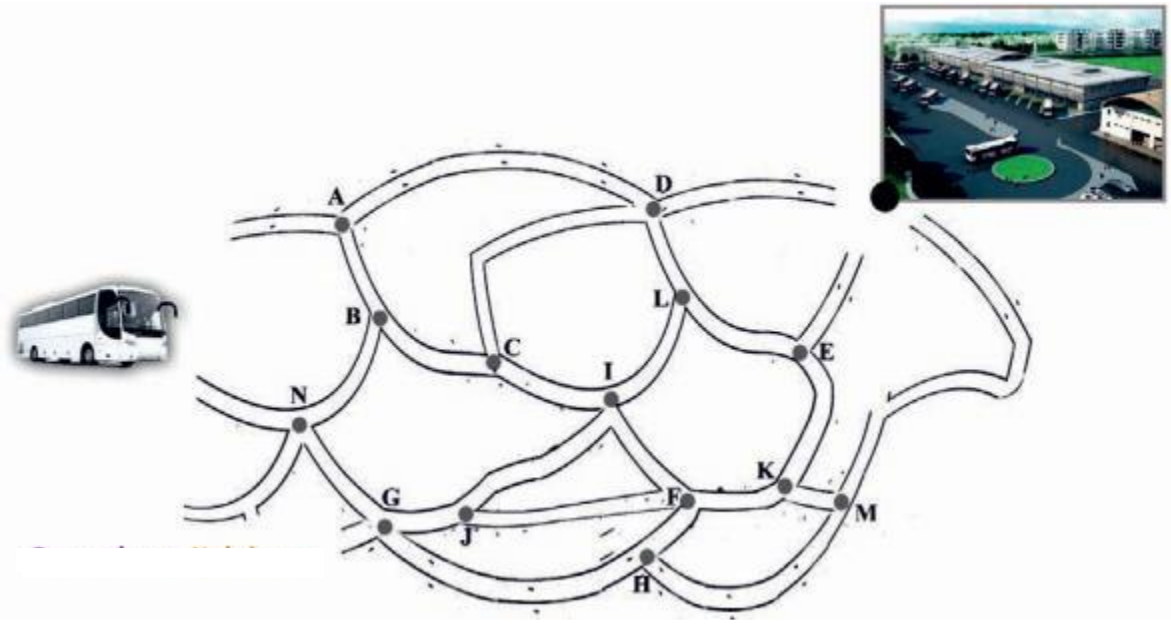

Help the bus driver by marking the routes in the map to land the bus in bus stand.
Mark all the possible routes and suggest the best route.

Ways:

Question 1.
A → B → C → I → L → E

Question 2.
A → B → C → I → F → K → M

Question 3.
A → B → N → G → J → F → H → M

Question 4.
Write the shortest route.
Answer:
A → D

Question 5.
Write the longest route.
Answer:
A → B → N → G → J → F → H → M → K → E → L → D.

The quick way of finding 10 more than and less than a given number.

Colour the table in the next page by skip counting in tens as per the instructions given below.

1. Colour the numbers starting from 12 in blue.
2. Colour the numbers starting from 6 in pink.
3. Colour the numbers starting from 5 in yellow.
4. Colour the numbers starting from 9 in orange.

Answer:

1	2	3	4	5	6	7	8	9	10
11	12	13	14	15	16	17	18	19	20
21	22	23	24	25	26	27	28	29	30
31	32	33	34	35	36	37	38	39	40
41	42	43	44	45	46	47	48	49	50
51	52	53	54	55	56	57	58	59	60
61	62	63	64	65	66	67	68	69	70
71	72	73	74	75	76	77	78	79	80
81	82	83	84	85	86	87	88	89	90
91	92	93	94	95	96	97	98	99	100

After colouring observe the table and fill in the blanks.

Question 1.
10 more than 45 is ____.
Answer:
55

Question 2.
10 less than 45 is ____.
Answer:
35

Question 3.
10 more than 22 is ____.
Answer:
32

Question 4.
10 less than 22 is ____.
Answer:
12

Activity (Text Book Page No. 34):

Complete the blanks.

a. 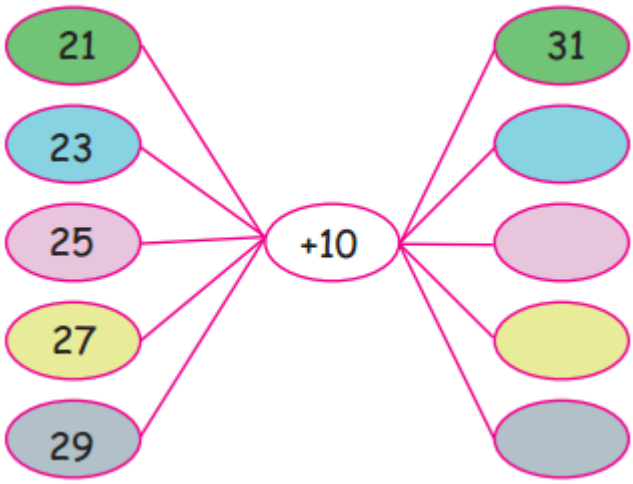

Answer:

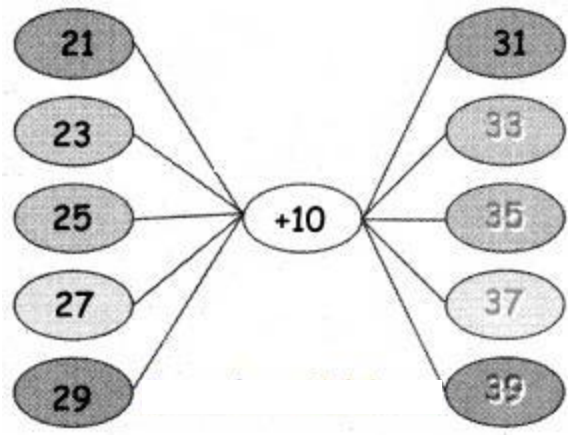
21
23
25
27
29
+10
31
33
35
37
39

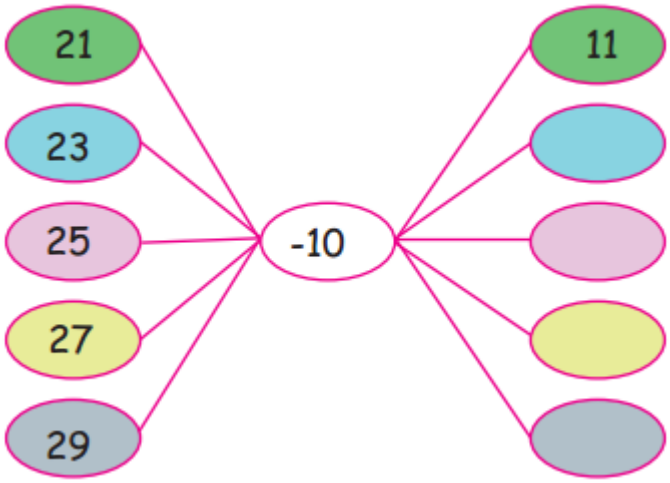
21
23
25
27
29
-10
11

b.

Answer:

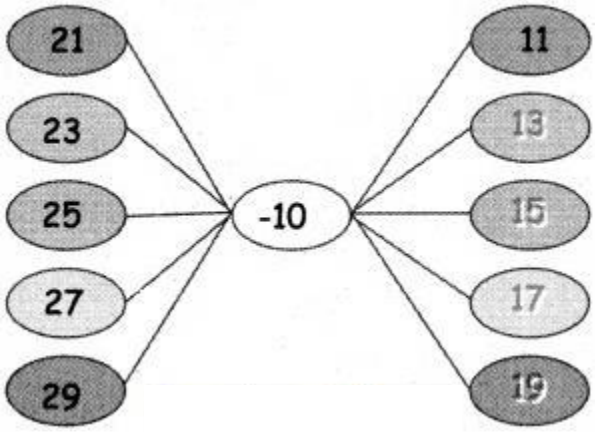
21
23
25
27
29
-10
11
13
15
17
19