Lesson - 13 Understanding Data

Let's find out how many glasses of water do your friends drink in a day

How many glasses of water	Name of friends	Number of friends
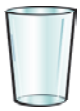		
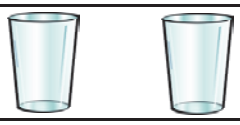		
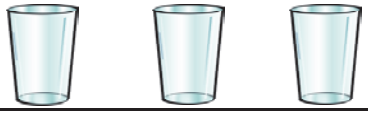		
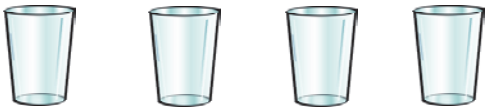		
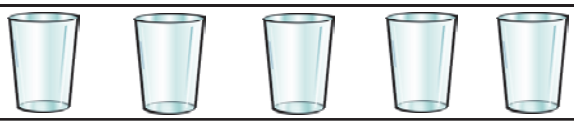		

Now tell -

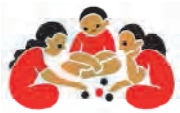

What is the number of friends who drink one glass of water?

What is the number of friends who drink three glasses of water?

What is the number of friends who drink five glasses of water?

Number of friends drinking three glasses of water is ..... than the number of friends drinking two glasses of water. (more or less).

Your favourite colour

Let's find out from the colours given in theWhich colour is liked by maximum friends?

Favourite colour	name of friends	number of friends

Now tell-

Which colour is liked by minimum friends?

How many friends like yellow colour?

table, which colour

is your friend's favourite colour.