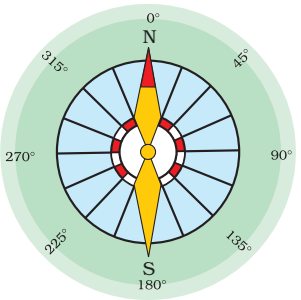

4

MAPS

You have learnt in the previous chapter about the advantages of a globe. However, globe has limitations as well. A globe can be useful when we want to study the earth as a whole. But, when we want to study only a part of the earth, as about our country, states, districts, towns and villages, it is of little help. In such a situation we use maps. A **map** is a representation or a drawing of the earth's surface or a part of it drawn on a flat surface according to a scale. But it is impossible to flatten a round shape completely.

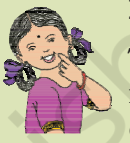

We find that maps are useful to us for various purposes. One map shows a small area and a few facts. Another map may contain as many facts as a big book. When many maps are put together we get an Atlas. Atlases are of various sizes, measurements drawn on different scales. Maps provide more information than a globe. They are of different types. Some of them are described below.

Let's Do

Take an old rubber ball and draw whatever you like all over it. You may also mark north pole and south pole on it. Now cut this ball with a knife and try to flatten it. Notice how the drawings are distorted.

Physical Maps

Maps showing natural features of the earth such as mountains, plateaus, plains, rivers, oceans etc. are called **physical or relief maps**.

Political Maps

Maps showing cities, towns and villages, and different countries and states of the world with their boundaries are called **political maps**.

Thematic Maps

Some maps focus on specific information; such as road

© NCERT not to be republished

maps, rainfall maps, maps showing distribution of forests, industries etc. are known as **thematic maps**. Suitable titles are given on the basis of information provided in these maps.

There are three ***Components of Maps*** – distance, direction and symbol.

Distance

Maps are drawings, which reduce the entire world or a part of it to fit on a sheet of paper. Or we can say maps are drawn to reduced scales. But this reduction is done very carefully so that the distance between the places is real. It can only be possible when a small distance on paper represents a large distance on the ground. Therefore, a scale is chosen for this purpose. **Scale** is the ratio between the actual distance on the ground and the distance shown on the map. For example, the distance between your school and your home is 10 km. If you show this 10 km. distance by 2 cm on a map, it means, 1 cm on the map will show 5 km. on the ground. The scale of your drawing will be 1cm = 5 km. Thus, scale is very important in any map. If you know the scale, you will be able to calculate the distance between any two places on a map.

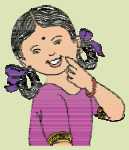

When large areas like continents or countries are to be shown on a paper, then we use a small scale. For example 5 cm. on the map shows 500 km. of the ground. It is called a **small scale map**.

When a small area like your village or town is to be shown on paper, then we use a large scale that is 5 cm. on the map shows 500 metres only on the ground. It is called a **large scale map**.

Large scale maps give more information than small scale maps.

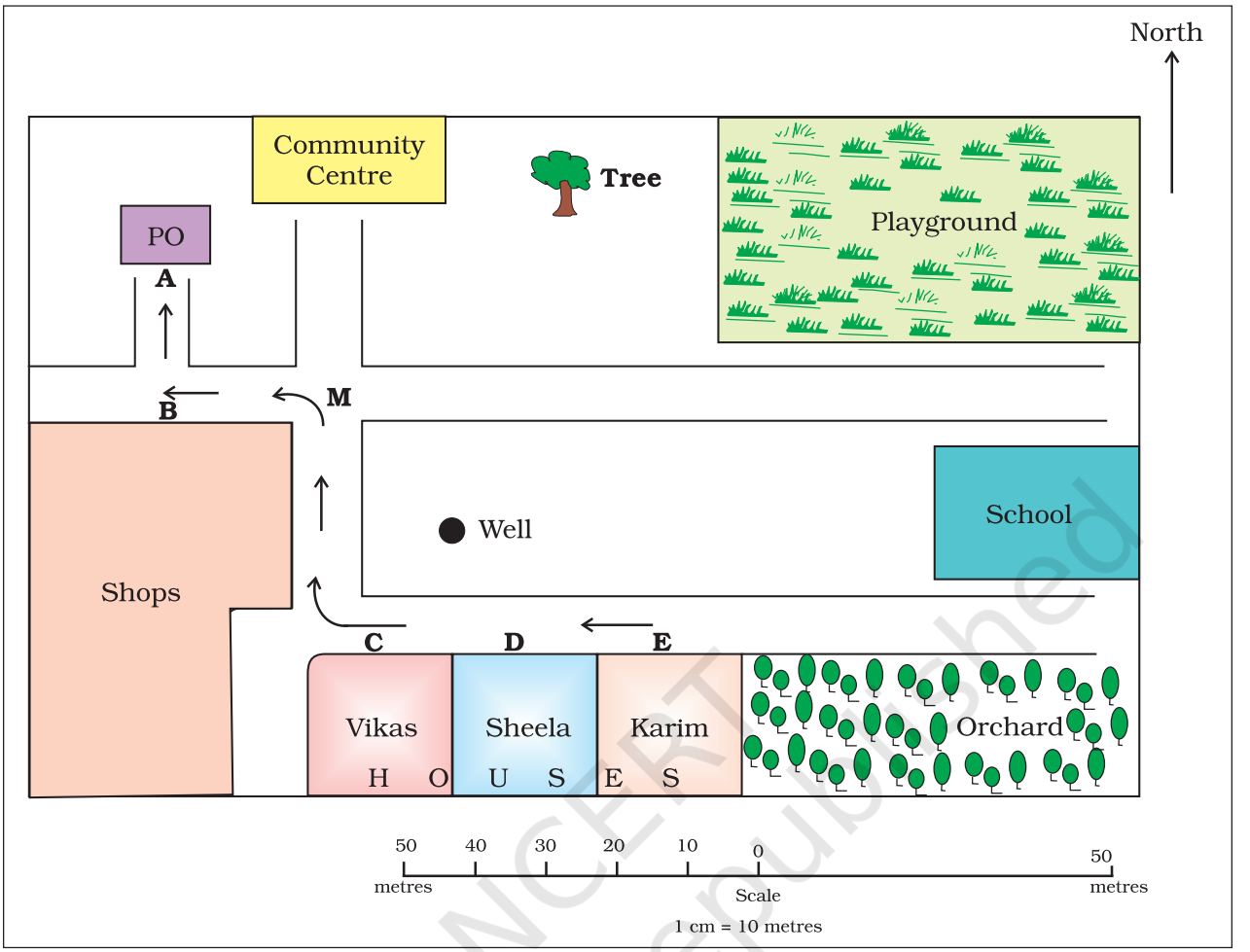

Figure 4.1 : Map of a village

Let's Do

Look at the Figure 4.1. There is a scale. It may be used for measuring distance between places. For example the distance between the well and the tree is 5 cm. It means that the actual distance is 50 metres. Now the distance between the PO (A) to Karim's house (E) is 12 cm. It means 120 metres on the ground but you can not fly like a bird directly from E to A. You will have to walk on the road. Let us measure the total walking distance from E to C, then C to M, M to B and B to A. Add all these distances. This will be the total walking distance from Karim's house to the post office.

Direction

Most maps contain an arrow marked with the letter 'N' at the upper right hand corner. This arrow shows the north direction. It is called the north line. When you know the north, you can find out other directions, for example east, west and south. There are four major

© NCERT not to be republished

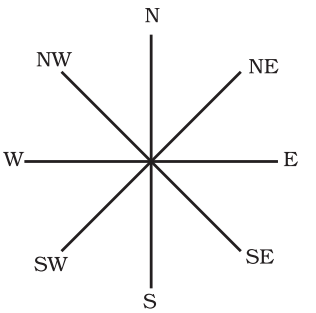

Figure 4.2 (a) : Cardinal Directions

directions, North, South, East and West {Figure 4.2 (a)}. They are called **cardinal points**. Other four intermediate directions are north-east (NE), south-east(SE), south-west (SW) and north-west (NW). We can locate any place more accurately with the help of these intermediate directions.

Find out the following directions from the Figure 4.1: (a) The direction of the Community Centre, the playground from Vikas's house (b) the direction of school from shops.

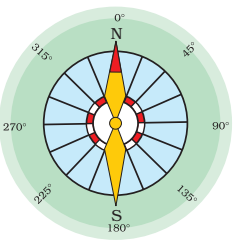

Figure 4.2 (b) : A compass

We can find out the direction of a place with the help of a compass. It is an instrument used to find out main directions. Its magnetic needle always points towards north-south direction {Figure 4.2 (b)}.

© NCERT not to be republished

Symbols

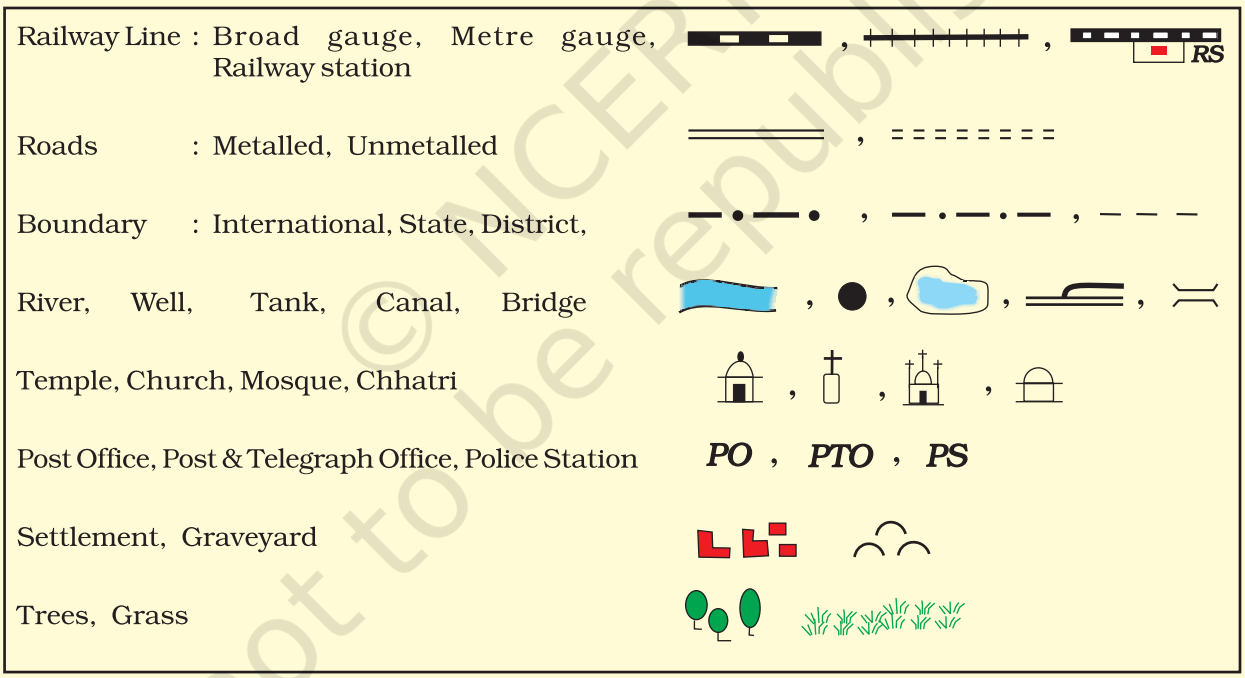

Figure 4.3 : Conventional Symbols

It is the third important component of a map. It is not possible to draw on a map the actual shape and size of different features such as buildings, roads, bridges, trees, railway lines or a well. So, they are shown by using certain letters, shades, colours, pictures and lines These symbols give a lot of information in a limited space. With the use of these symbols, maps can be drawn easily and are simple to read. Even if you don't know the language of an area and therefore cannot ask someone for directions, you can collect information from maps with the help of these symbols. Maps have a universal language that can be understood by all. There is an international agreement regarding the use of these symbols. These are called **conventional symbols**. Some of the conventional symbols are shown in the Figure 4.3.

Various colours are used for the same purpose. For example, generally blue is used for showing water bodies, brown for mountain, yellow for plateau and green is used for plains.

© NCERT not to be republished

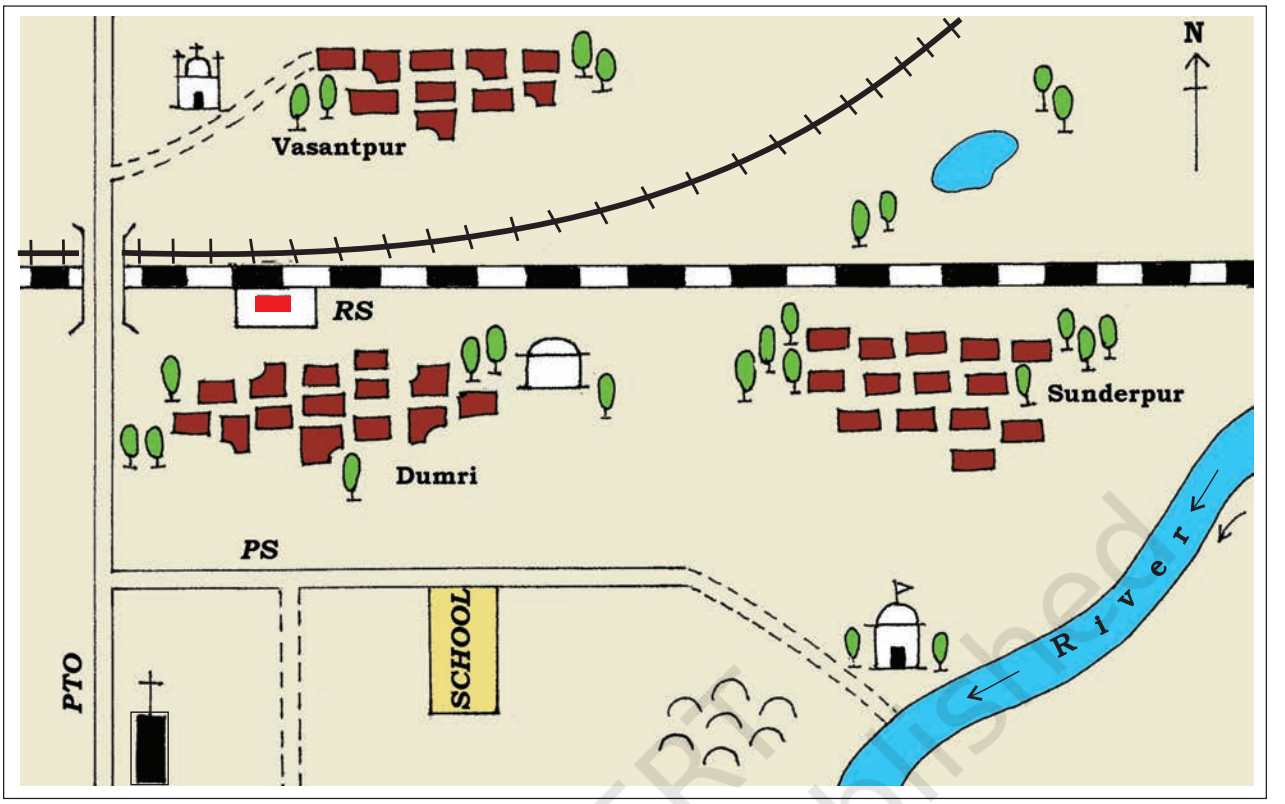

Figure 4.4 : Sunderpur village and its surrounding areas

Sketch

A **sketch** is a drawing mainly based on memory and spot observation and not to scale. Sometimes a rough drawing is required of an area to tell where a particular place is located with respect to other places. Suppose, you want to go to your friend's house, but you don't know the way. Your friend may make a rough drawing to show the way to his house. Such a rough drawing is drawn without scale, and is called a *sketch map*.

Plan

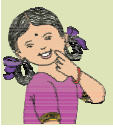

A **plan** is a drawing of a small area on a large scale. A large-scale map gives lot of information, but there are certain things which we may sometimes want to know for example the length and breadth of a room, which can't be shown in a map. At that time, we can refer drawings drawn to scale called a *plan*.

Let's Do Visit web portal School Bhuvan-NCERT URL- http://bhuvan.nrsc.gov.in/governance/mhrd-ncert and draw online neighbourhood map on satellite imageries.

Look at the Figure 4.4 and find out :

(i) In which direction is the river flowing?

(ii) What kind of road passes by the side of village Dumri?

(iii) On what type of railway line is Sunderpur situated ?

(iv) On which side of the railway bridge is the police station situated?

(v) On which side of the railway line do the following lie :

(a) Chhatri

(b) Church (c) Pond

(d) Mosque (e) River

(f) Post and Telegraph Office

(g) Graveyard

© NCERT not to be republished

EXERCISES

1. Answer the following questions briefly.

(a) What are the three components of a map?

(b) What are the four cardinal directions?

(c) What do you mean by the term 'the scale of the map'?

(d) How are maps more helpful than a globe?

(e) Distinguish between a map and a plan.

(f) Which map provides detailed information?

(g) How do symbols help in reading maps?

2. Tick the correct answers.

(a) Maps showing distribution of forests are

(i) Physical map (ii) Thematic Map (iii) Political map

(b) The blue colour is used for showing

(i) Water bodies (ii) Mountains (iii) Plains

(c) A compass is used –

(i) To show symbols

(ii) To find the main direction

(iii) To measure distance

(d) A scale is necessary

(i) For a map (ii) For a sketch (iii) For symbols

© NCERT not to be republished

THINGS TO DO

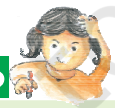

1. Draw a plan of your classroom and show the teacher's table, blackboard, desks, door and windows.

2.

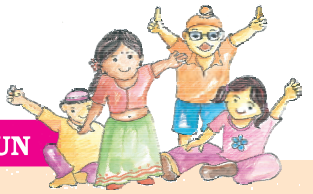

Draw a sketch of your school and locate the following :

(a) the principal's room (b) your classroom

(c) the playground (d) the library

(e) some big trees (f) drinking water

For Fun

1. Make the plan (in the space given below) of a fun-park where you can enjoy several activities : for example swings, slides, see-saw, merry-go-round, boating, swimming, looking into funny mirrors, etc. or anything else that you can think of.

© NCERT not to be republished